VOLUMEN

Cuenta cuántas unidades cúbicas (cubos) forman cada cuerpo y escribe la cantidad dentro de cada recuadro.

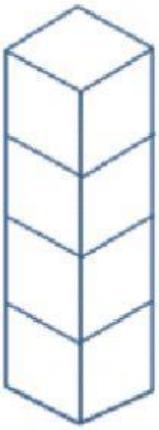

_____**unidades cúbicas**

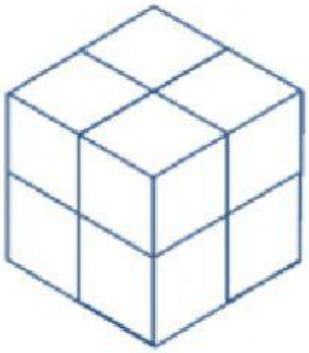

_____**unidades cúbicas**

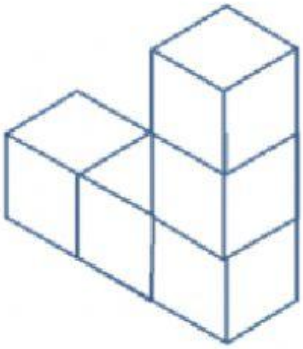

_____**unidades cúbicas**

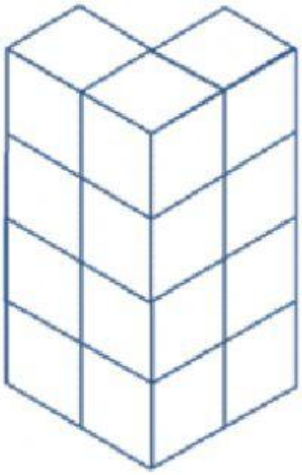

_____**unidades cúbicas**

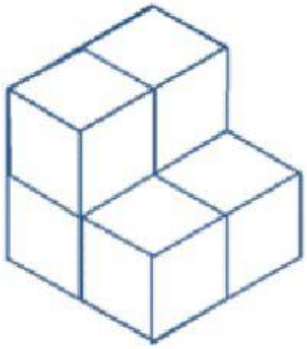

_____**unidades cúbicas**

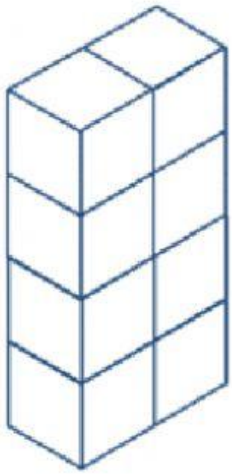

_____**unidades cúbicas**

continúa

LIVEWORKSHEETS

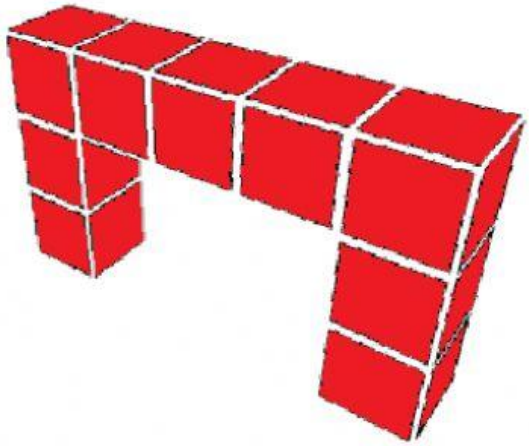

_____unidades cúbicas

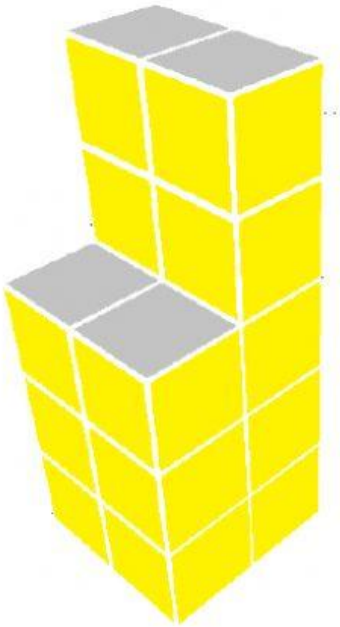

_____unidades cúbicas

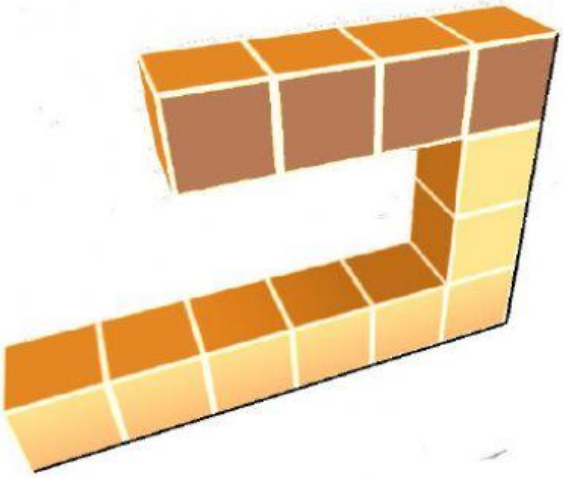

_____unidades cúbicas

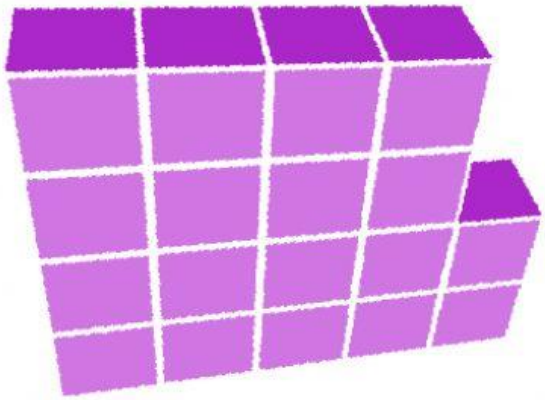

_____unidades cúbicas

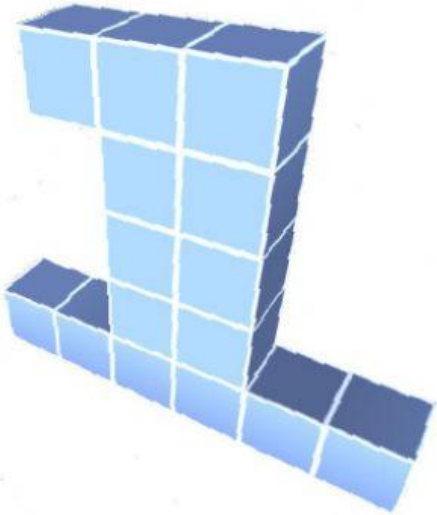

_____unidades cúbicas

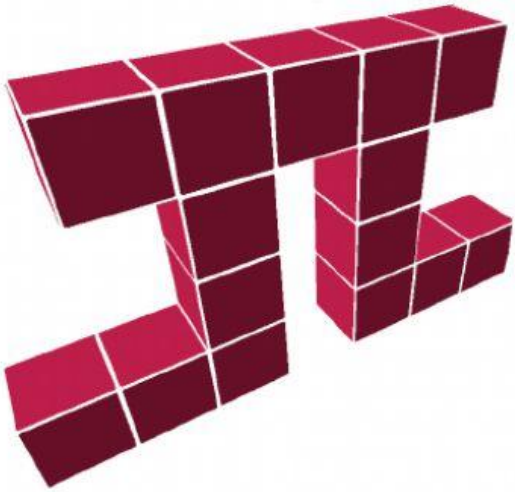

_____unidades cúbicas

LIVEWORKSHEETS