MATH 8 – Q3 REMEDIATION WORKSHEET
TRIANGLE CONGRUENCE

On the box provided, write the number representing the postulate or theorem that can be used to conclude that the triangles are congruent.

SSS	SAS	ASA	AAS
1	2	3	4

1. _____ 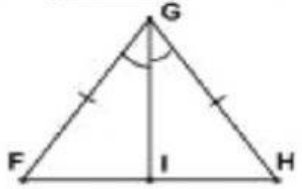

2. _____ 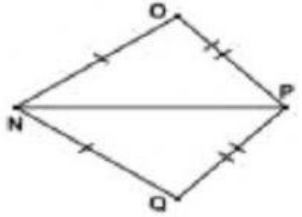

3. _____ 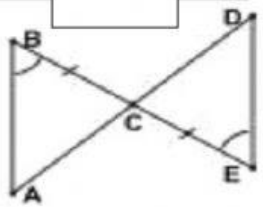

4. _____ 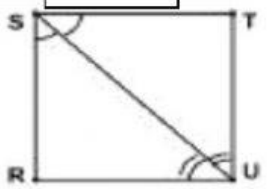

5. _____ 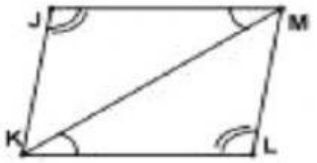

6. _____ 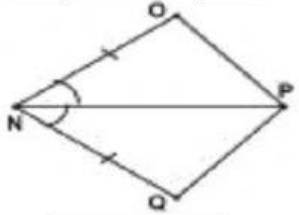

7. _____ 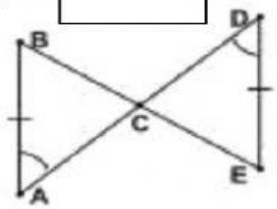

8. _____ 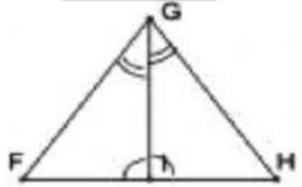

9. _____ 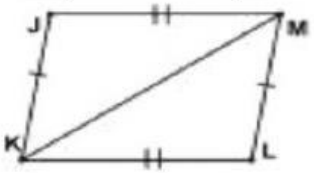

10. _____ 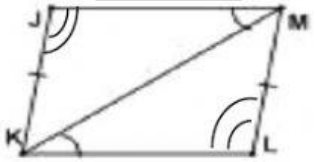

LIVEWORKSHEETS