What is the time?

Fill in each blank with the correct time.

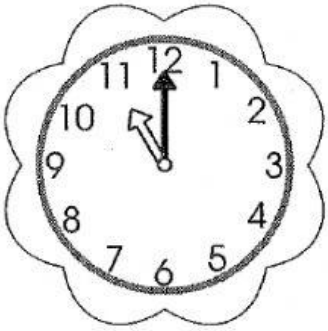

_____ o'clock

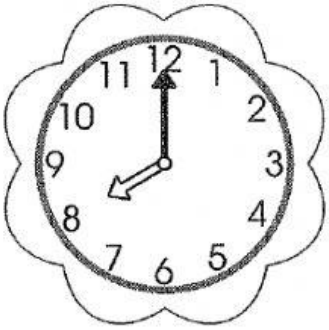

_____ o'clock

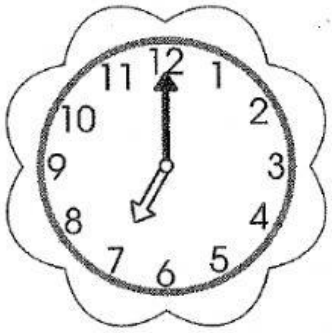

_____ o'clock

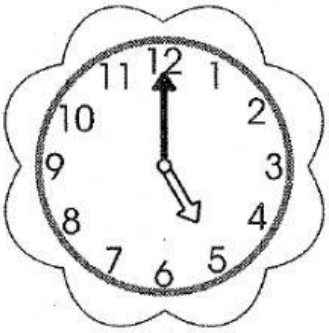

_____ o'clock

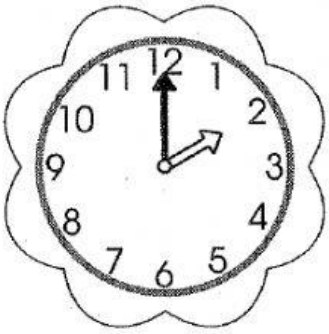

_____ o'clock

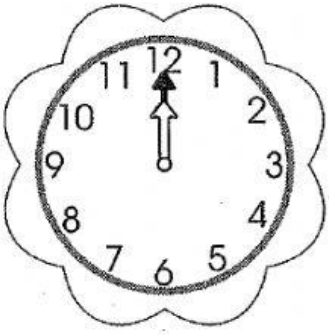

_____ o'clock

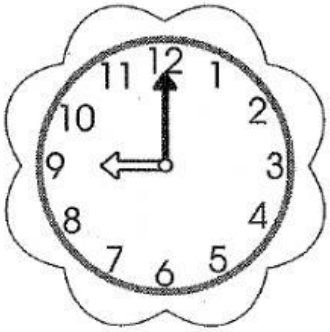

_____ o'clock

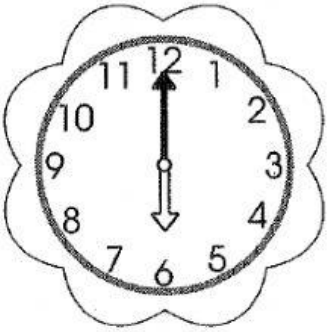

_____ o'clock

© Educational Publishing House Pte Ltd

LIVEWORKSHEETS