COUNT AND POINT TO THE CORRECT NUMBER

WHICH SHOWS 6?

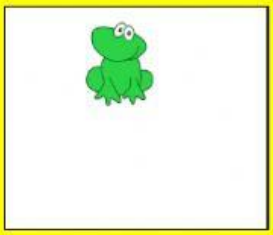

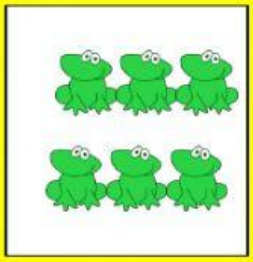

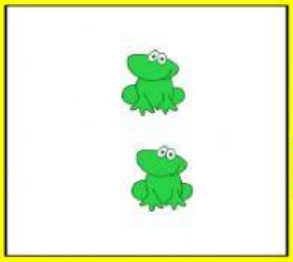

WHICH SHOWS 7?

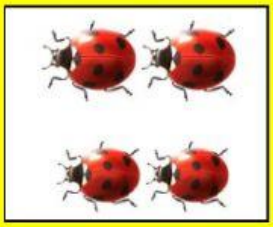

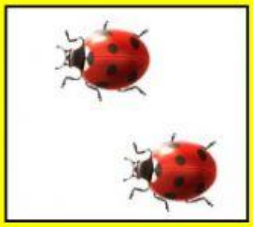

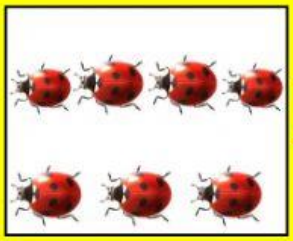

WHICH SHOWS 8?

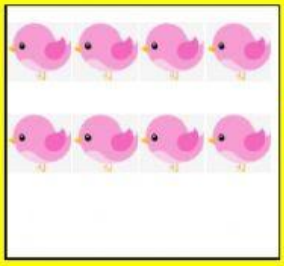

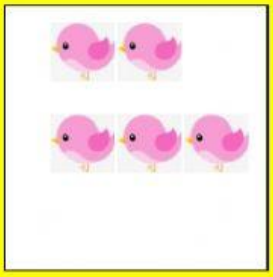

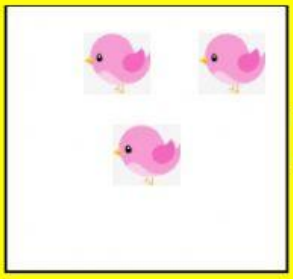

WHICH SHOWS 9?

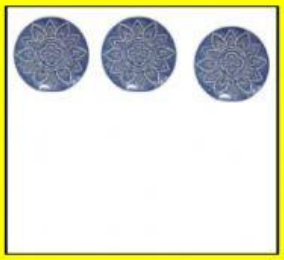

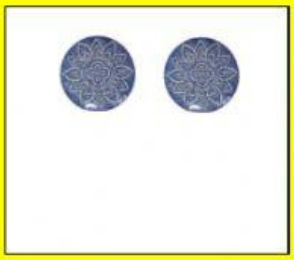

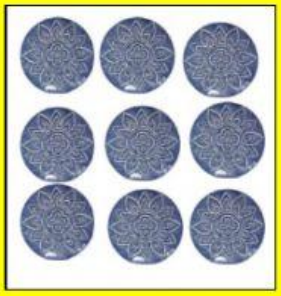

WHICH SHOWS 10?

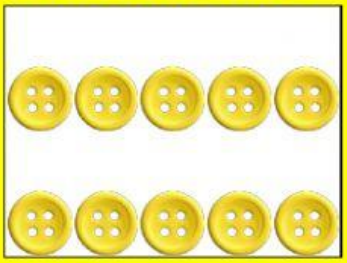

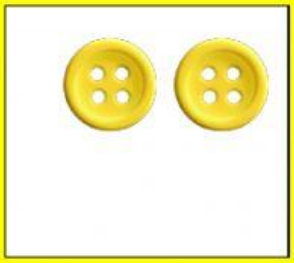

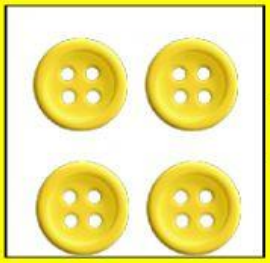

LIVEWORKSHEETS