Kindercare Care Learning Center
4th Quarter Assessment: Nursery 2
Math

Directions: Solve each problem

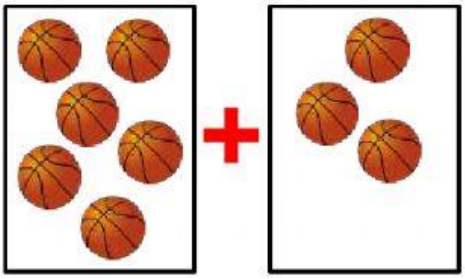

6+3= ☐

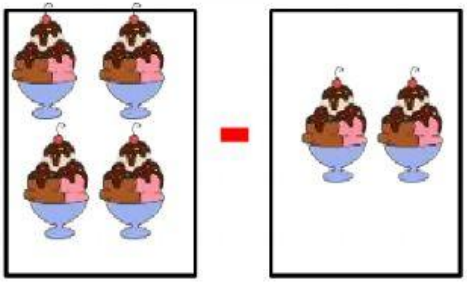

4-2= ☐

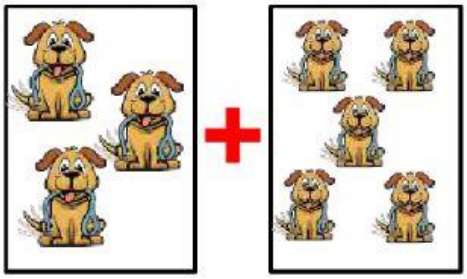

3+5= ☐

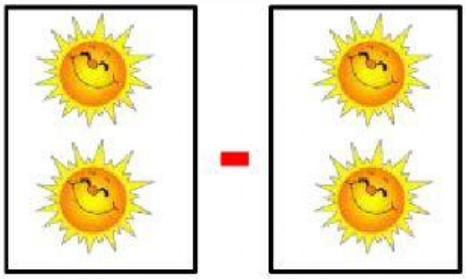

2-2= ☐

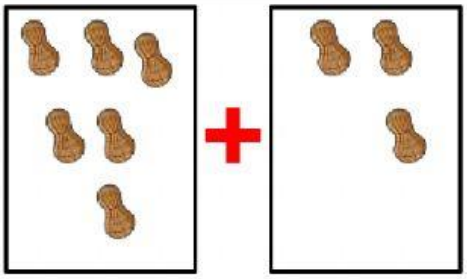

6+3= ☐

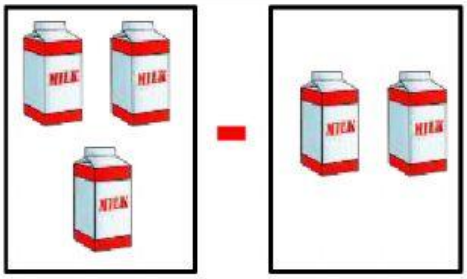

3-2= ☐

LIVEWORKSHEETS