Name _____

Perpendicular, Intersecting and Parallel Lines

Look at each picture. Choose from the drop-down menu: perpendicular, parallel or intersecting.

1. 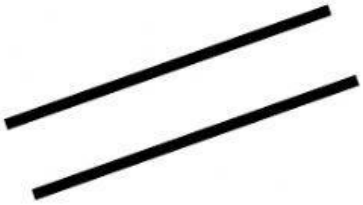

2. 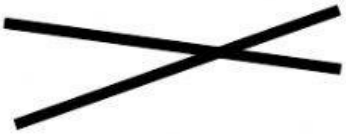

3. 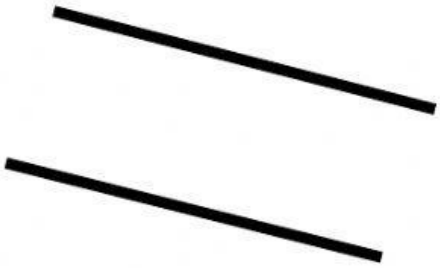

4. 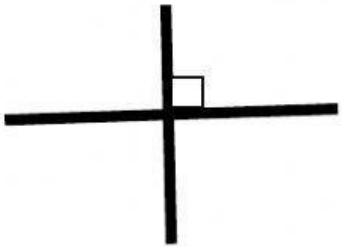

5. 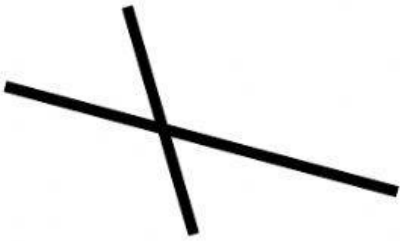

6. 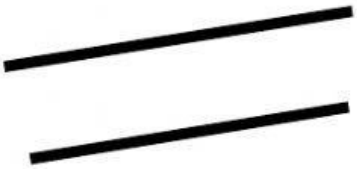

7. 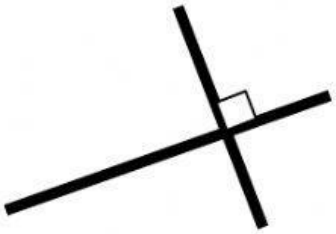

8. 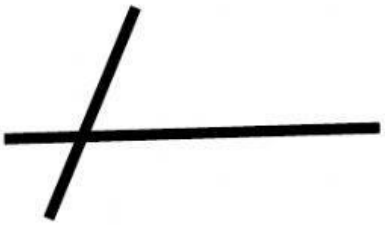

LIVEWORKSHEETS

LIVEWORKSHEETS