




How many? Count and write the number.




A box containing 13 pink lollipops arranged in three rows: two rows of six and one row of one. Below the box is a large empty circle for writing the number.




A box containing 11 strawberries arranged in two rows: the top row has six and the bottom row has five. Below the box is a large empty circle for writing the number.




A box containing 19 ice cream cones arranged in three rows: two rows of six and one row of seven. Below the box is a large empty circle for writing the number.



A box containing 14 slices of cake arranged in three rows: two rows of six and one row of two. Below the box is a large empty circle for writing the number.



A box containing 24 cherries arranged in four rows: three rows of six and one row of two. Below the box is a large empty circle for writing the number.



A box containing 18 donuts arranged in three rows of six. Below the box is a large empty circle for writing the number.