Liceo de Colombia Bilingüe

REVIEW GUIDE TI

SUBJECT: MATHEMATICS	GRADE:	G	T	1	2	3	4	5	DATE:
		6	7	8	9	10	11		
STUDENT:		TEACHER: NATALIA CASTILLO – LINA PERDOMO							
FORMAL ASSESSMENT ☐	NON FORMAL ASSESSMENT ☐								

7.

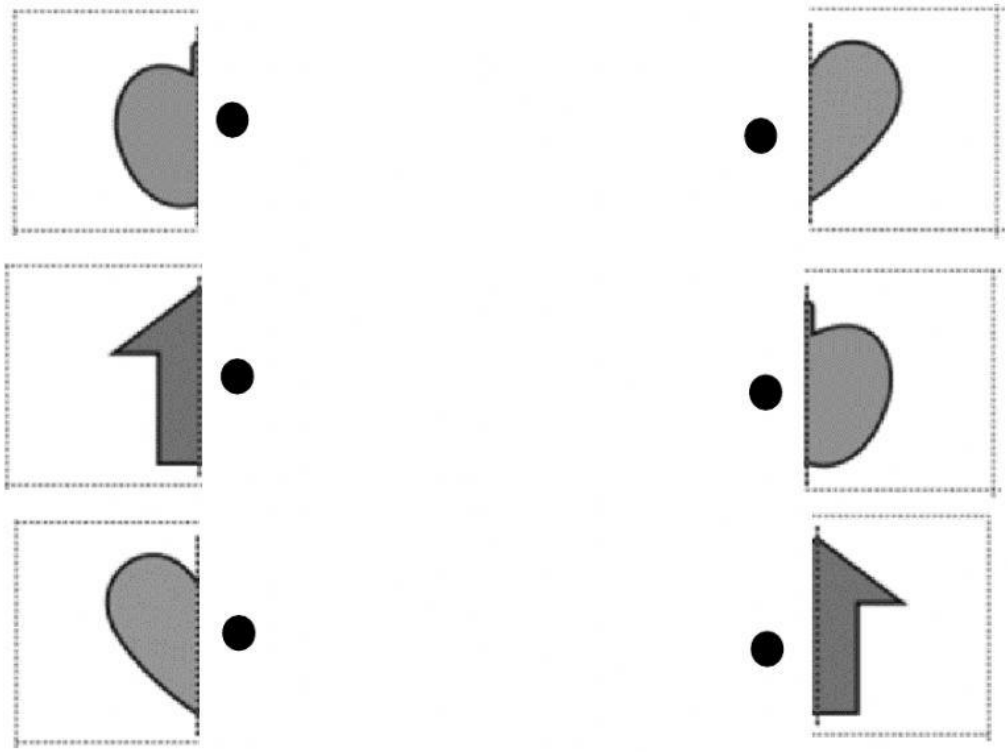

Draw a line to connect each picture with its other half.

8.

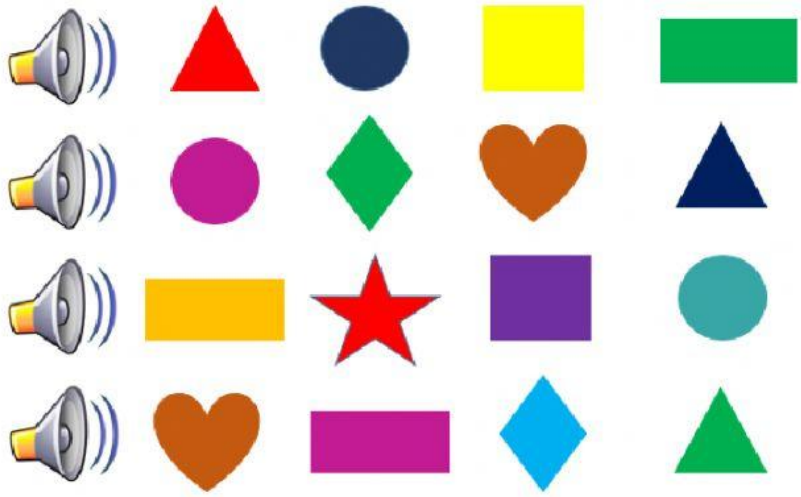

Listen and **choose**.

LIVEWORKSHEETS

9.

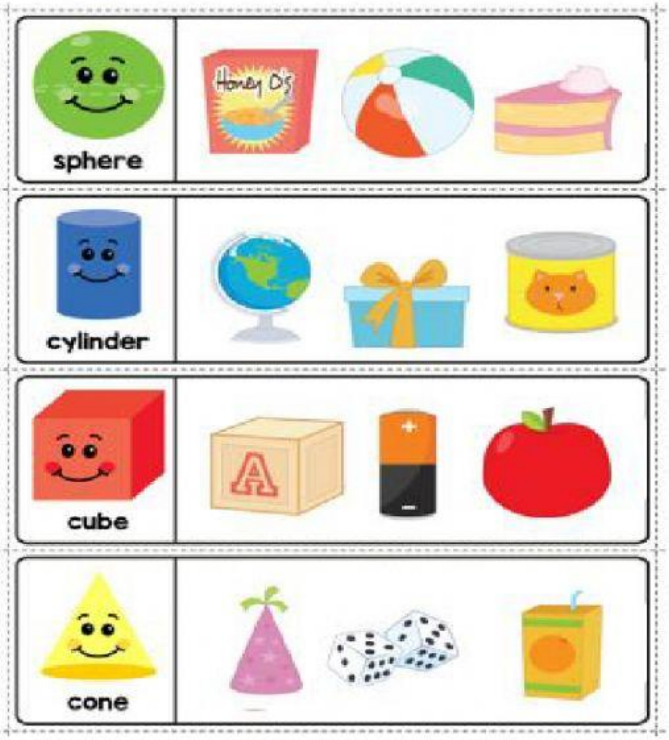

Listen and **choose**.

LIVEWORKSHEETS