Kendriya Vidyalaya Southern Command

Class:II **Topic: Counting in Groups** **Subject: Maths**

Q1.

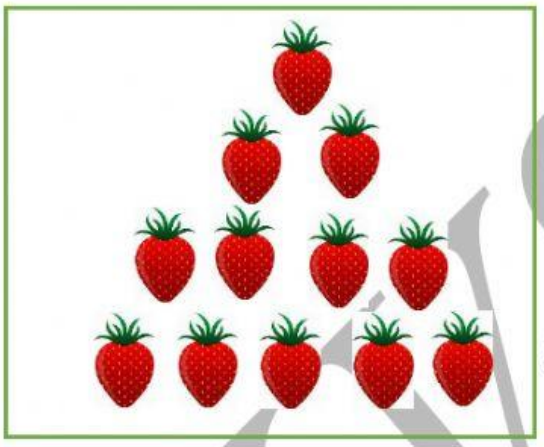

Count in groups:

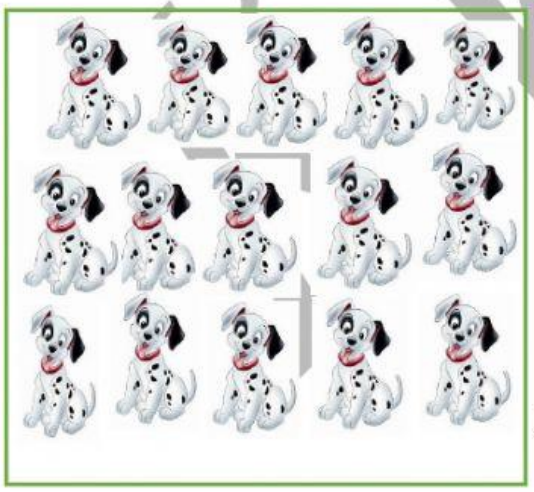

Total numbers of strawberries:

Total numbers of dogs:

LIVEWORKSHEETS

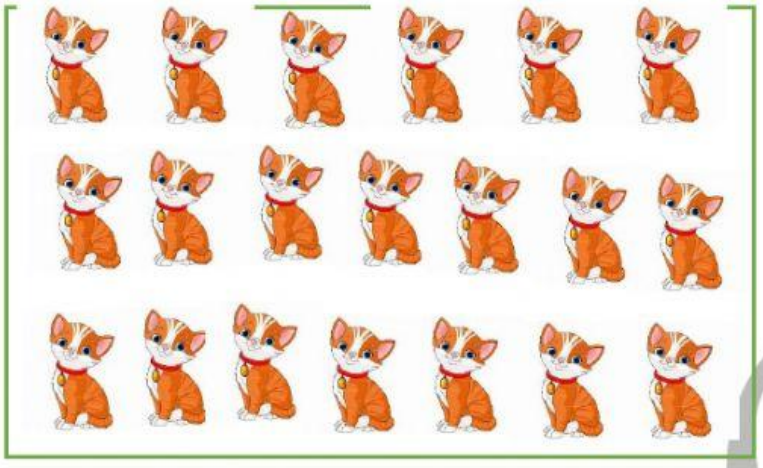

Total numbers of Cats:

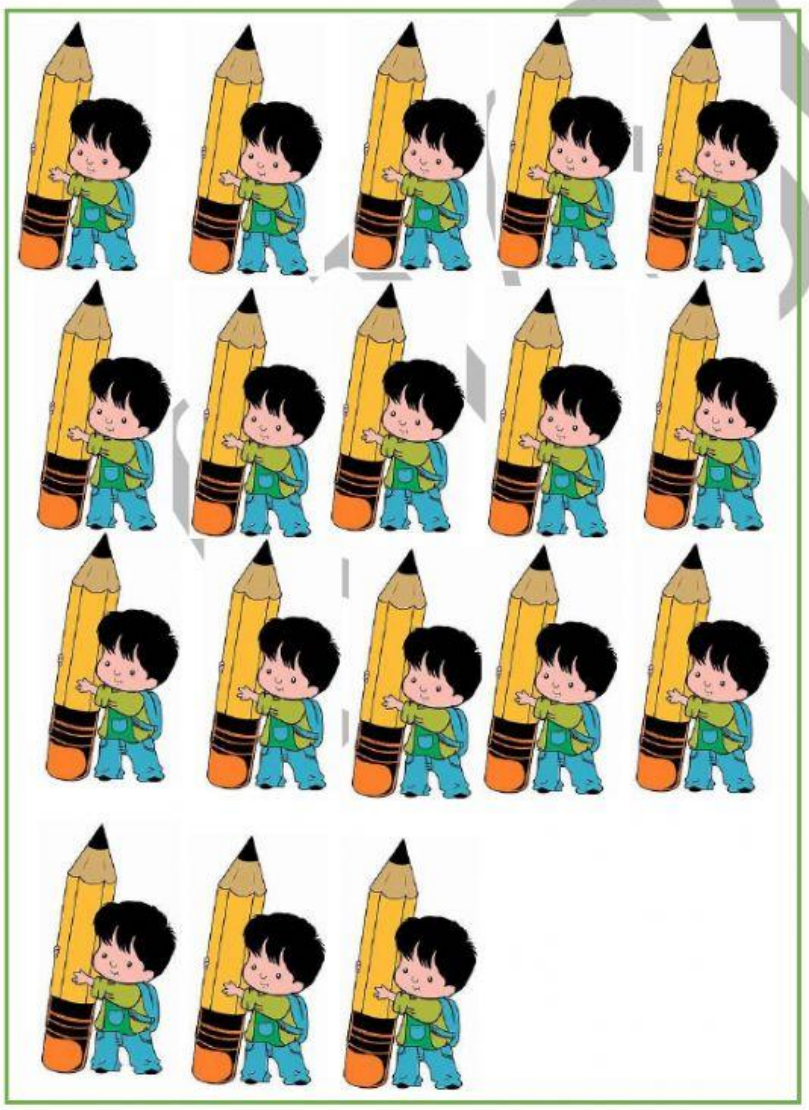

Total numbers of pencils:

Total numbers of boys:

LIVEWORKSHEETS

Q2. Divide shapes in group and count:

(A). Divide 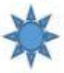 in groups of 2 and count:

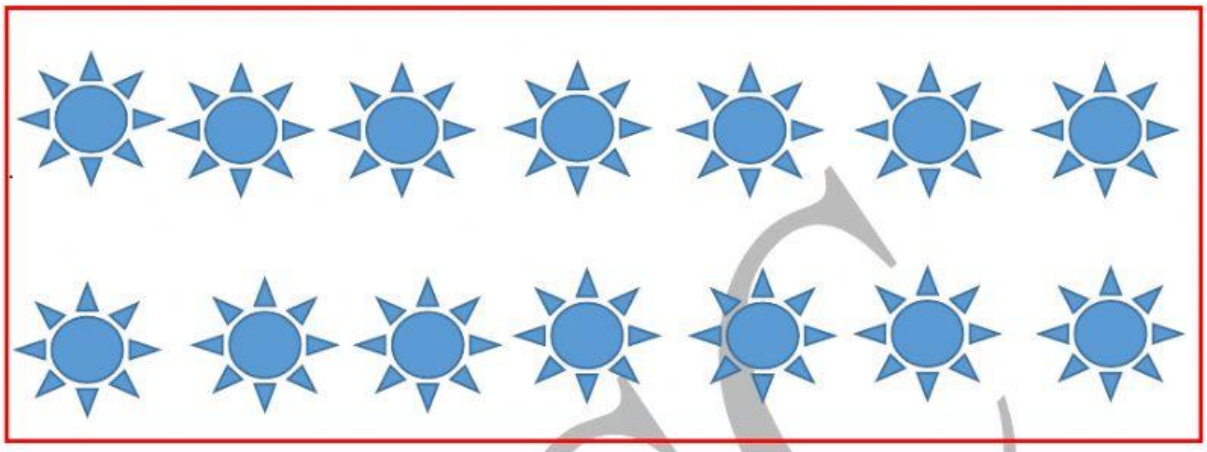

How many groups? =

Total numbers of 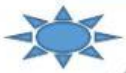 =

(B). Divide 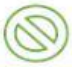 *in groups of 4 and count:*

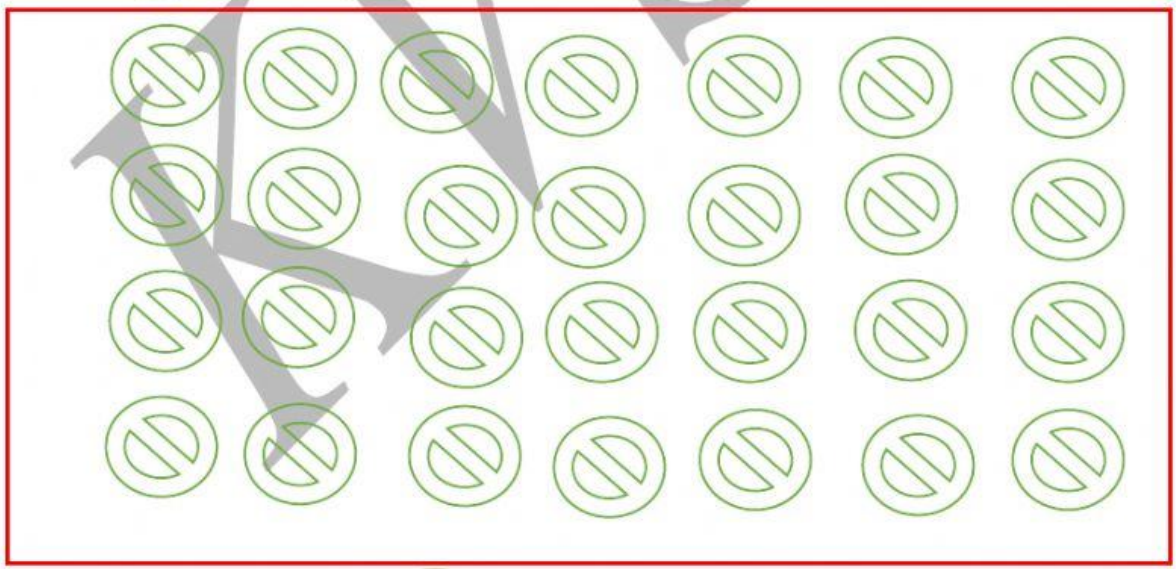

How many groups of 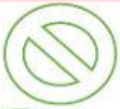 :

Total numbers of 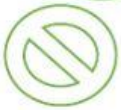 :

KVSC

LIVEWORKSHEETS