La mitad ¿Es igual a la derecha que a la izquierda?

¿Es igual?

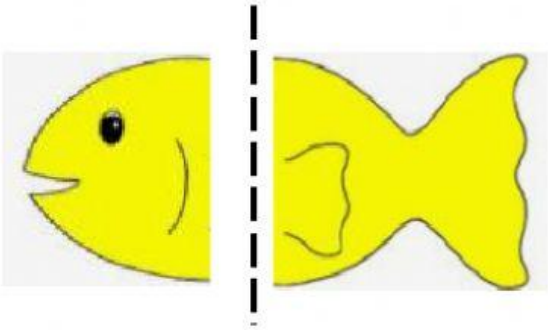

Sí No

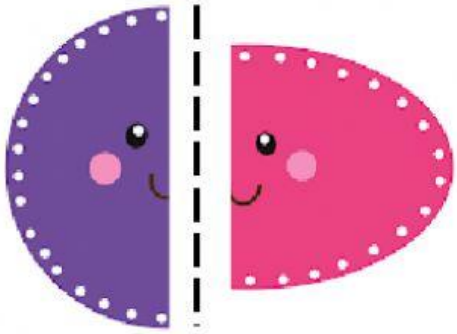

Sí No

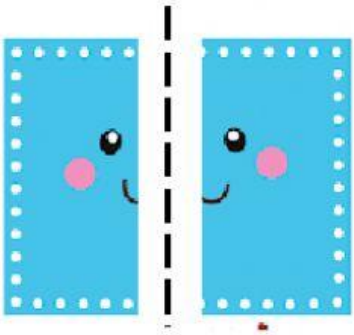

Sí No

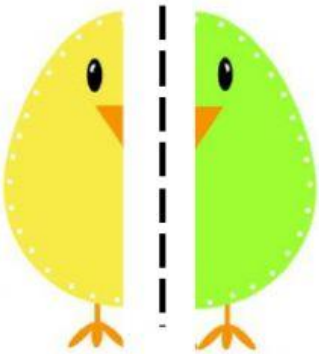

Sí No

LIVEWORKSHEETS

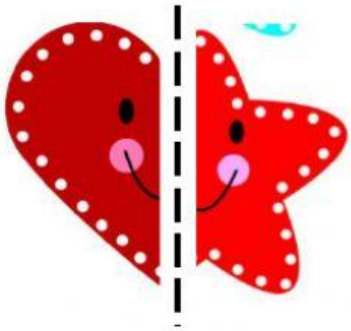

Sí | No

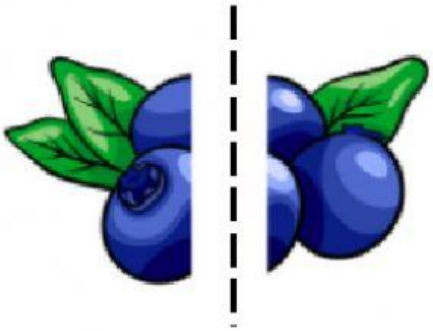

Sí | No

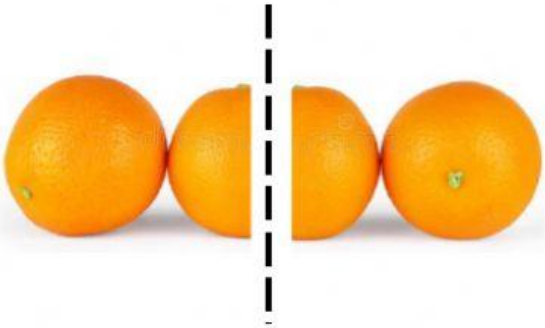

Sí | No

LIVEWORKSHEETS