D.A.V. PUBLIC SCHOOL, ROHINI

CLASS 1 MATHS

Q. Number them - from the smallest to biggest

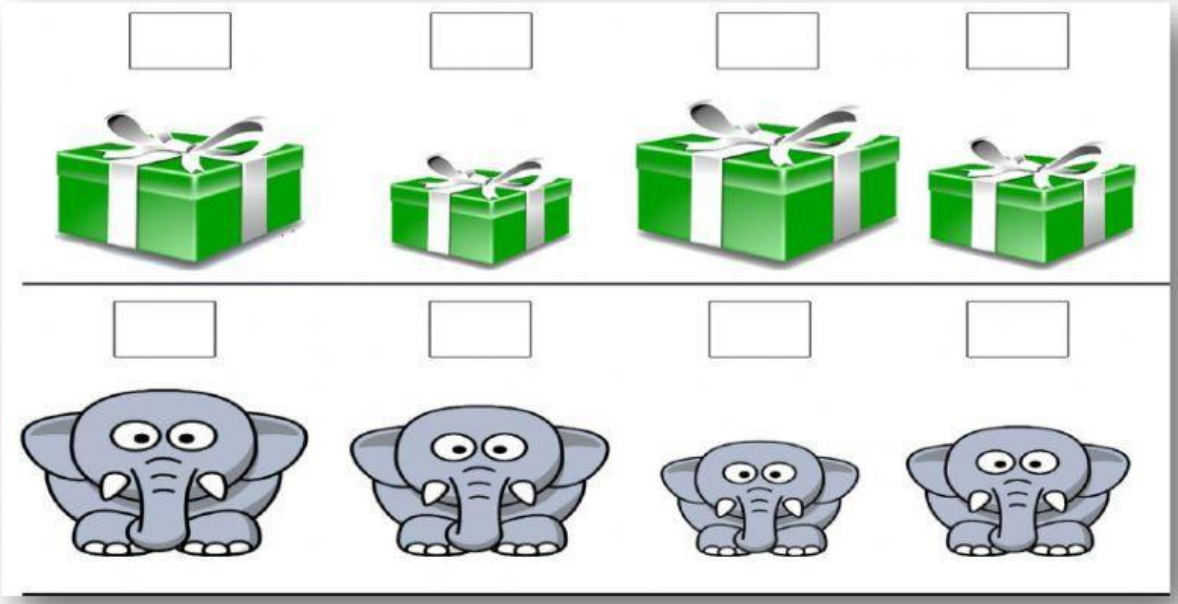

Q. Number them – from the tallest to shortest.

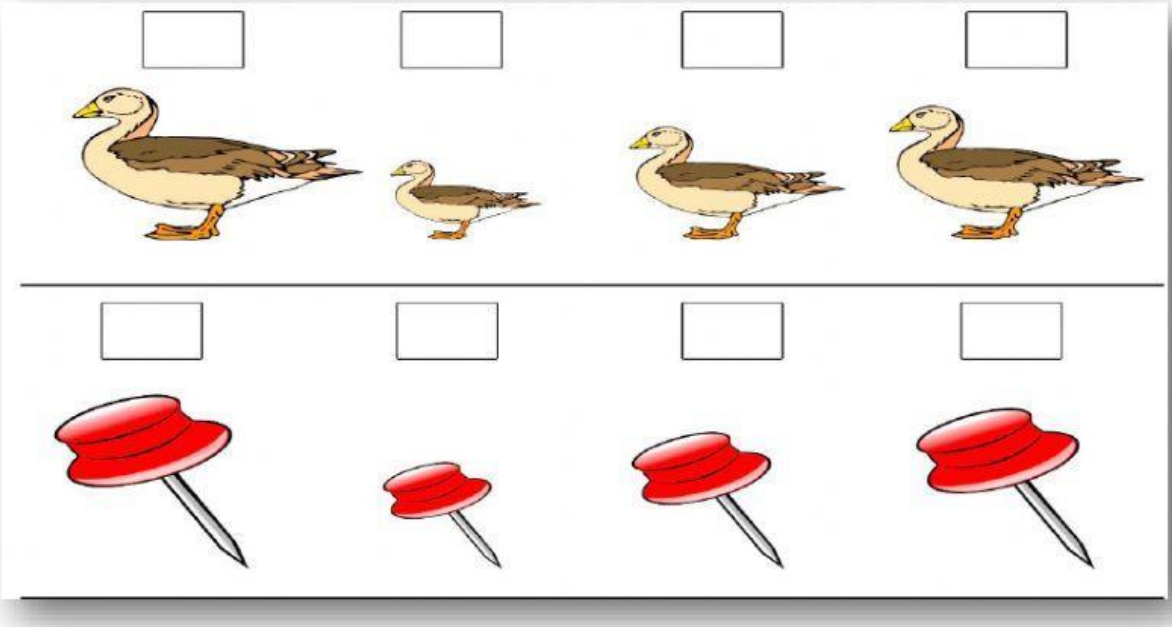

LIVEWORKSHEETS