




ATIVIDADES


1) Conte e descubra quantos animais há em cada conjunto:





















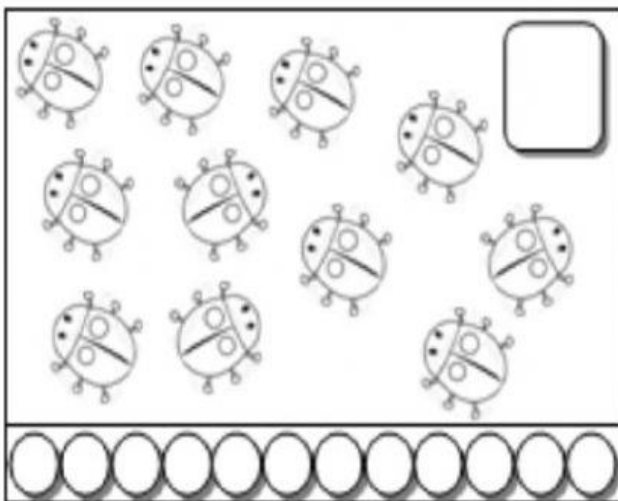




- Colorir o conjunto que tem o maior número de animais.

2) Complete a tabela com os números faltosos:

0		2			5	6				10
	12			15				19	20	

ATIVIDADES

- Conte e descubra quantos animais há em cada conjunto:



- Colorir o conjunto que tem o maior número de animais.

