SECRETARIA MUNICIPAL DE EDUCAÇÃO | Prefeitura de ANÁPOLIS

Talentos do CORAÇÃO

Escola Municipal

Anápolis, de de

Professor (a):

Estudante:

Turma:

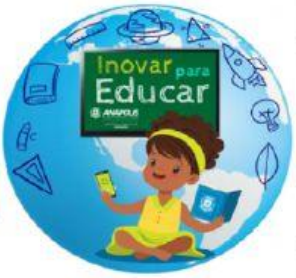

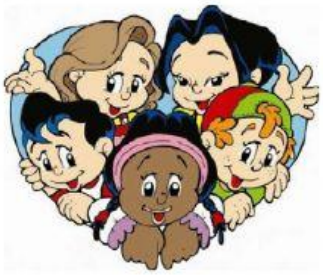

OLÁ, TURMINHA! VAMOS FICAR CRAQUES NAS DEZENAS?

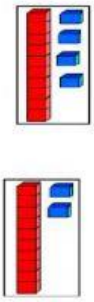

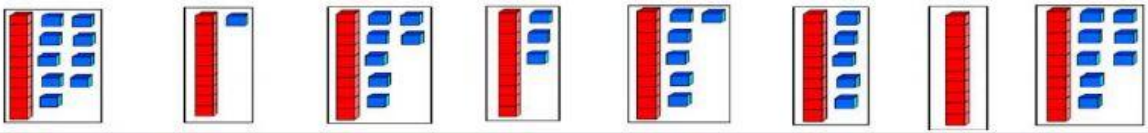

OBSERVE OS NÚMEROS E ARRASTE AS QUANTIDADES PARA DENTRO DOS QUADRADINHOS.

10		11	
12		13	
14		15	
16		17	
18		19	

LIVEWORKSHEETS

LIGUE OS NÚMEROS ÀS SUAS REPRESENTAÇÕES:

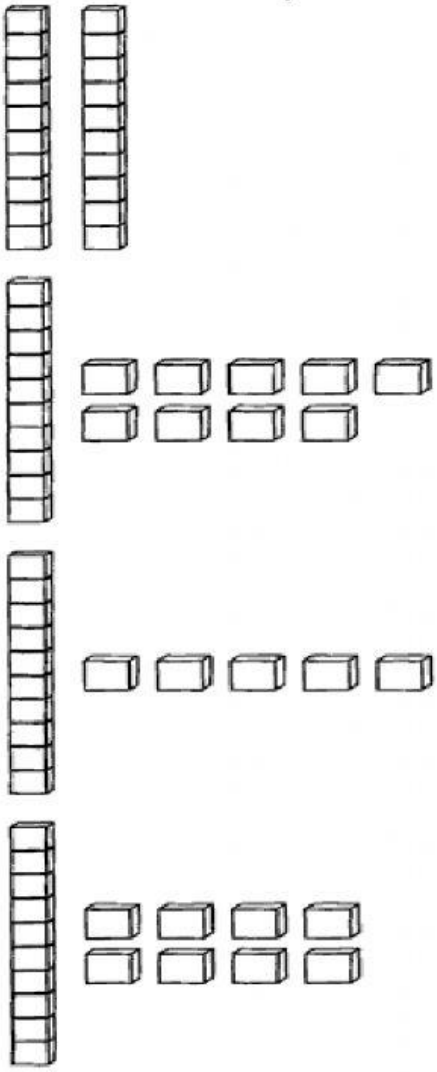

D	U
2	0

D	U
1	5

D	U
1	8

D	U
1	9

ATRAVÉS DAS REPRESENTAÇÕES, DESCUBRA AS QUANTIDADES:

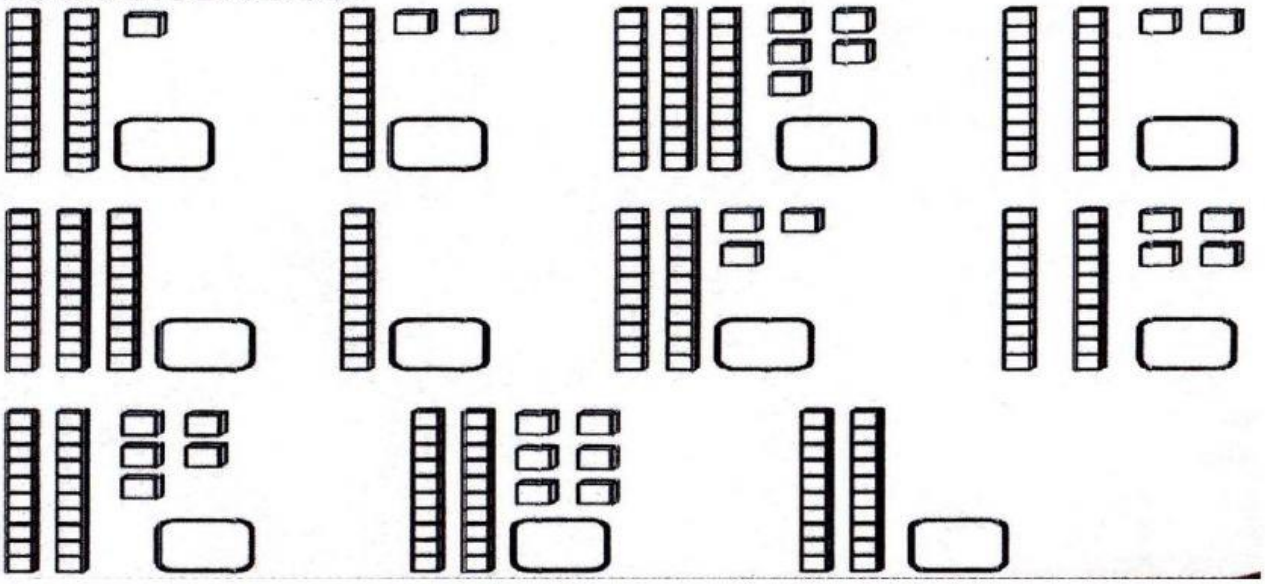

LIVEWORKSHEETS

Você brilhou!

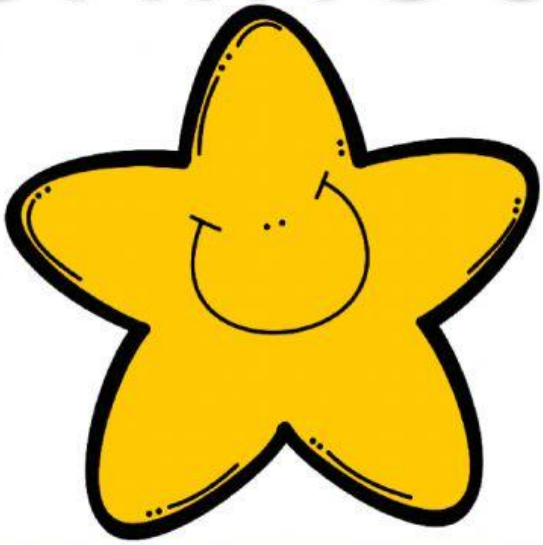

TIRE UM PRINT DE TODA A ATIVIDADE E ENVIE PARA WHATSAPP!

LIVEWORKSHEETS