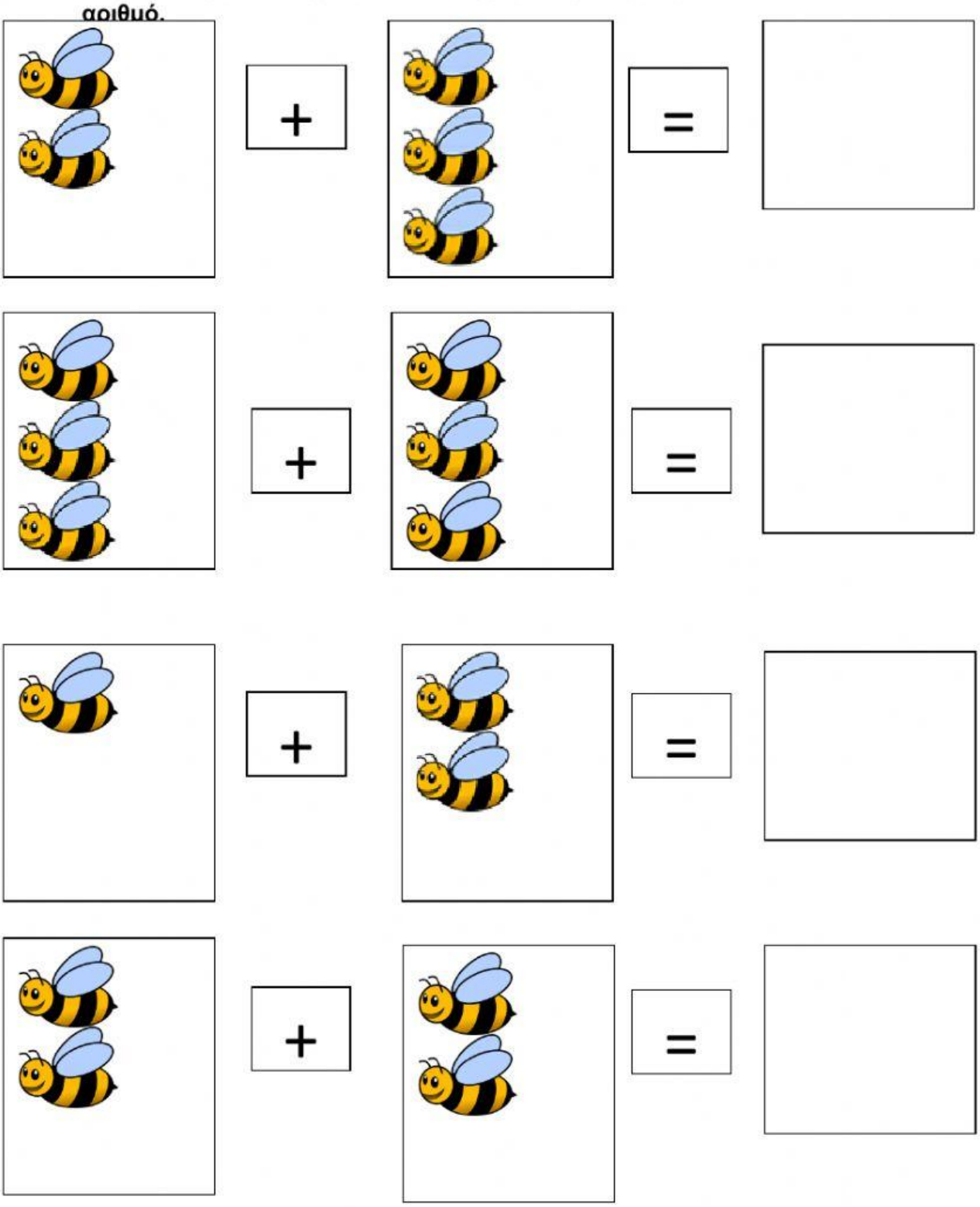

Μέτρησε τις μέλισσες, πρόσθεσε τις ομάδες και γράψε τον σωστό αριθμό.

Δημιουργός: Καραπά Χριστίνα, 5ο Νηπιαγωγείο Θέρμης

LIVEWORKSHEETS