Which group has more?

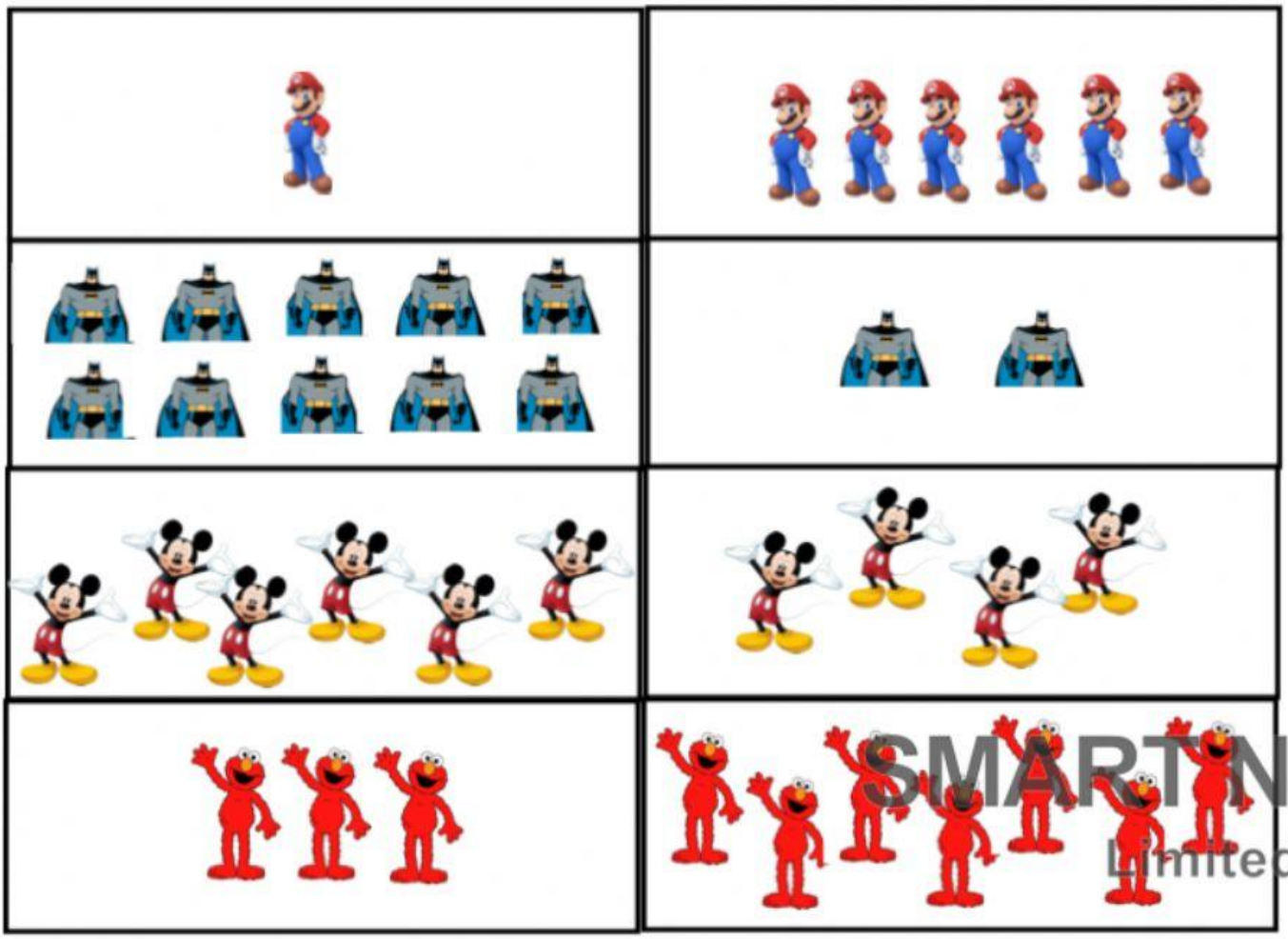

SMART Not
Limited Mo

T.P.: I will identify set with less/more. K.CC.6, K.MD.2, K.OA.1, K.OA.2