Preparación Evaluación Matemática

Nombre: _____

1. Escribe los números representados con los bloques.

a)

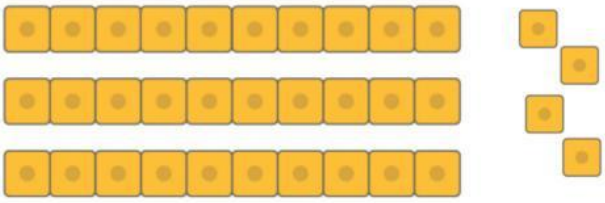

b)

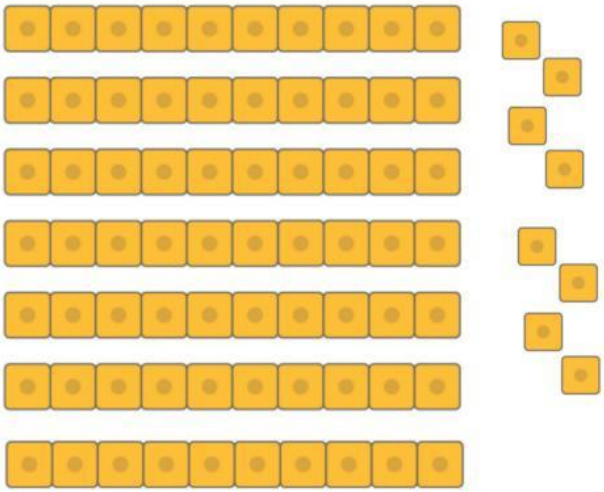

b)

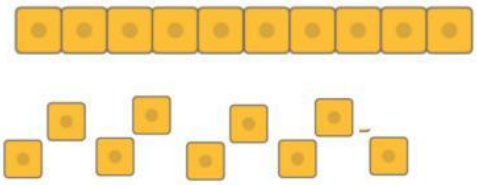

LIVEWORKSHEETS

2.

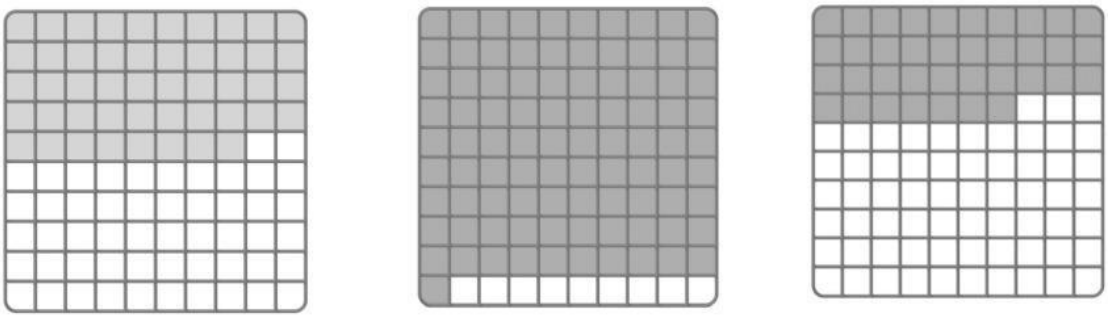

Cuántos cuadraditos quedan por pintar?

___ + ___ = 100 ___ + ___ = 100 ___ + ___ = 100

3.

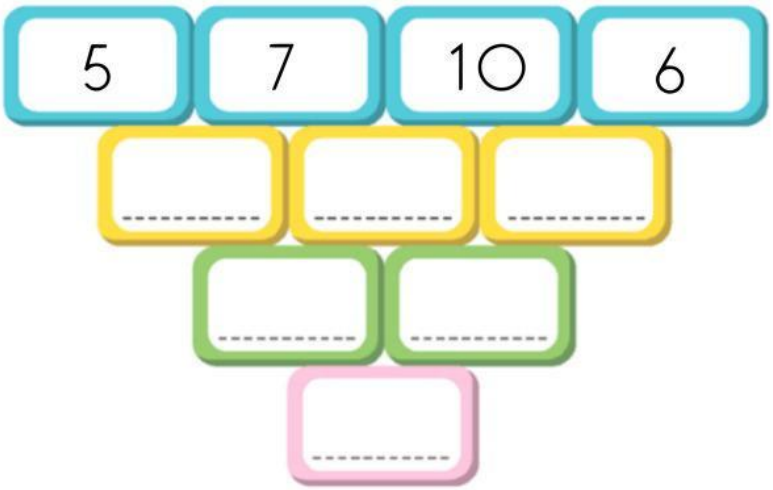

Completa la siguiente suma en cascada

4.

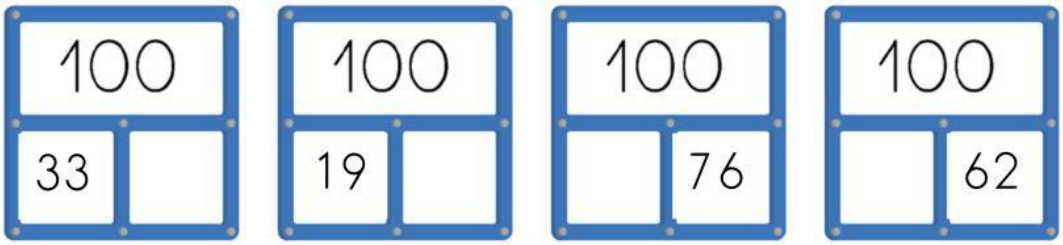

Completa las cajitas aditivas

LIVEWORKSHEETS