MATEMÁTICAS

LA ENSALADA DE LAS SUMAS Y RESTAS

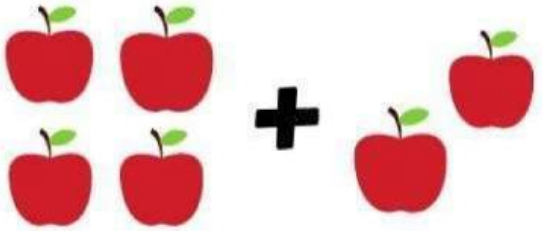

4 + 2 = ☐

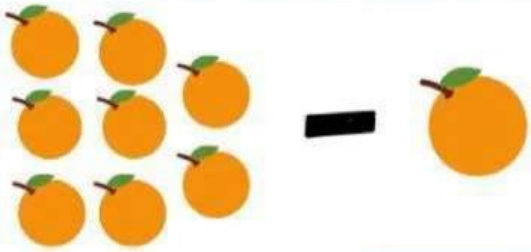

8 - 1 = ☐

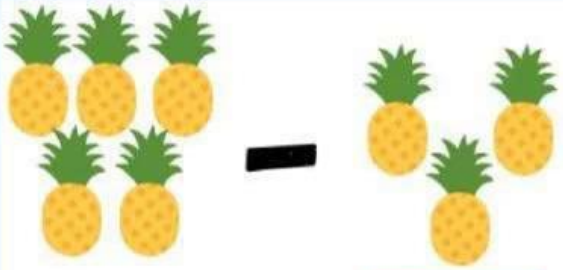

5 - 3 = ☐

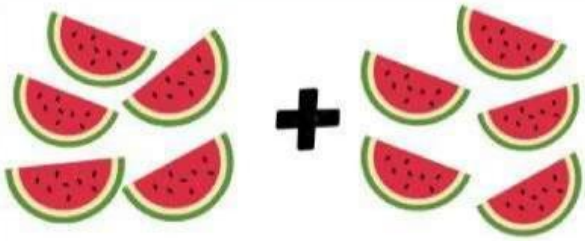

5 + 5 = ☐

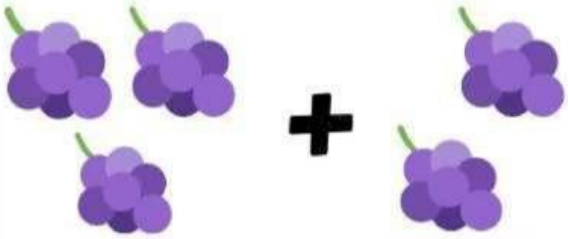

3 + 2 = ☐

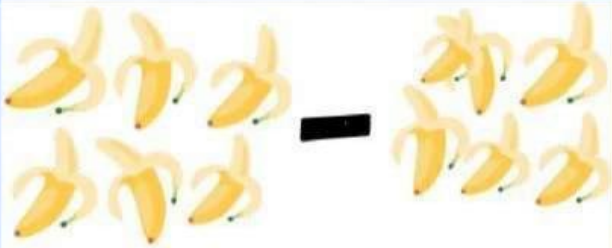

6 - 5 = ☐

LIVEWORKSHEETS