LKPD

Matematika

Tema: Pecahan

Nama: _____

Kelas: **IV (Empat)**

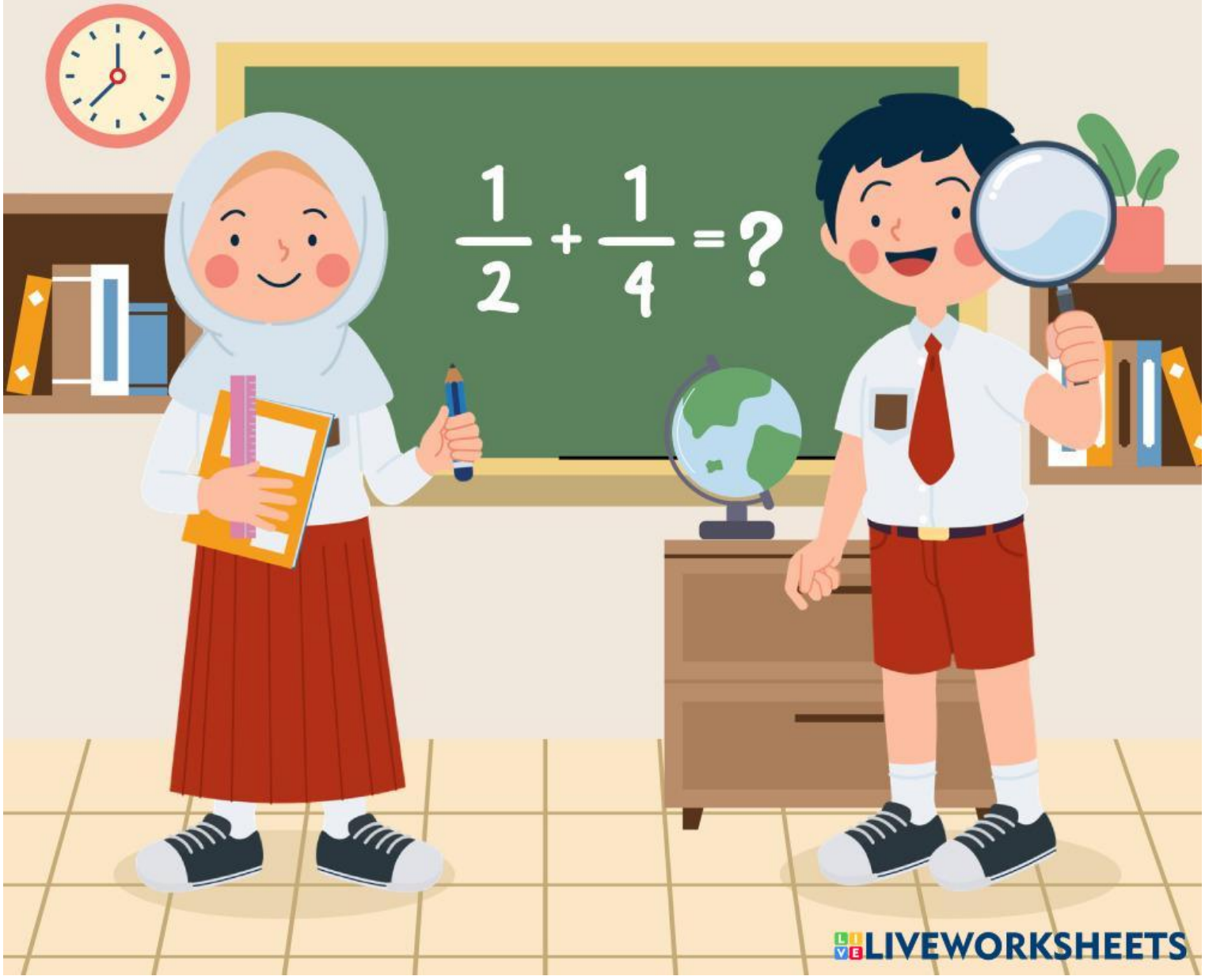

LIVEWORKSHEETS

LKPD
Bilangan Pecahan

Perhatikan Video berikut ini

Perhatikan materi presentasi berikut

PPTX

WWW

Materi

Materi

LIVEWORKSHEETS

Nama :

Kelas :

Pecahan Senilai

Isilah titik-titik di bawah ini dengan bilangan pecahan sesuai daerah yang diwarnai!

Contoh :

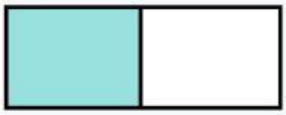

$= \frac{1}{2}$

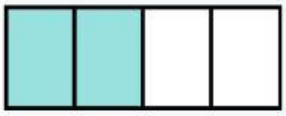

$= \frac{2}{4}$

$\frac{1}{2} = \frac{2}{4}$

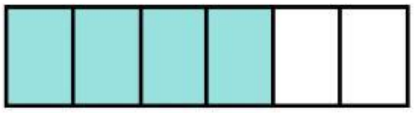

$= \frac{\square}{\square}$

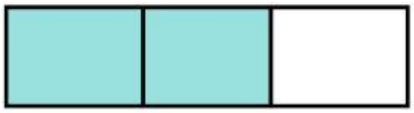

$= \frac{\square}{\square}$

$\frac{\square}{\square} = \frac{\square}{\square}$

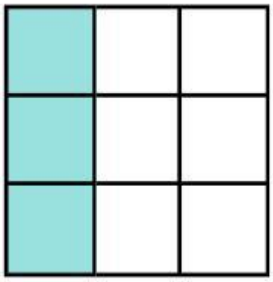

$= \frac{\square}{\square}$

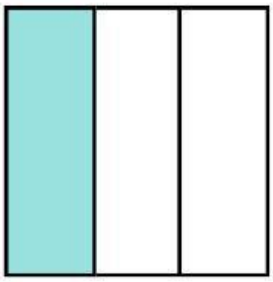

$= \frac{\square}{\square}$

$\frac{\square}{\square} = \frac{\square}{\square}$

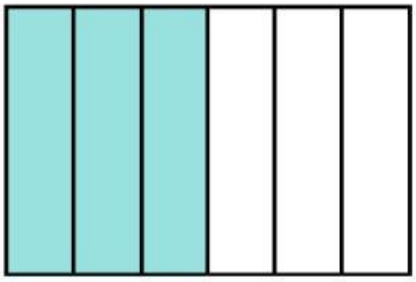

$= \frac{\square}{\square}$

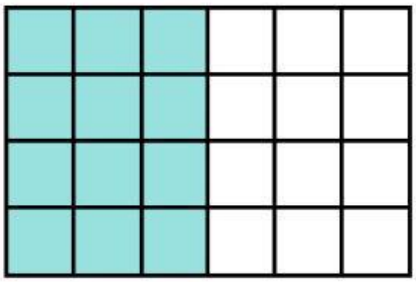

$= \frac{\square}{\square}$

$\frac{\square}{\square} = \frac{\square}{\square}$

LIVEWORKSHEETS