Nama : Kelas :

Luas Bangun Datar

Hitunglah luas bangun datar di bawah dengan benar!

Bangun Datar	Nama Jenis	Rumus Luas	Hasil
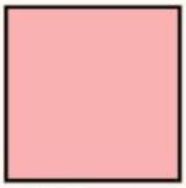 12 cm			
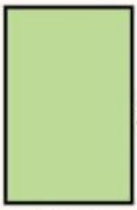 15 cm 7cm			
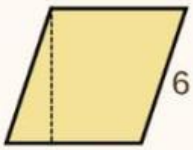 6 cm 10 cm			
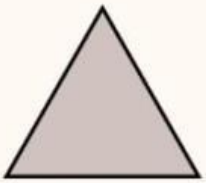 6 cm			
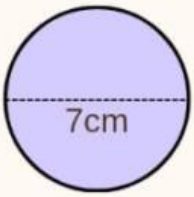 7cm			

LIVEWORKSHEETS