Nama :

Kelas :

Pecahan

Kerjakan soal pecahan berikut ini!

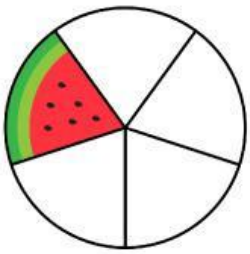

= $\frac{\square}{\square}$

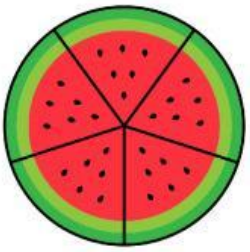

= $\frac{\square}{\square}$

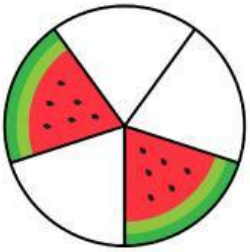

= $\frac{\square}{\square}$

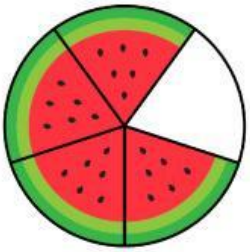

= $\frac{\square}{\square}$

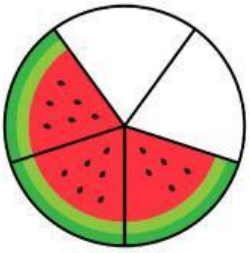

= $\frac{\square}{\square}$

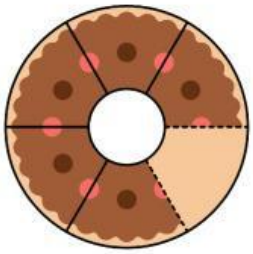

= $\frac{\square}{\square}$

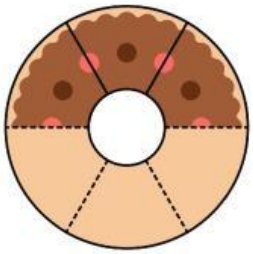

= $\frac{\square}{\square}$

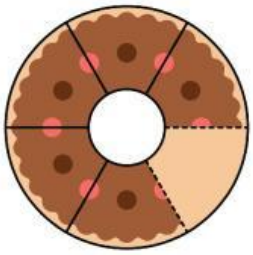

= $\frac{\square}{\square}$

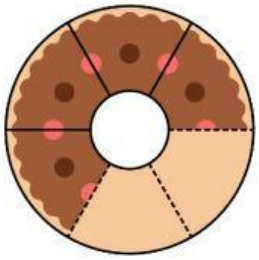

= $\frac{\square}{\square}$

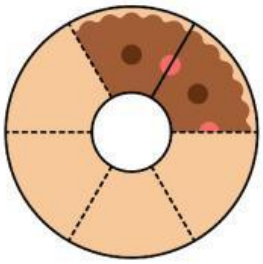

= $\frac{\square}{\square}$

LIVEWORKSHEETS