LKPD
Matematika

Tema: Mengenal Pecahan

Nama: _____ Kelas: _____

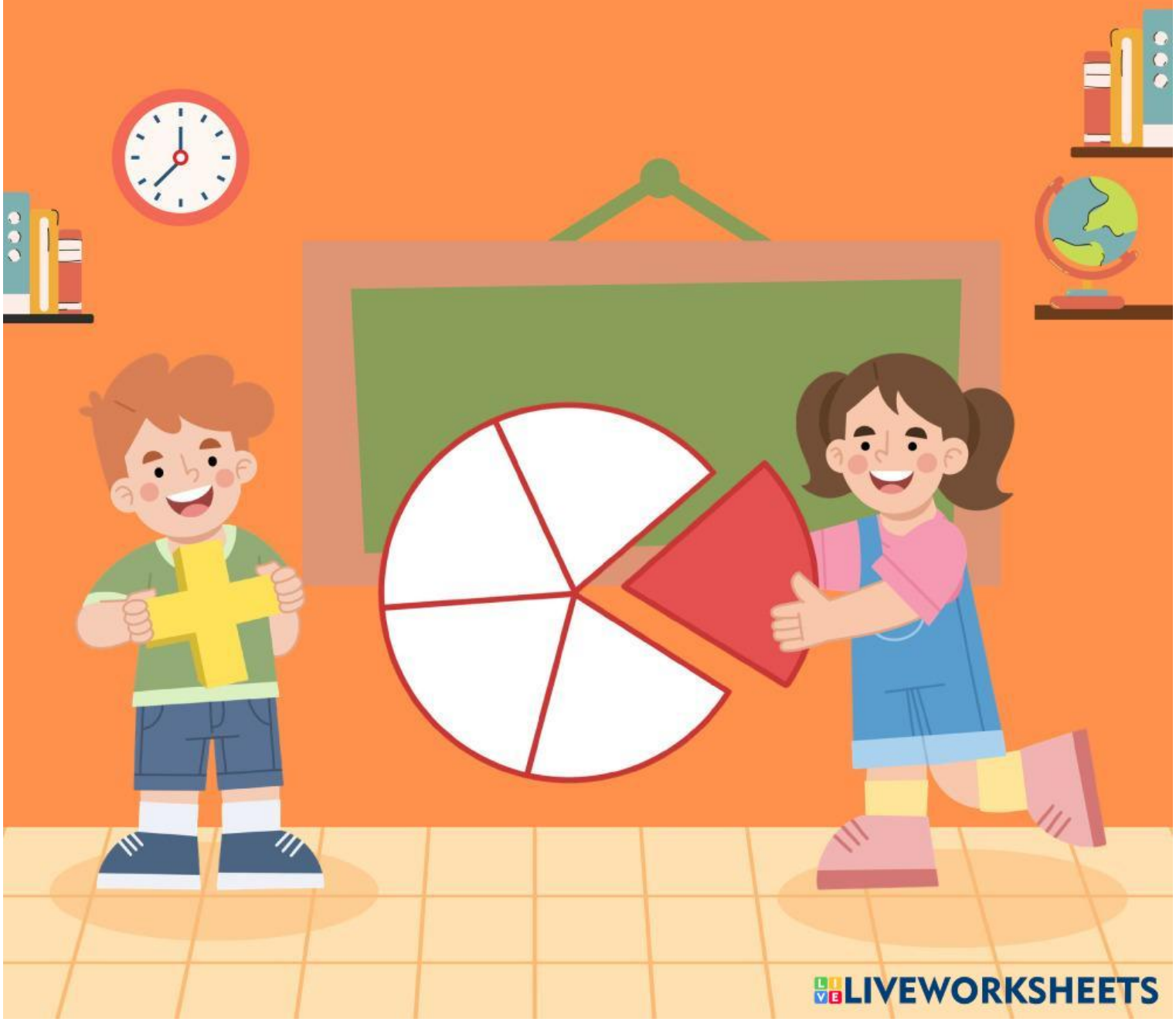

LIVEWORKSHEETS

Pecahan Biasa

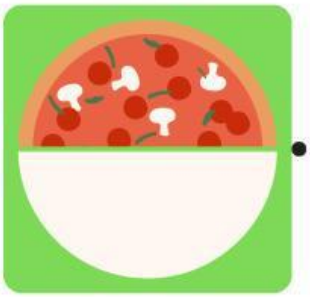

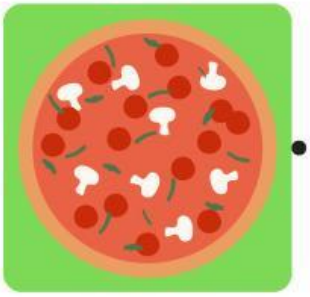

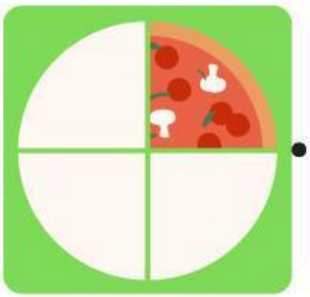

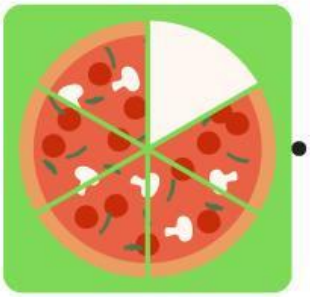

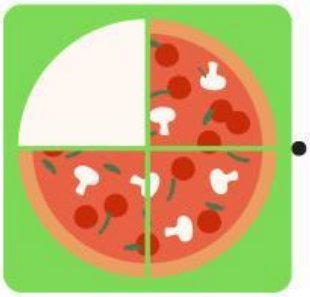

Hubungkan gambar sisa potongan pizza dengan pecahan yang tepat.

LIVEWORKSHEETS

Ayo Kerjakan!

Ubah gambar dalam kotak menjadi pecahan biasa

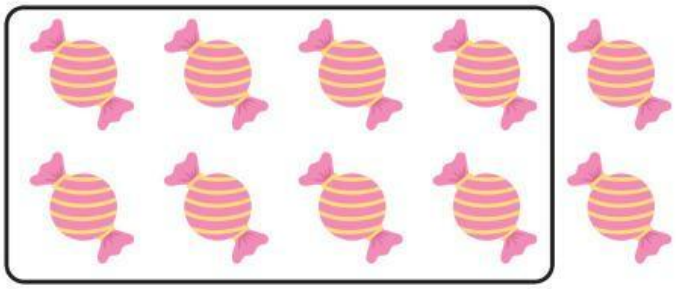

= ___

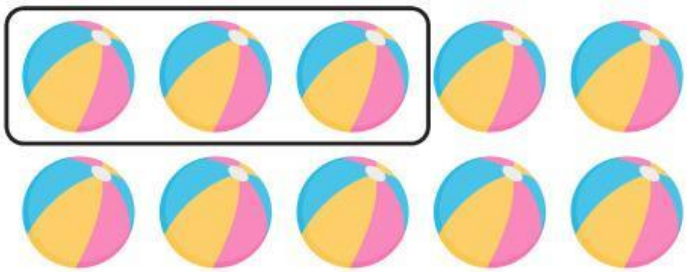

= ___

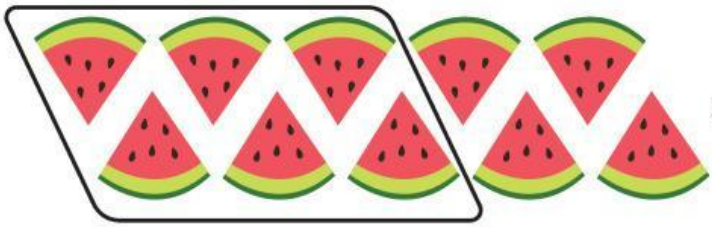

= ___

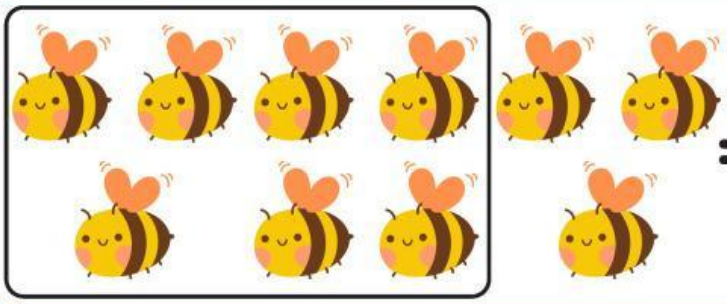

= ___

LIVEWORKSHEETS

Nama :

Kelas :

Pecahan

Kerjakan soal pecahan berikut ini!

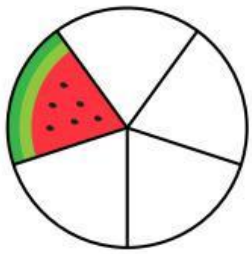

= $\frac{\square}{\square}$

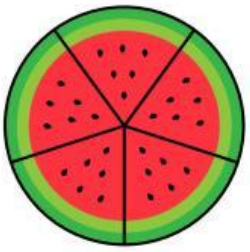

= $\frac{\square}{\square}$

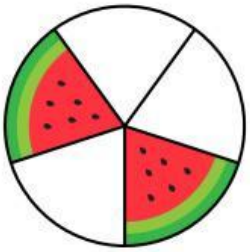

= $\frac{\square}{\square}$

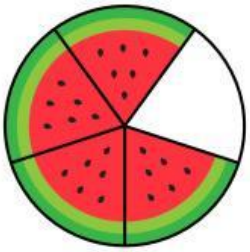

= $\frac{\square}{\square}$

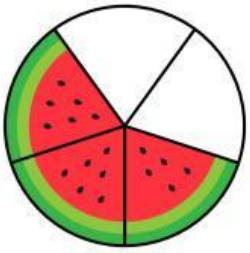

= $\frac{\square}{\square}$

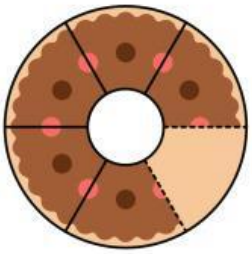

= $\frac{\square}{\square}$

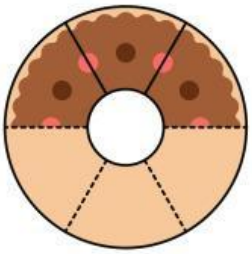

= $\frac{\square}{\square}$

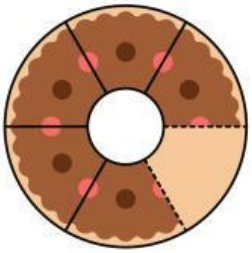

= $\frac{\square}{\square}$

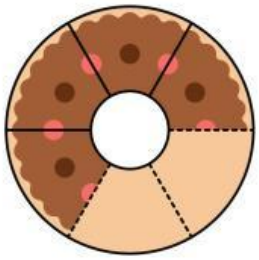

= $\frac{\square}{\square}$

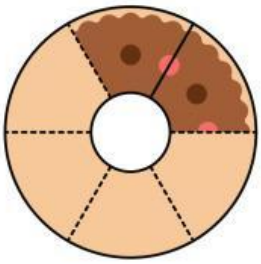

= $\frac{\square}{\square}$

LIVEWORKSHEETS