BEACONHOUSE SCHOOL SYSTEM

Kindergarten Campus F-7/4, ISLAMABAD

Name:_____ Date: _____

Finger Addition

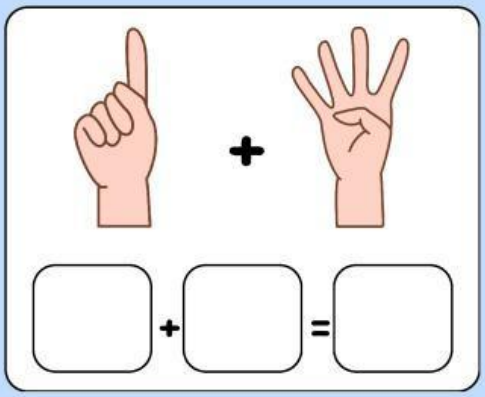

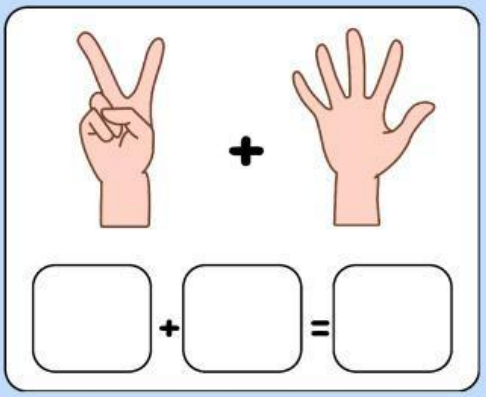

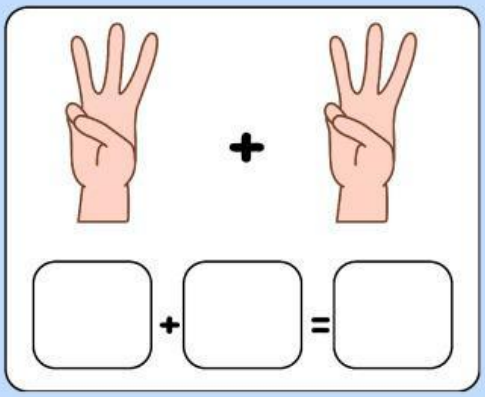

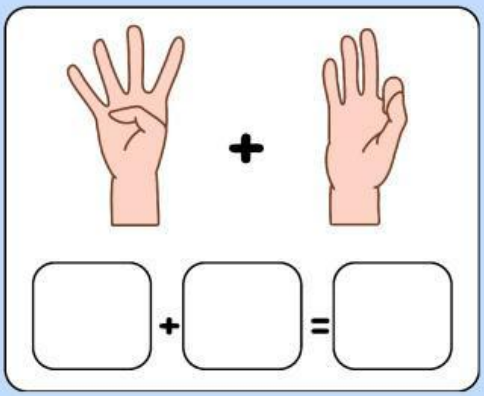

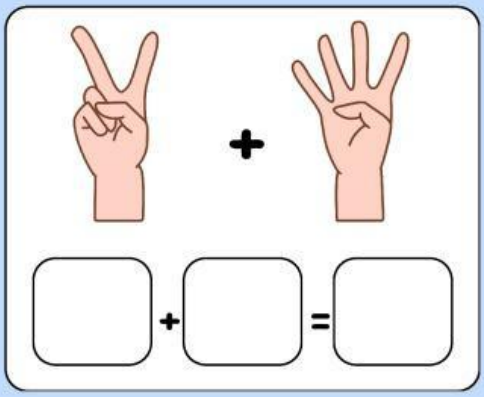

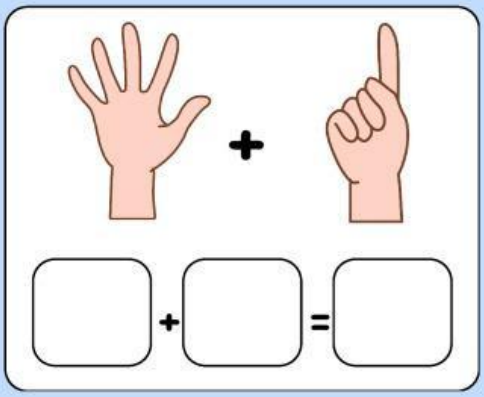

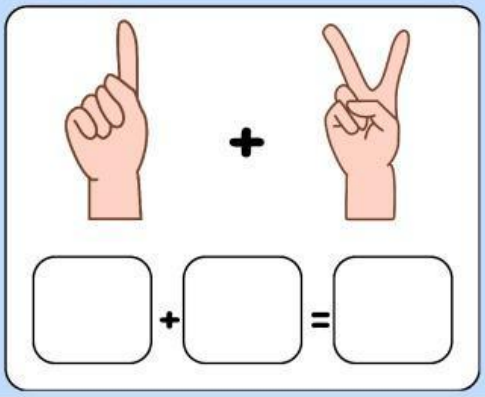

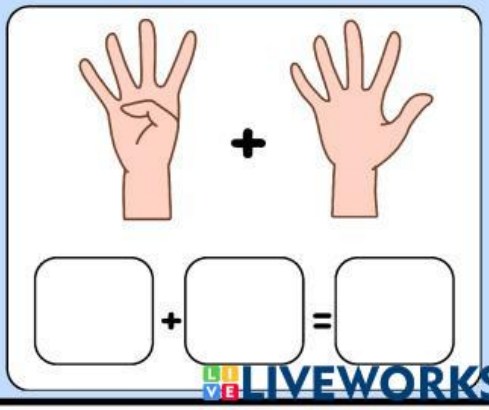

Count the fingers, fill in the boxes and complete the additions.

LIVEWORKSHEETS

BEACONHOUSE SCHOOL SYSTEM

Kindergarten Campus F-7/4, ISLAMABAD

Name:_____ Date: _____

Sweet Subtraction

Instructions: Use the objects to make a subtraction sentence and write the answer.

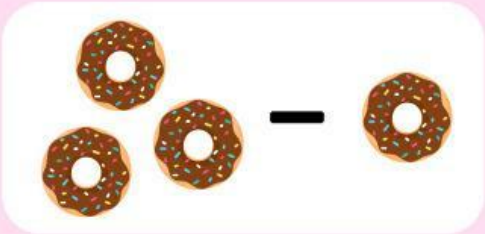

_ – _ = _

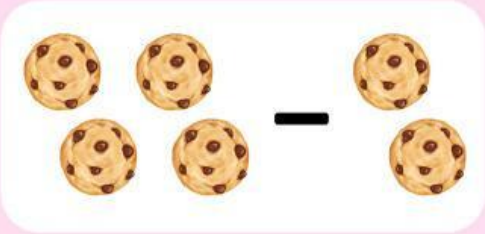

_ – _ = _

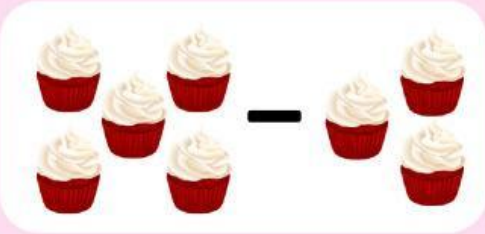

_ – _ = _

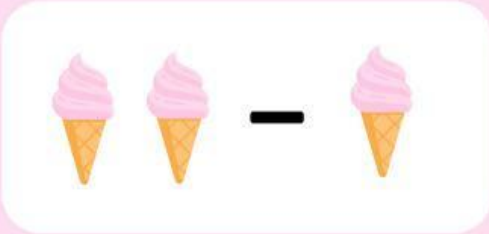

_ – _ = _

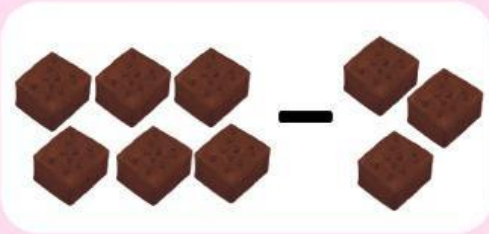

_ – _ = _

LIVEWORKSHEETS

BEACONHOUSE SCHOOL SYSTEM
Kindergarten Campus F-7/4, ISLAMABAD

Addition and Subtraction

Name : Date:

Directions: Fill with the correct answer!

5 + 3 =	9 - 3 =
4 + 2 =	8 - 4 =
3 + 1 =	7 - 6 =
1 + 2 =	6 - 2 =
3 + 4 =	5 - 3 =
6 + 4 =	4 - 1 =
7 + 3 =	3 - 2 =

LIVEWORKSHEETS