Name: Date:

APPLE MATH

Finish the exercises and write the answer in the apple.

7+1=

1+2=

5+3=

6+2=

2+0=

3+4=

5+0=

3+1=

5+2=

9+0=

4+4=

3+4=

2+4=

5+5=

1+3=

3+1=

4+6=

3+4=

2+6=

3+3=

2+6=

LIVEWORKSHEETS