LKPD
MATEMATIKA

Kelas 1 Sekolah Dasar

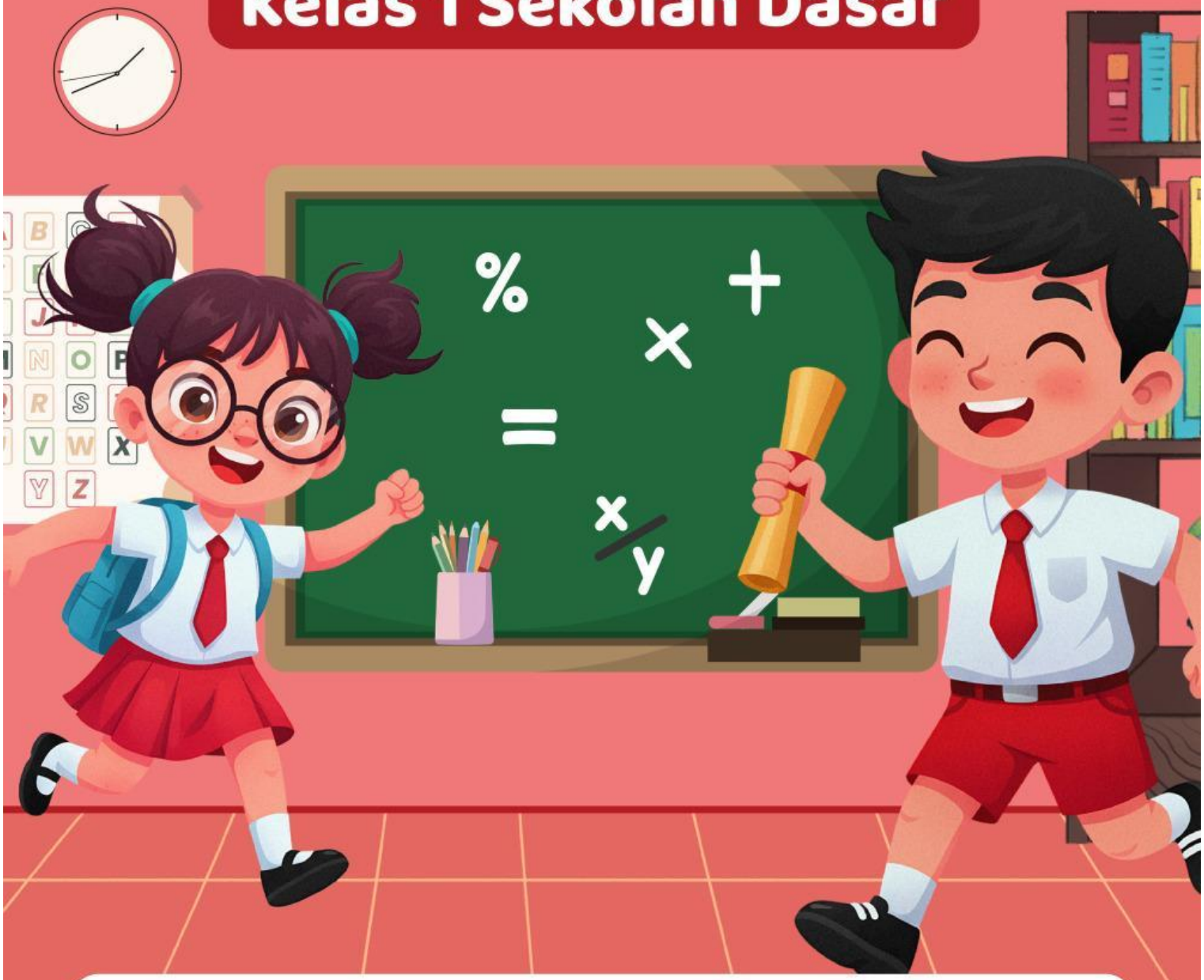

Nama: **Kelas:**

LIVEWORKSHEETS

Belajar Penjumlahan

Jumlahkan angka yang ada disetiap kotak lalu tulis hasilnya.

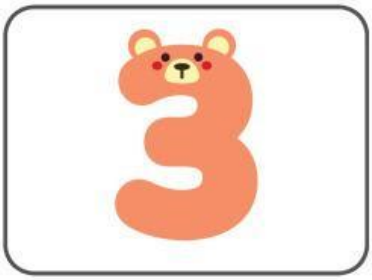 + 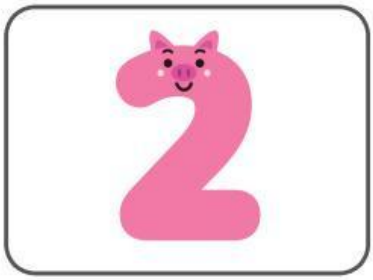 = ☐

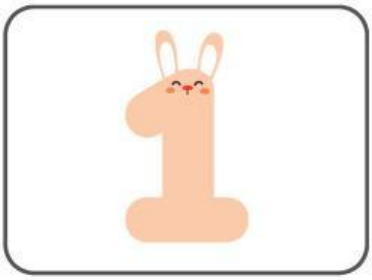 + 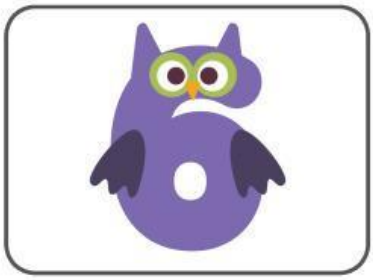 = ☐

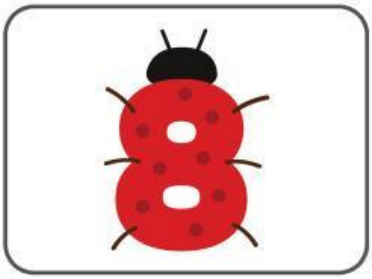 + 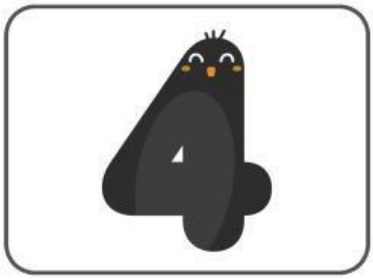 = ☐

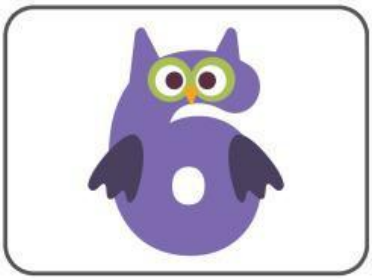 + 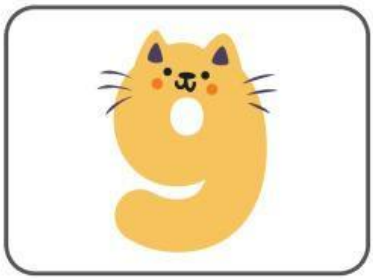 = ☐

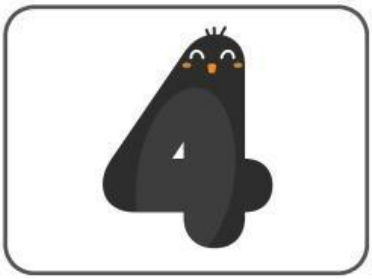 + 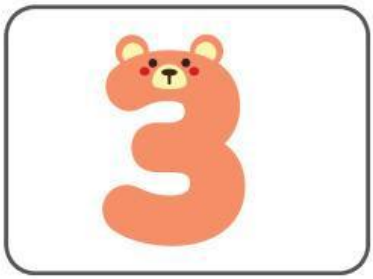 = ☐

LIVEWORKSHEETS

MENGHITUNG WORTEL

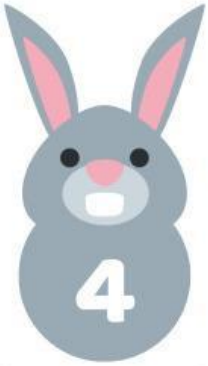

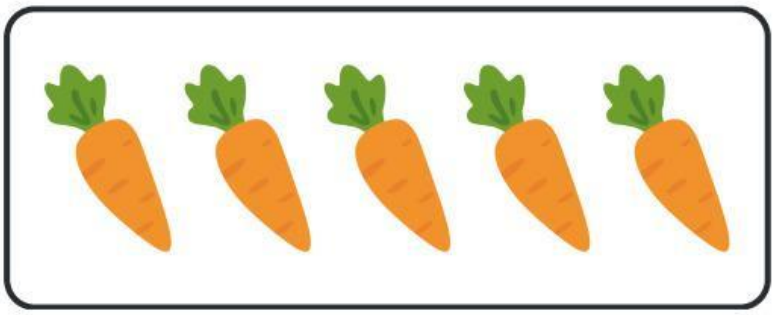

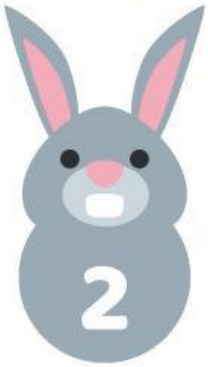

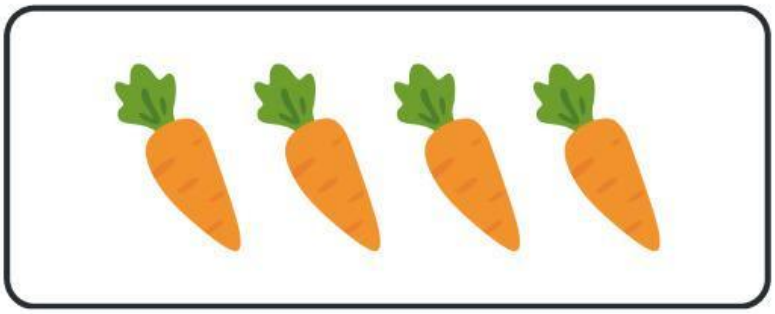

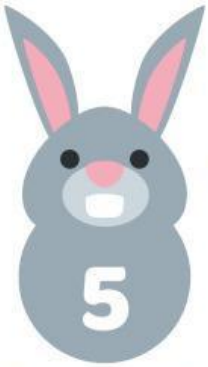

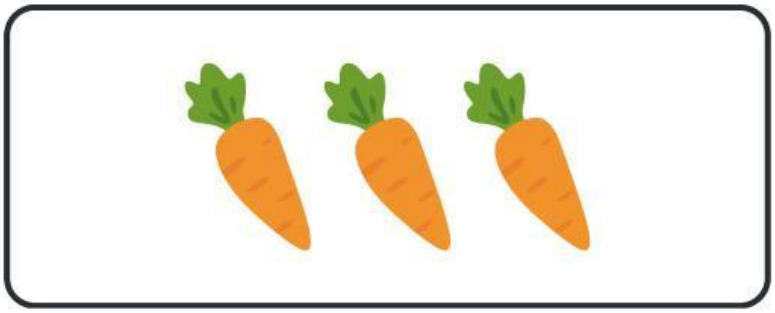

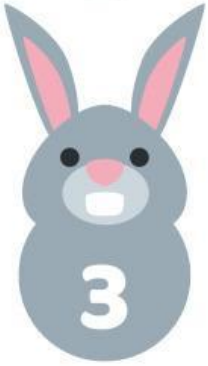

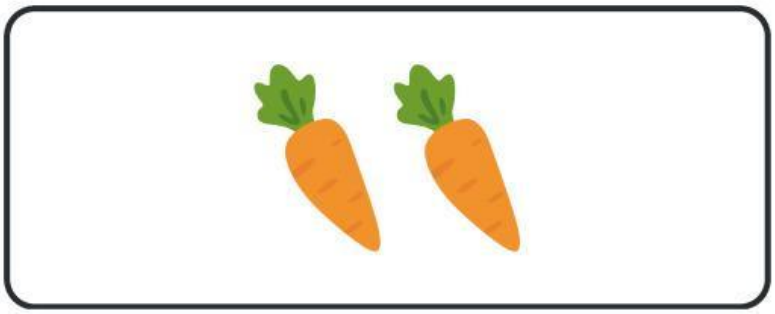

Hitung jumlah wortel disamping, lalu hubungkan garis yang sesuai dengan jumlah angka yang ada pada kelinci!

LIVEWORKSHEETS

COCOKKAN JARI DENGAN ANGKA

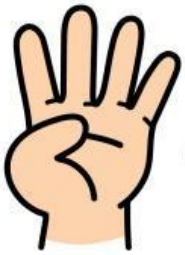

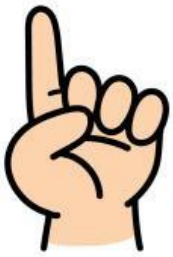

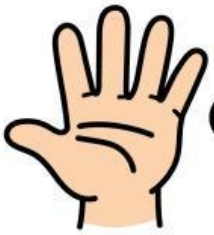

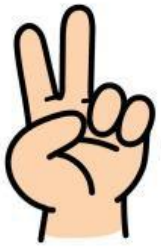

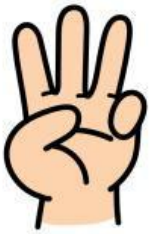

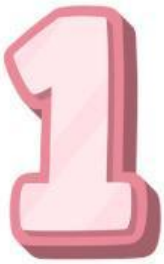

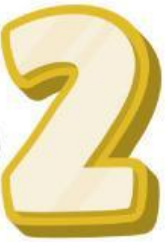

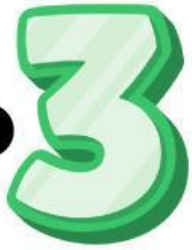

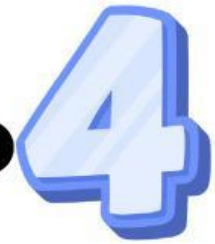

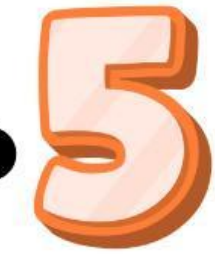

Menghubungkan gambar dengan angka sesuai jumlahnya!

LIVEWORKSHEETS

Menghitung Ikan

Ayo hitung dan beri tanda pada angka yang sesuai!

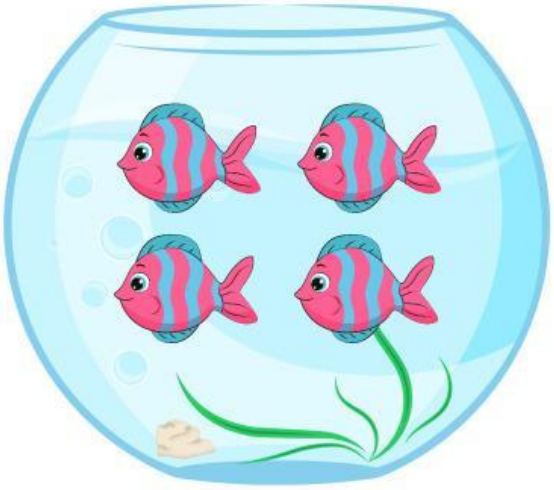

6	4	2

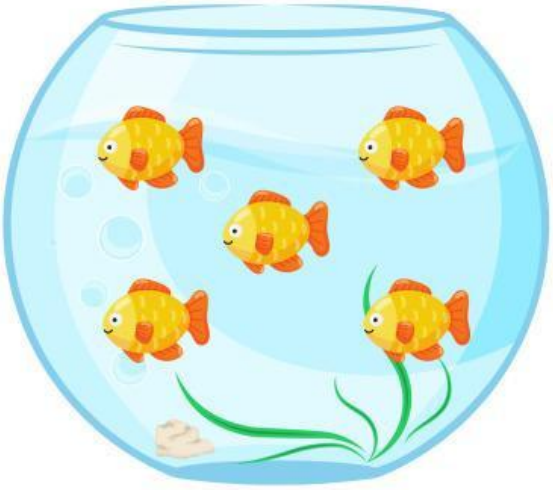

2	5	8

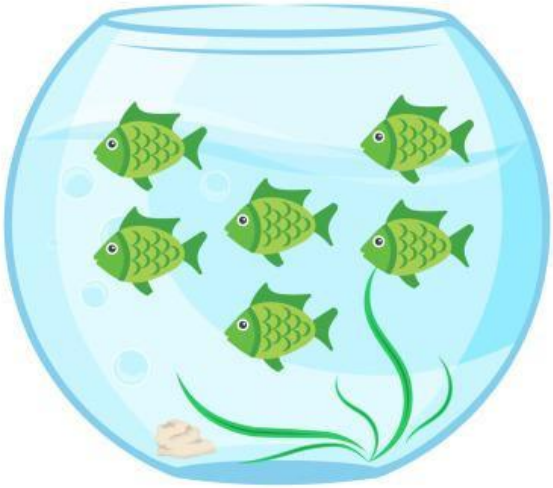

5	7	6

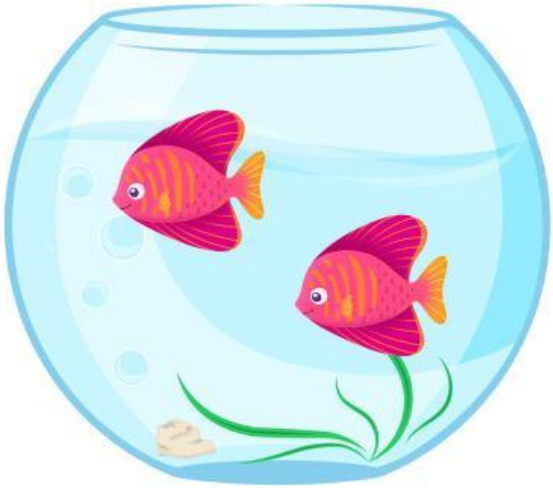

1	2	6

LIVEWORKSHEETS

MENCOCOKKAN ANGKA

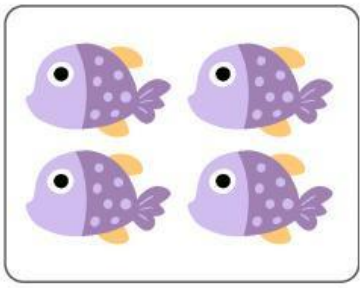

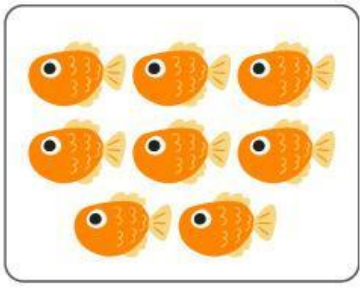

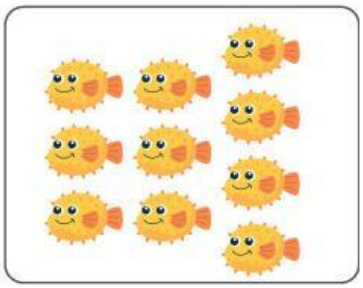

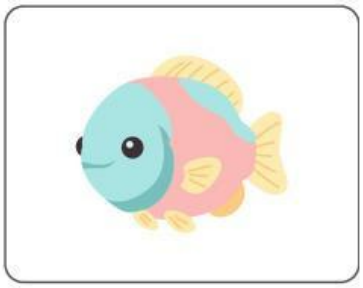

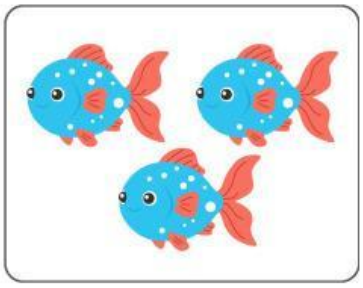

Hitung ikan dan pasangkan dengan angka yang tepat

1

2

3

4

5

6

7

8

9

10

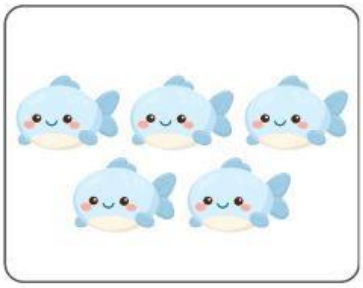

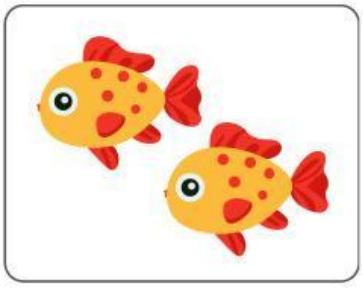

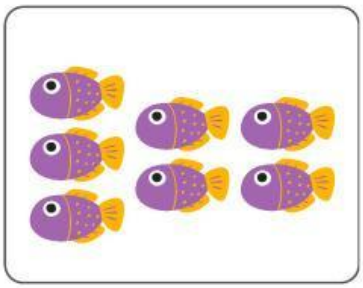

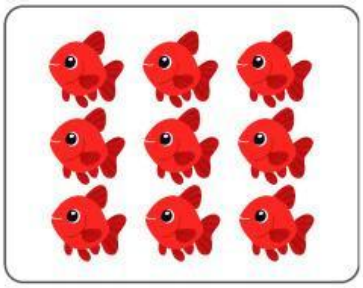

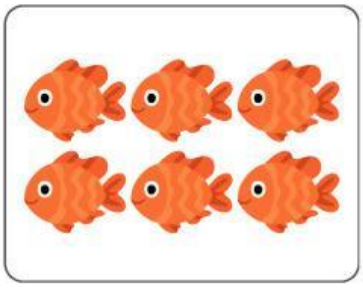

LIVEWORKSHEETS