Name:
Class:

ANGLE

Practice 1 Angles on a Straight Line

In each of the following diagrams, AB is a straight line. Find the unknown marked angles.

(a)

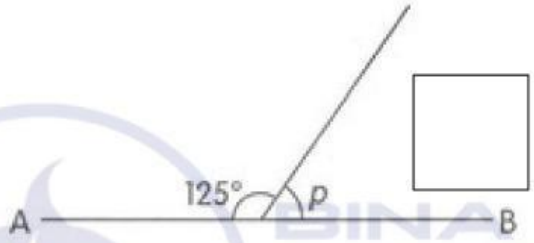

(b)

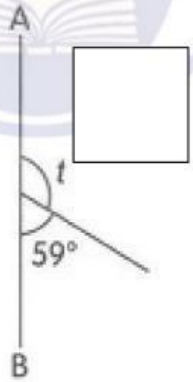

(c)

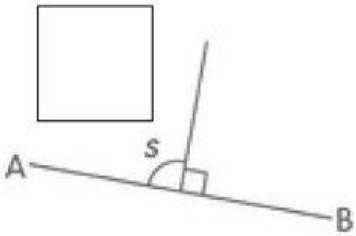

LIVEWORKSHEETS

(d)

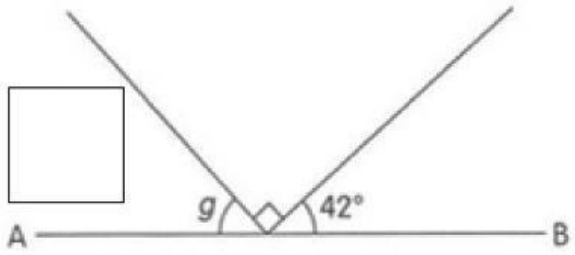

(e)

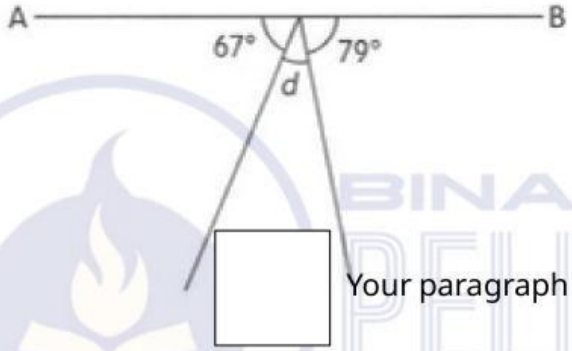

Your paragraph text

(f)

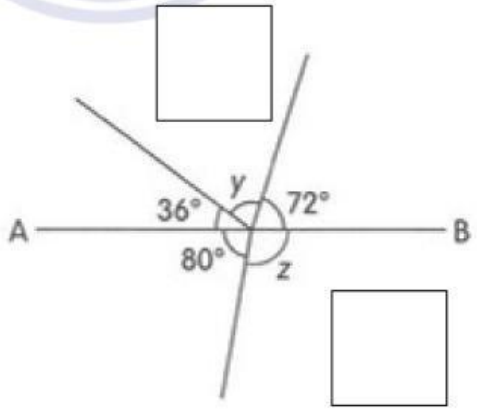

LIVEWORKSHEETS