Symmetry – Draw the line of symmetry

Grade 2 Geometry Worksheet

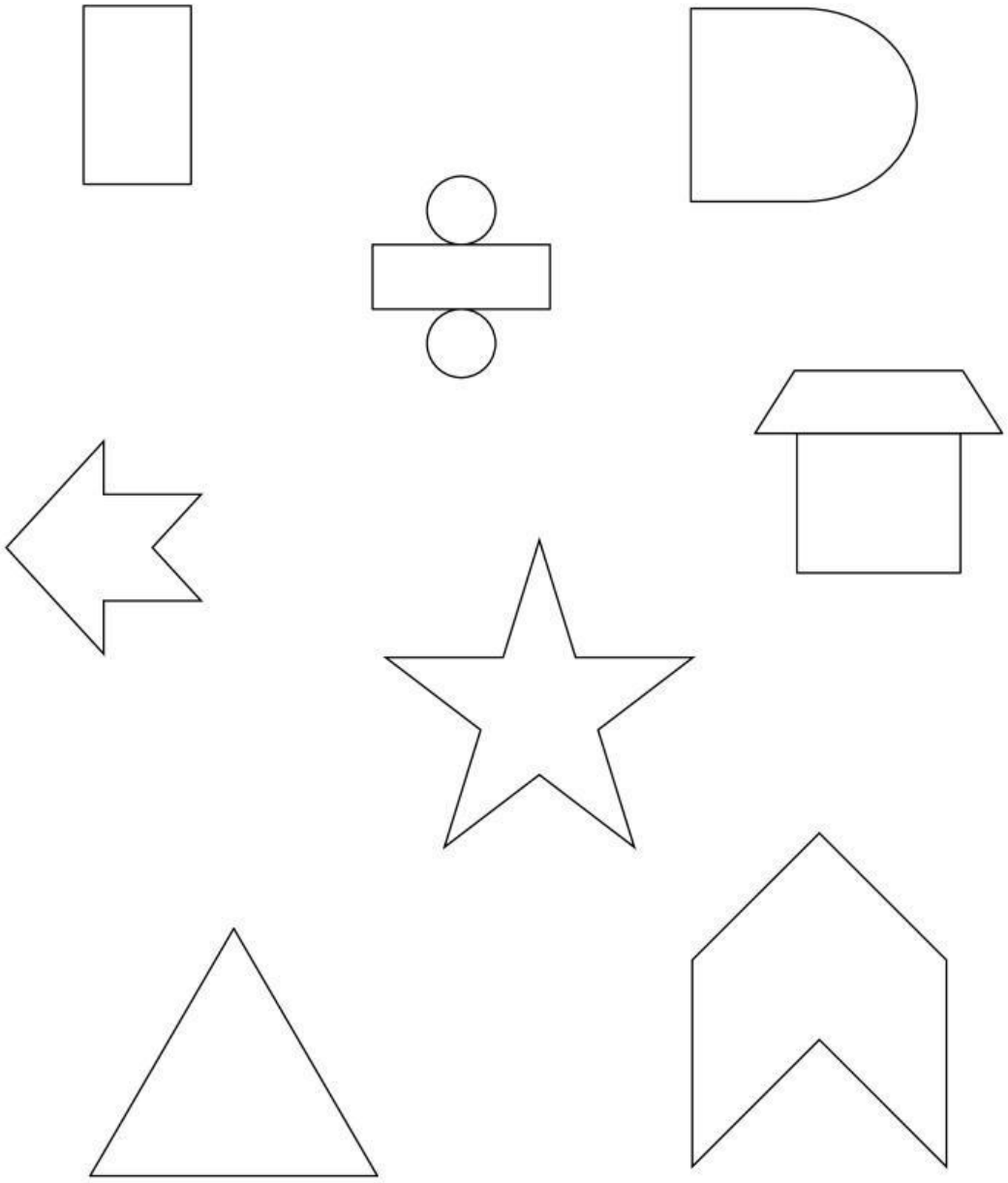

Draw a line that cuts the following shapes in half, so that each half reflects the other half through your line. *Hint: Some shapes can be cut in more than one way.*

© www.k5learning.com

LIVEWORKSHEETS

Answers

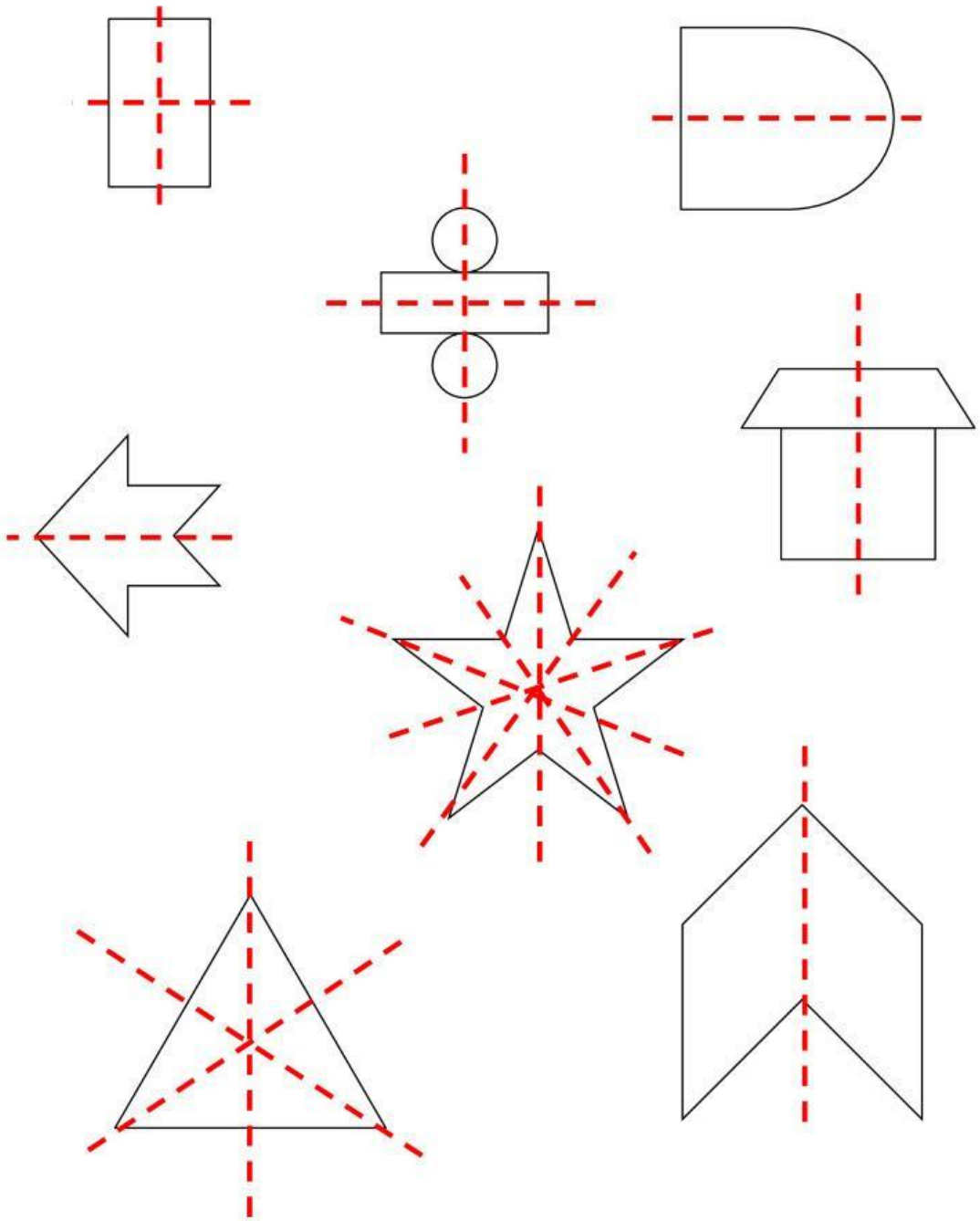

© www.k5learning.com
LIVEWORKSHEETS