Nama :

Kelas :

Belajar Perkalian

Cermati nilai bola di bawah ini, kemudian hitung hasilnya dengan benar!

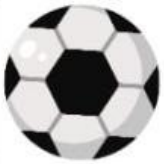 = 2

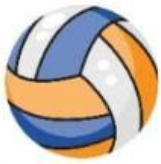 = 3

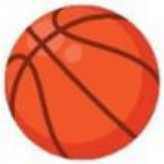 = 5

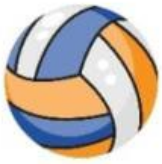 x 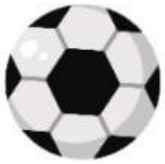 = _____

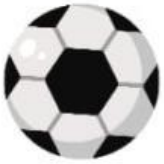 x 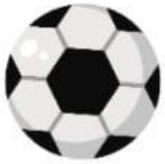 = _____

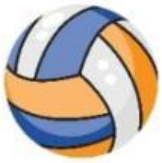 x 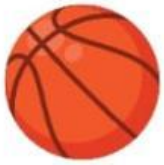 = _____

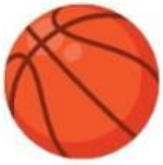 x 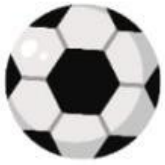 = _____

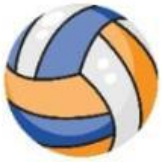 x 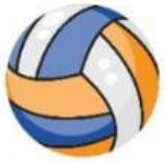 = _____

LIVEWORKSHEETS

SD NEGERI 1 BORCELLE

Nama: _____

Kelas: _____ Absen No: _____

Penilaian:

Nilai: _____ Paraf: _____

PERKALIAN TIGA DENGAN WORTEL

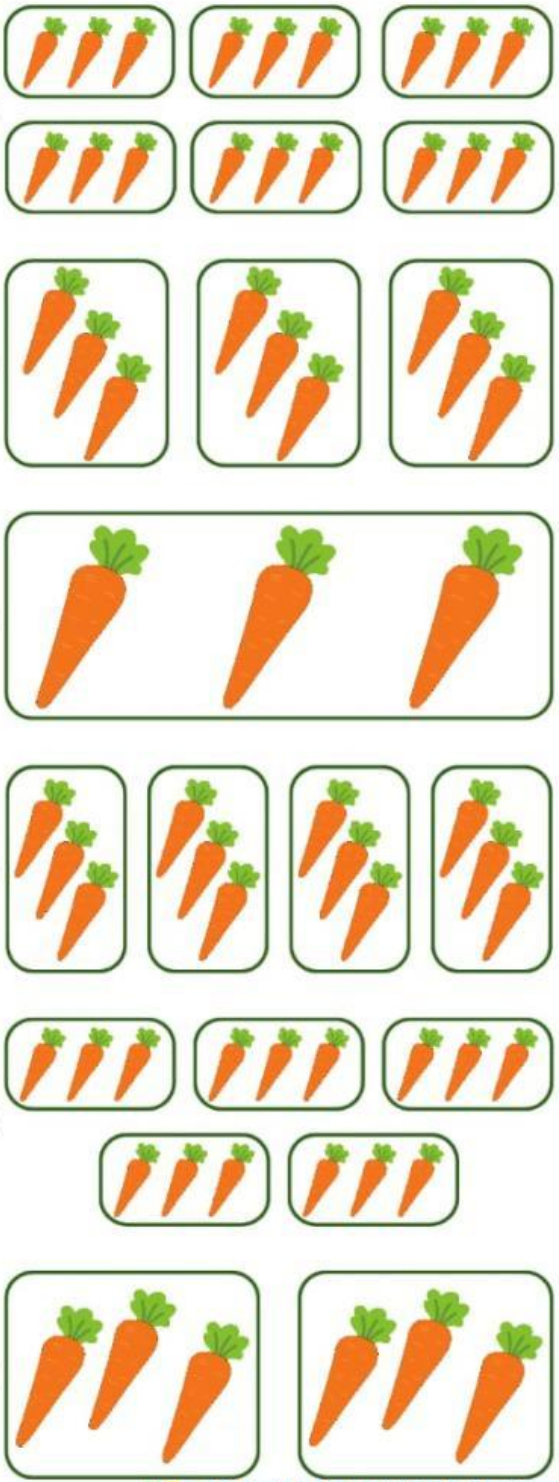

Tarik garis antara perkalian dengan kelompok wortel yang sesuai.

3 x 2 •

3 x 6 •

3 x 5 •

3 x 4 •

3 x 1 •

3 x 3 •

LIVEWORKSHEETS