Capacity

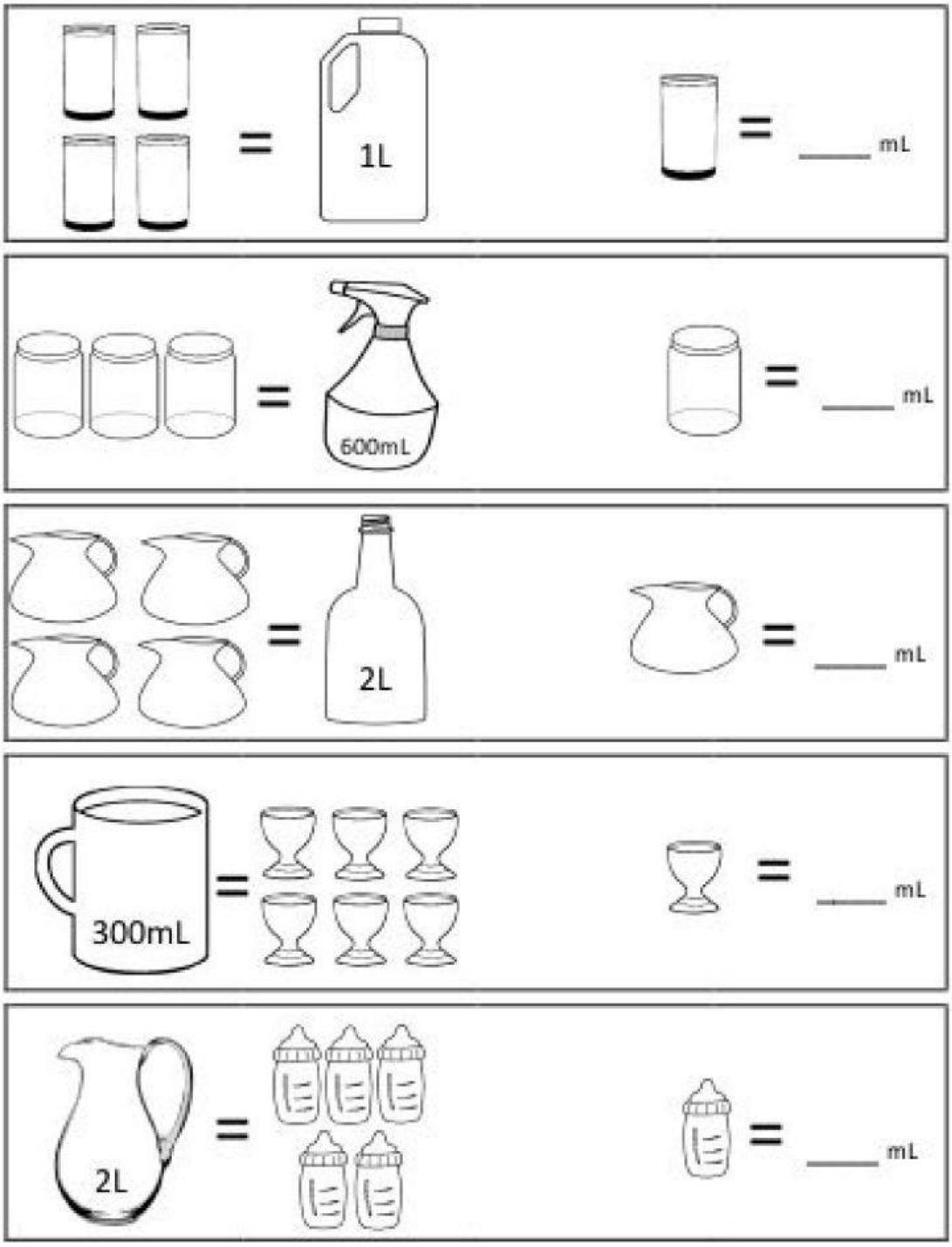

Work out the capacity of the containers.

EASYTEACHING.NET

LIVEWORKSHEETS