BUNDLE ADDITION

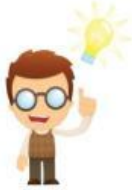

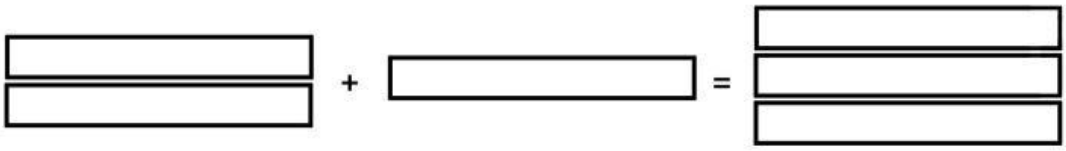

Example : What is 20 + 10 = _____?

2 bundles + 1 bundle = 3 bundles

Since , 1 bundle = 10
Therefore , 3 bundles = 30

Solve the following questions using the number bond appropach:

a) 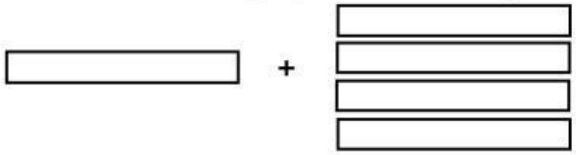 = _____

b) 20 + 70 = _____

c) 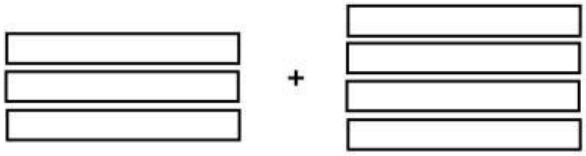 = _____

d) _____ + 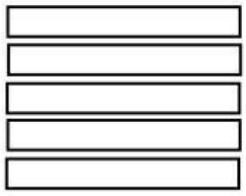 = 80

LIVEWORKSHEETS