LKPD

Matematika

Tema:

Pecahan

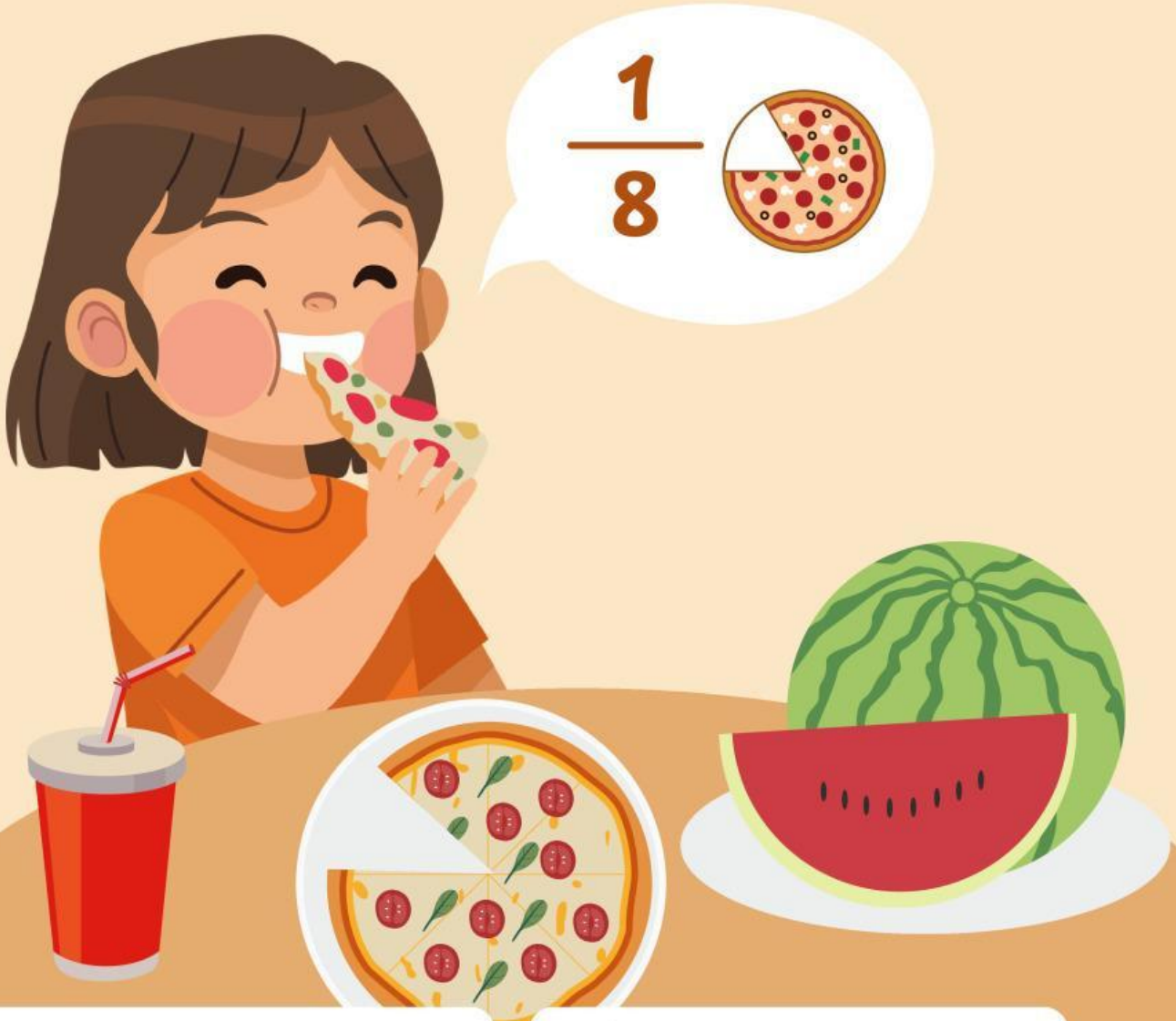

Nama:

Kelas:

LIVEWORKSHEETS

Potongan Pizza

Tulislah pecahan yang sesuai dengan sisa potongan pizza. di bawah ini.

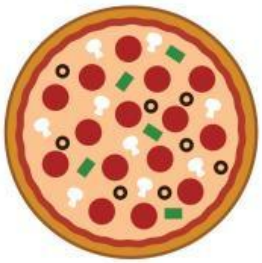

$$\frac{1}{1}$$

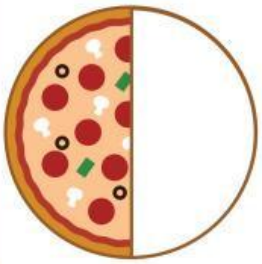

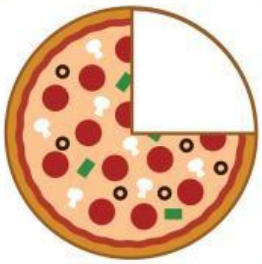

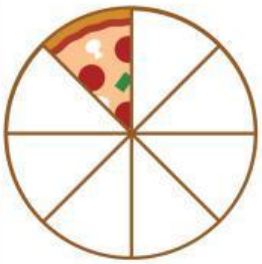

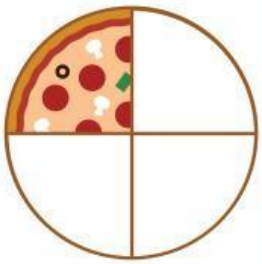

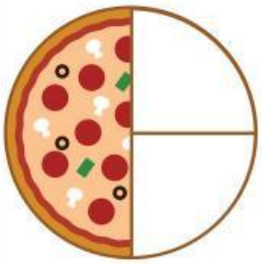

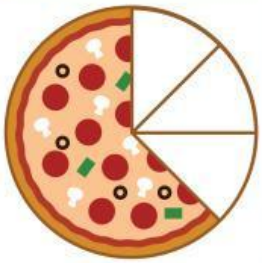

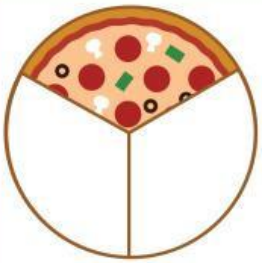

LIVEWORKSHEETS

Mewarnai

Warnai gambar sesuai dengan pecahan di bawah ini.

$\frac{3}{10}$ Semangka

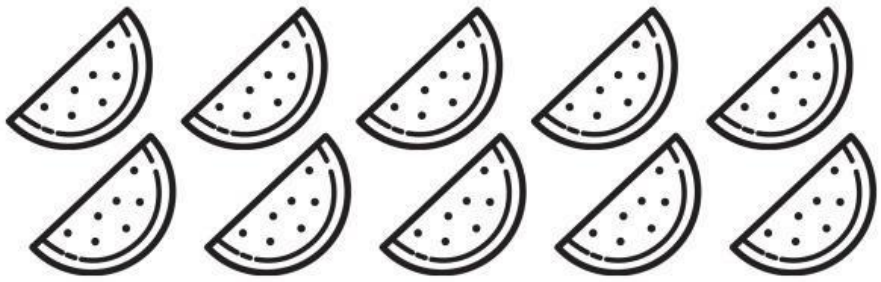

$\frac{4}{8}$ Pizza

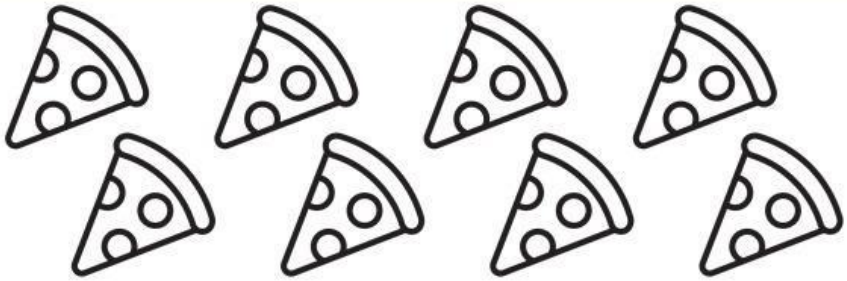

$\frac{2}{5}$ Kue

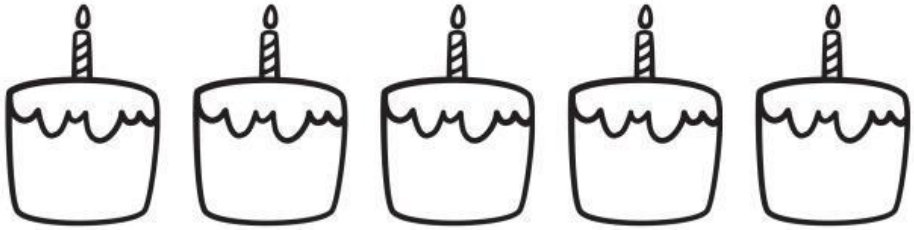

$\frac{8}{12}$ Donat

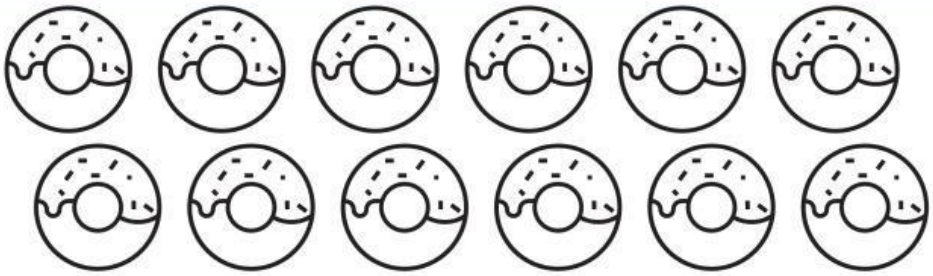

LIVEWORKSHEETS

Pecahan Buah Semangka

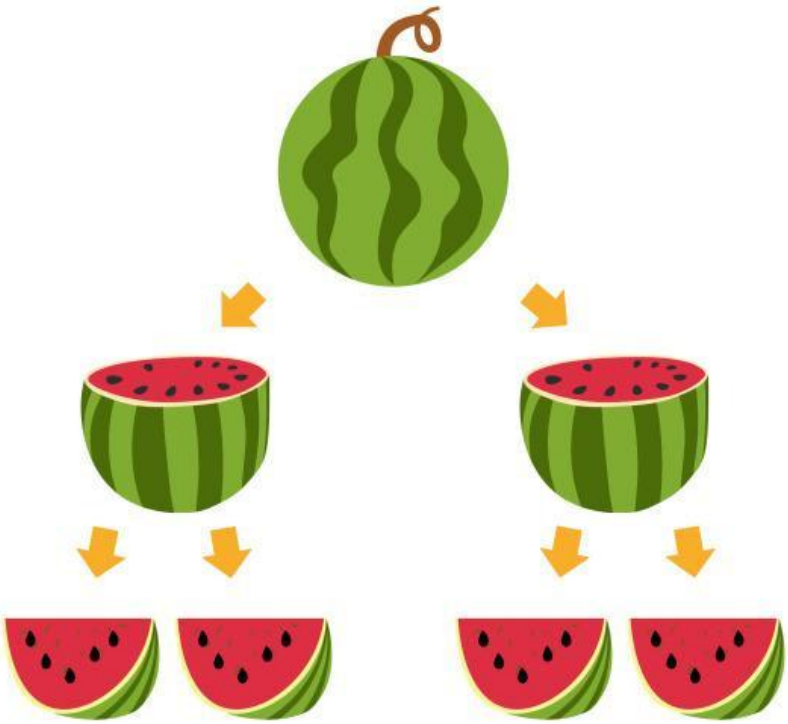

Perhatikan gambar, kemudian isilah tabel di bawah ini.

Gambar	Pecahan	Cara Membaca
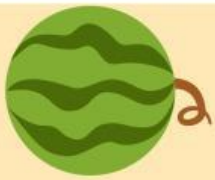		
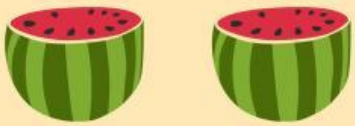		
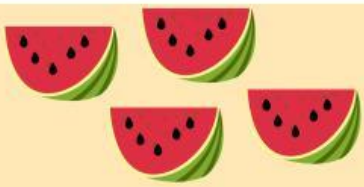		

LIVEWORKSHEETS

LIVEWORKSHEETS