Name _____ Subtracting Ten and Subtracting One

Use the pictures to cross out tens or ones to act out each problem.

94 -

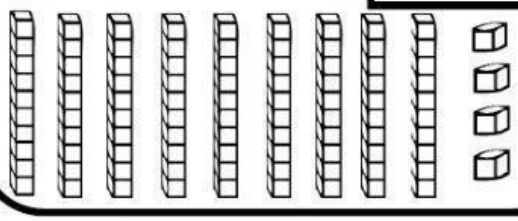

10 = ☐

45 - 1 = ☐

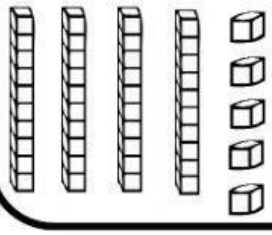

63 - 1 = ☐

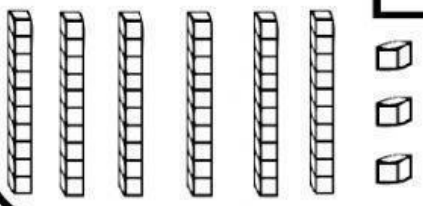

59 -

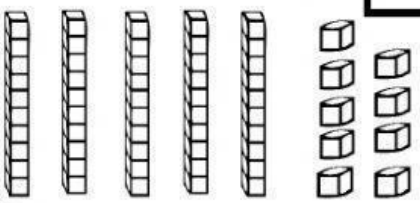

10 = ☐

88 -

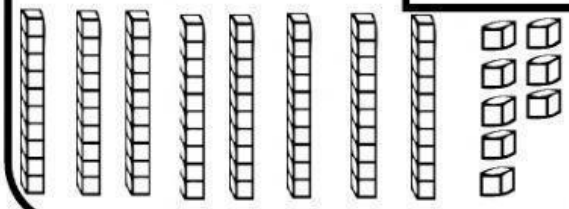

10 = ☐

17 - 1 = ☐

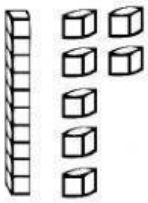

24 -

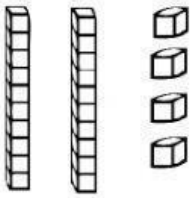

10 = ☐

72 - 1 = ☐

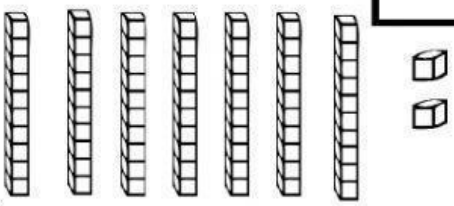

www.firstgradeshenanigans.blogspot.com
LIVEWORKSHEETS