Nama : _____

Kelas : _____

MATEMATIKA
BAB 1 BILANGAN SAMPAI 10

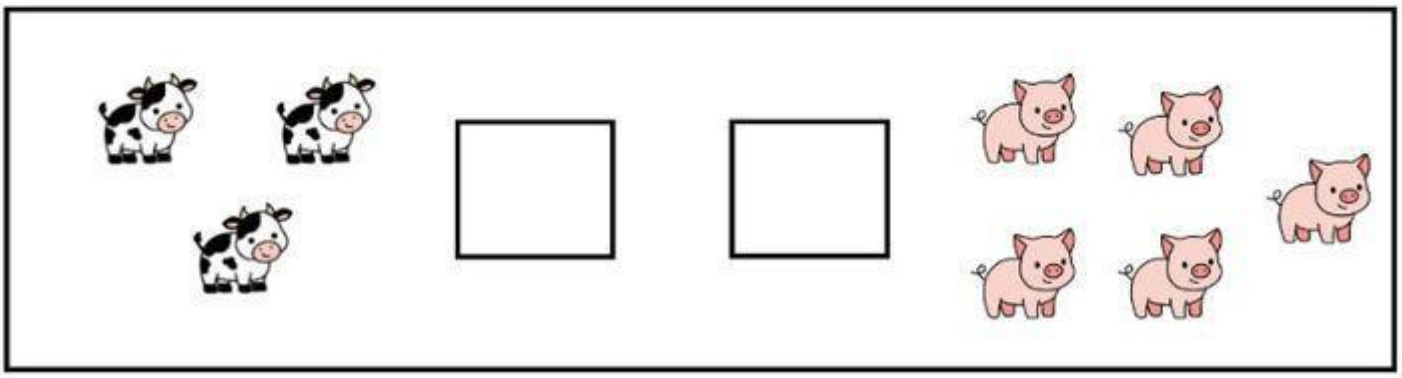

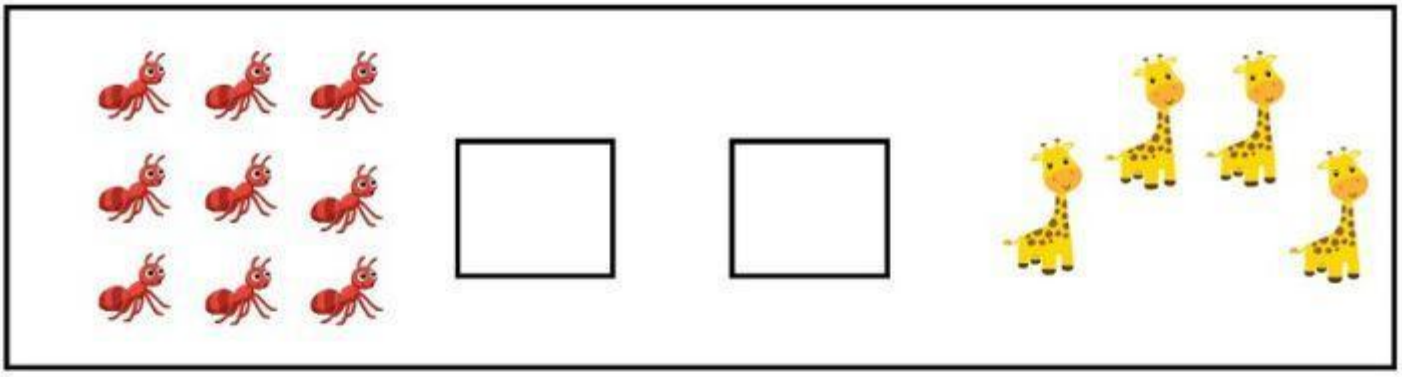

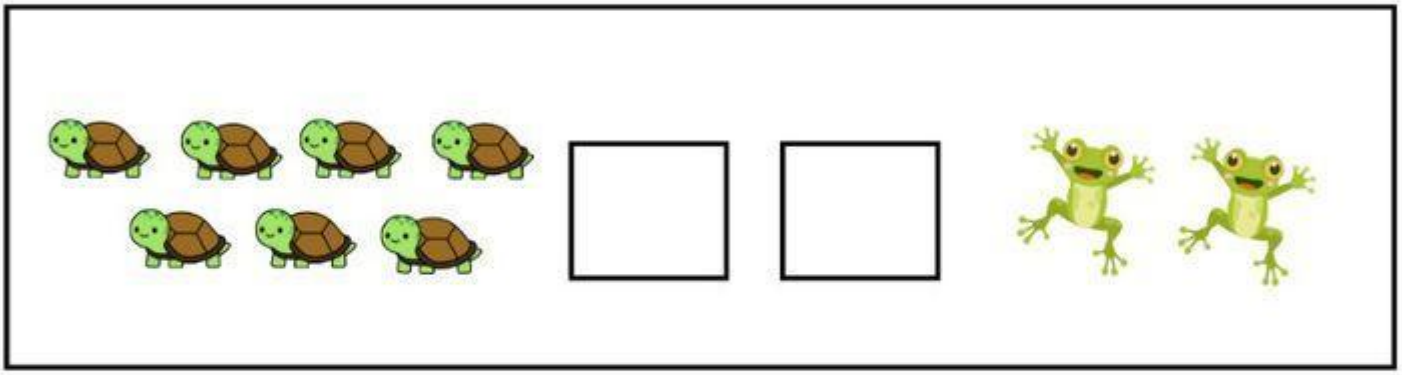

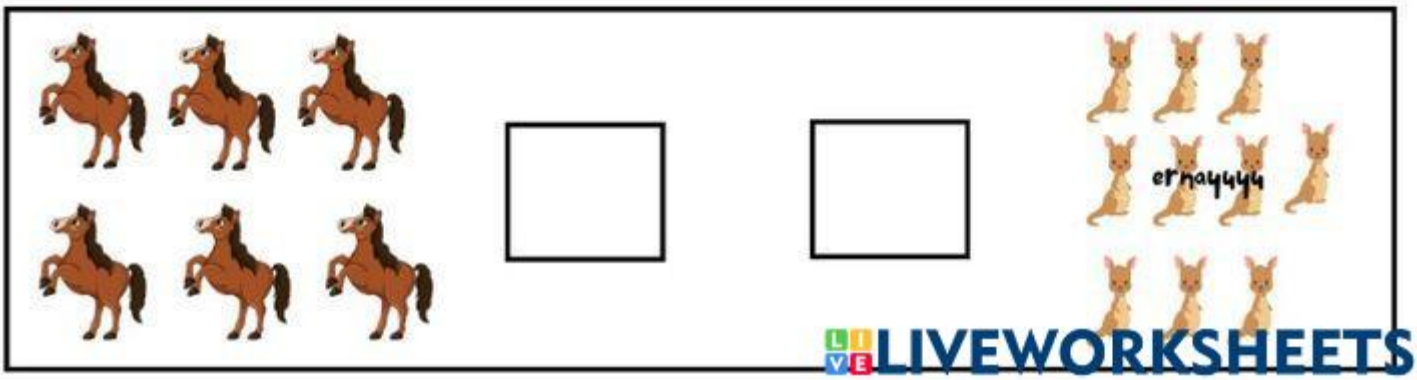

Ayo hitung lalu bandingkan mana yang lebih banyak. Jika kamu sudah menemukan mana yang lebih banyak, berilah tanda V pada kotak

LIVEWORKSHEETS