BTC FORMATION SCHOOL INC.
Grand Terrace Subdivision, Casili, Consolacion, Cebu

Fourth Quarter Exam in Mathematics
Kinder 1

Name:_____
Date:_____ P.S._____T.S._____

I.

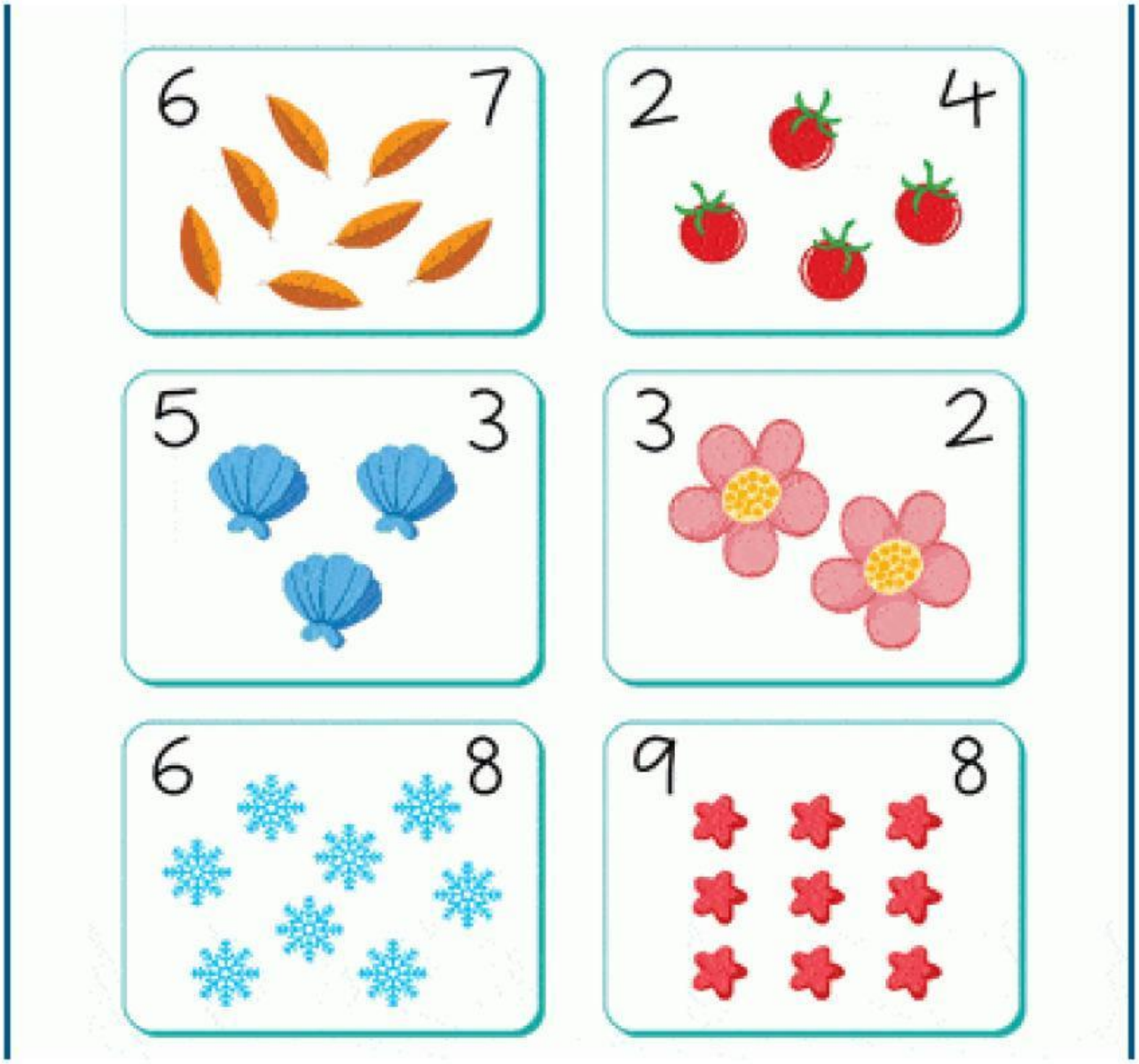

Directions: Count and click your answer.

LIVEWORKSHEETS

II. Direction: Match the picture to its number.

5

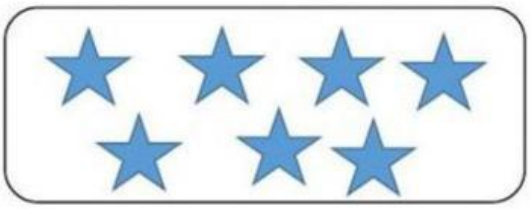

6

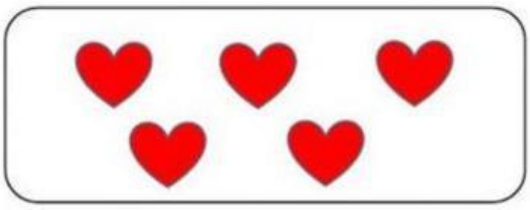

7

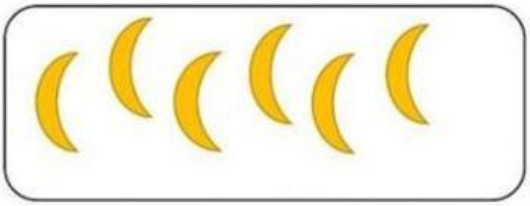

4

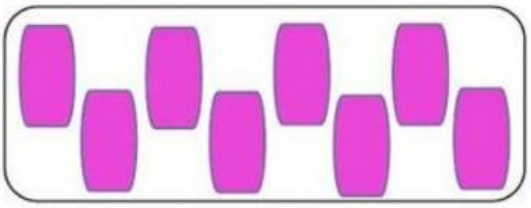

8

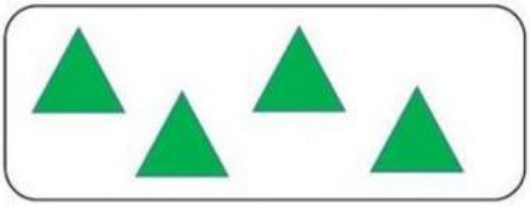

III.

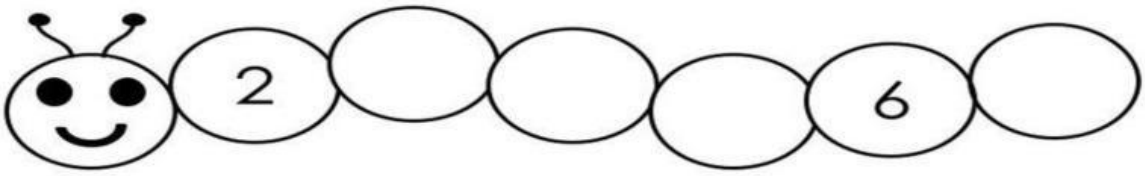

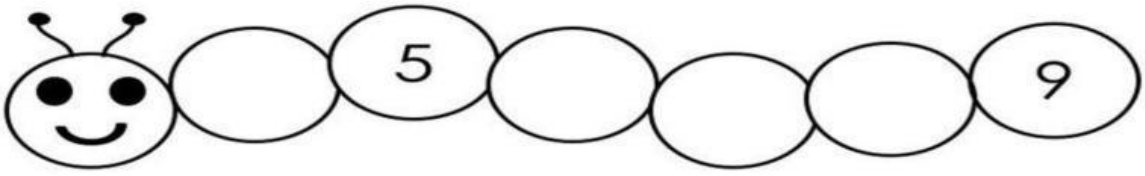

Directions: Fill in the missing numbers on the caterpillars.

LIVEWORKSHEETS