Practice and Problem Solving

Find the volume of the cylinder. Use 3.14 for π.

1

3.

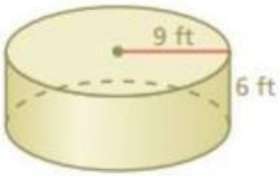

4.

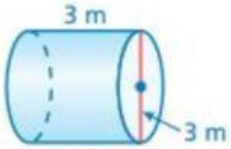

5.

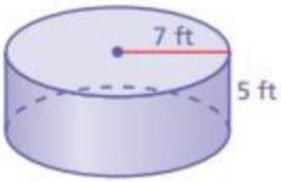

6.

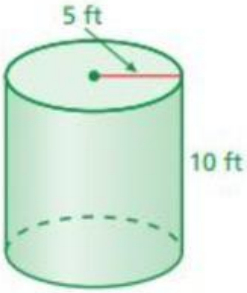

7.

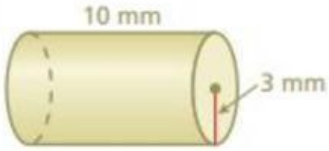

8.

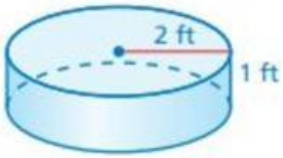

9.

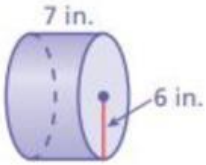

10.

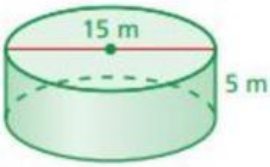

11.

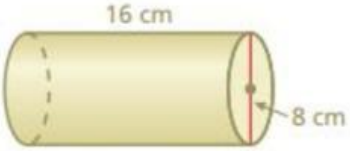

3.

4.

5.

6.

7.

8.

9.

10.

11.

LIVEWORKSHEETS

Find the surface area of the cylinder. Use 3.14 for π.

1.

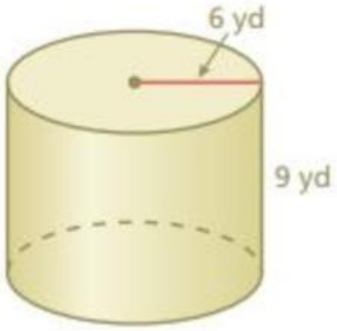

2.

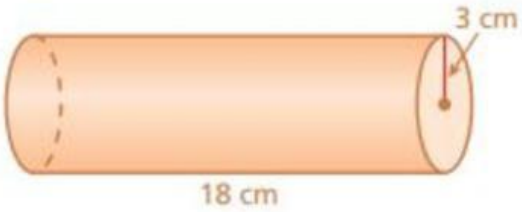

1.

2.

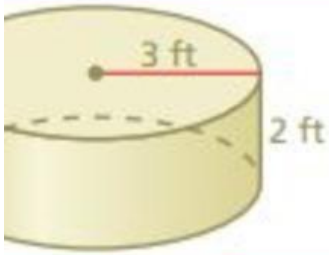

4.

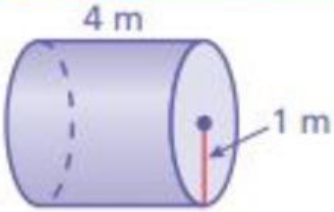

5.

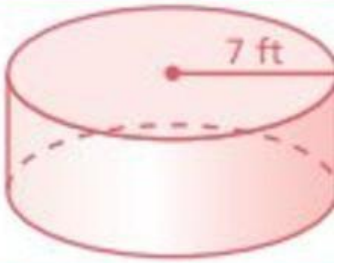

3.

4.

5.

LIVEWORKSHEETS