Name: _____

Fractions: A Half

For each set of objects below circle half of them then complete the sentence

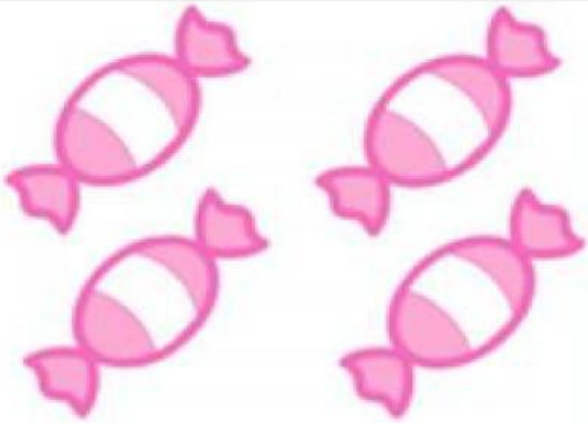

Half of 4 is _____

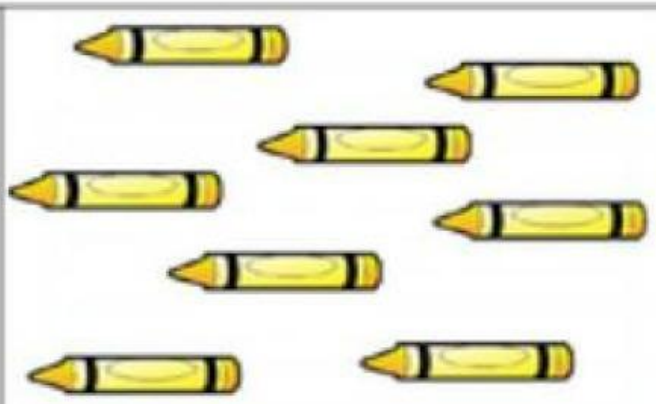

Half of 8 is _____

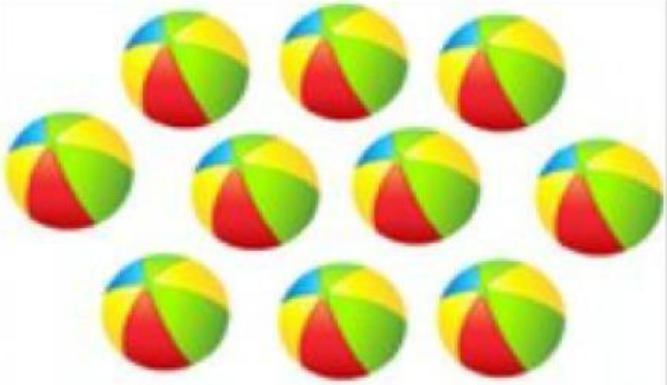

Half of 10 is _____

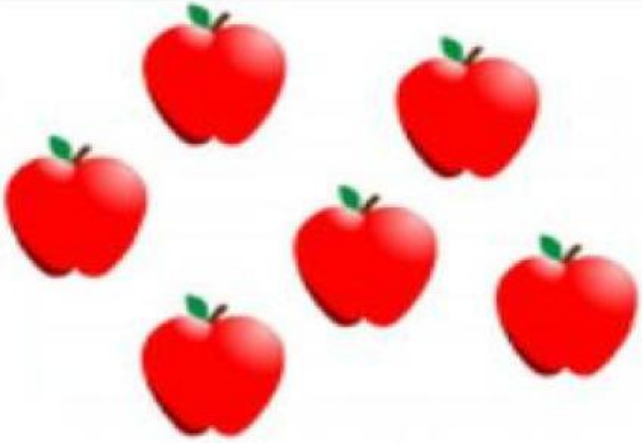

Half of 6 is _____

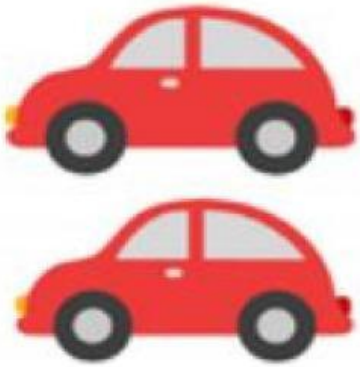

Half of 2 is _____

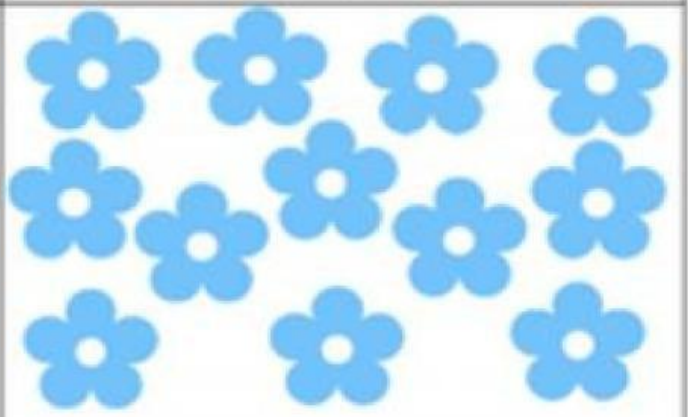

Half of 12 is _____

LIVEWORKSHEETS