Nama: _____ Kelas: _____

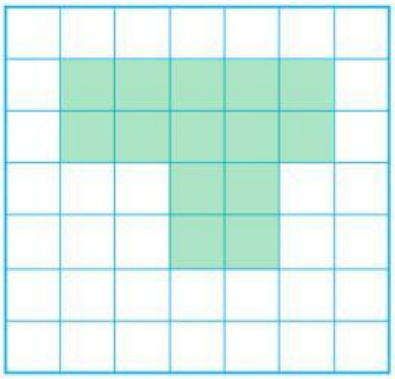

Tentukan keliling dan luas masing-masing bangun gabungan di bawah ini!

Keliling:_____

Luas:_____

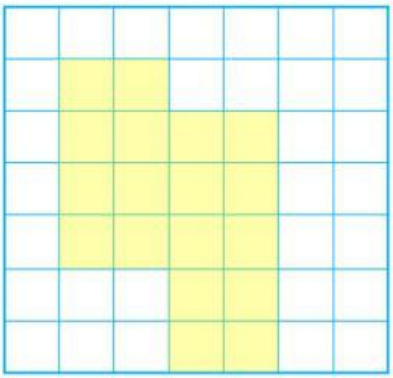

Keliling:_____

Luas:_____

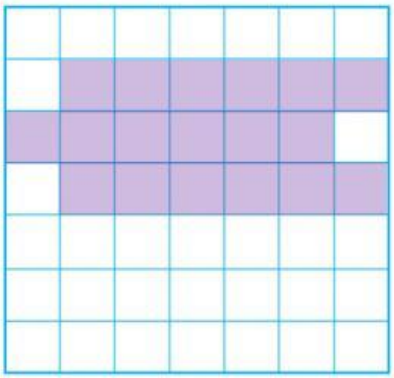

Keliling:_____

Luas:_____

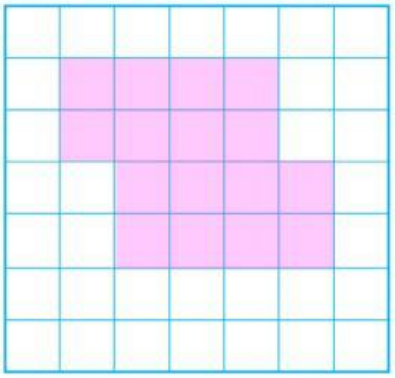

Keliling:_____

Luas:_____

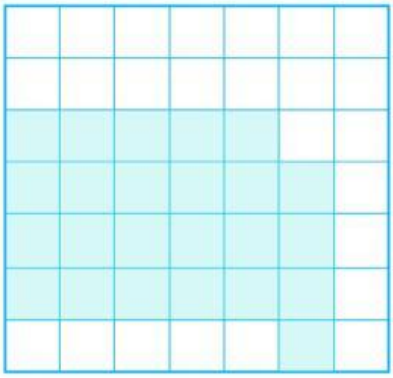

Keliling:_____

Luas:_____

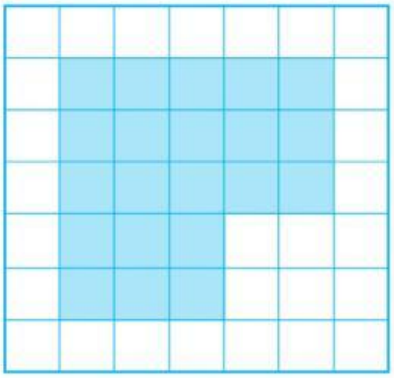

Keliling:_____

Luas:_____

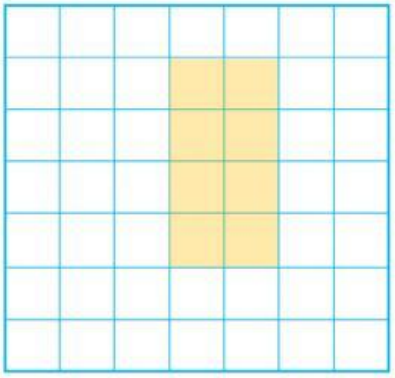

Keliling:_____

Luas:_____

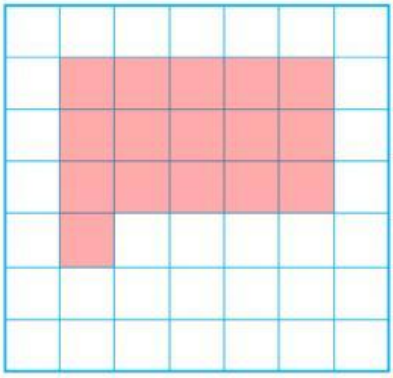

Keliling:_____

Luas:_____

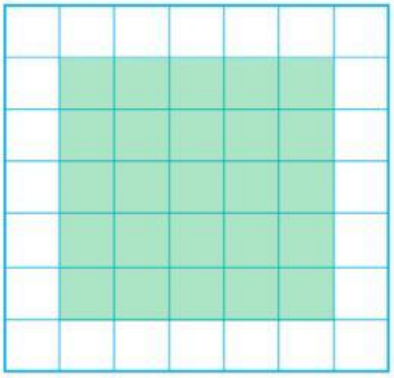

Keliling:_____

Luas:_____

LIVEWORKSHEETS