SO SÁNH VÀ SẮP XẾP PHẠM VI 10

Họ và tên: _____ Ngày: _____

Câu 1. Đếm ngược

3					2	
10			7		5	
		5		3		1
	8			5	4	

Câu 2. Thực hiện phép tính

7-4= 3

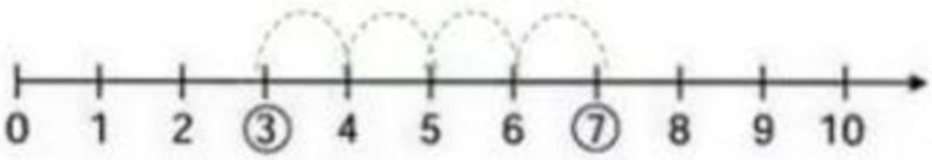

8 -1=

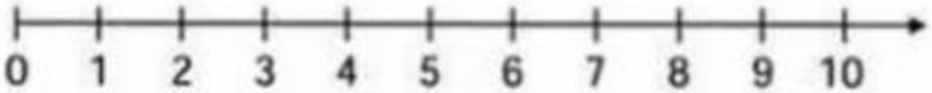

4- 2=

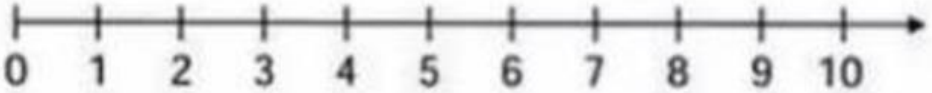

LIVEWORKSHEETS

Câu 3. Thực hiện phép tính

9 - 5 = 4

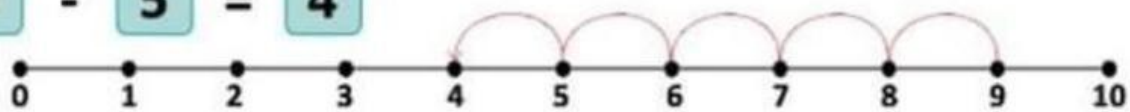

4 - 3 = ☐

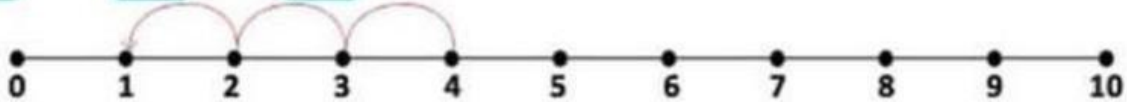

5 - 1 = ☐

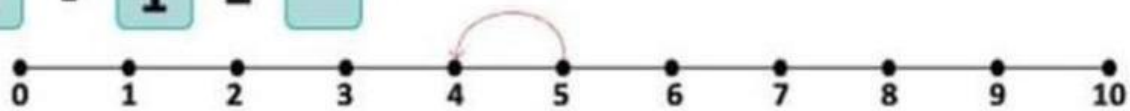

10 - 6 = ☐

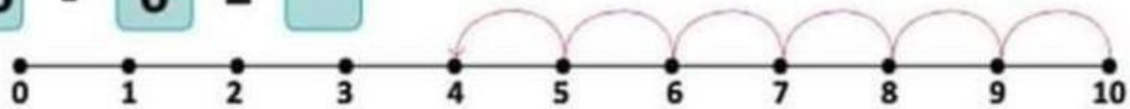

7 - 5 = ☐

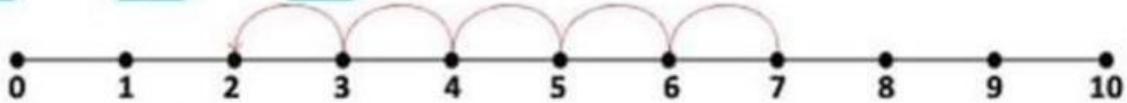

4 - 4 = ☐

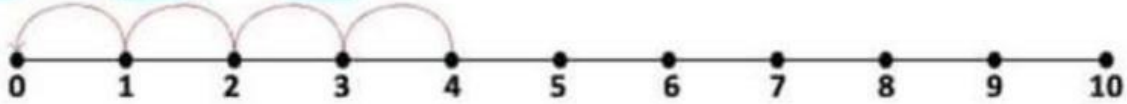

8 - 2 = ☐

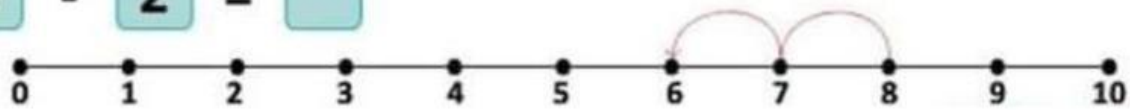

LIVEWORKSHEETS