3D Shapes

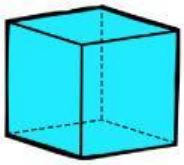

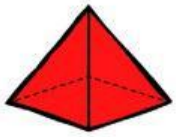

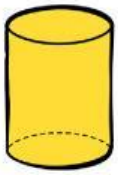

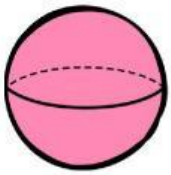

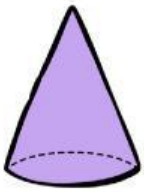

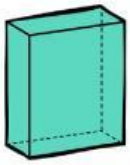

1 Match the shape to its name.

cuboid

cone

cube

cylinder

sphere

pyramid

2 a Circle the cuboids. Tick (✓) the cones.

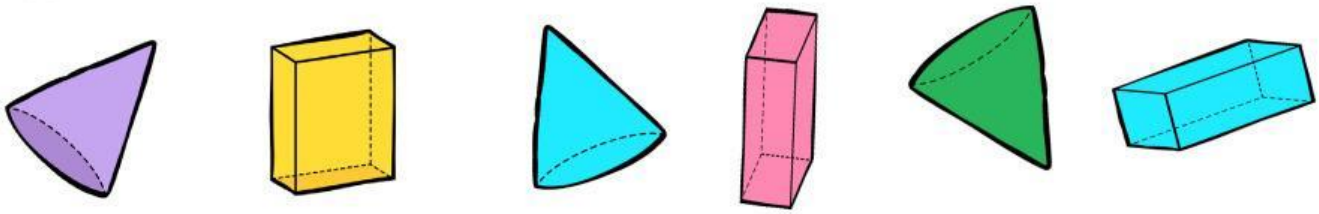

b Circle the spheres. Tick (✓) the cylinders.

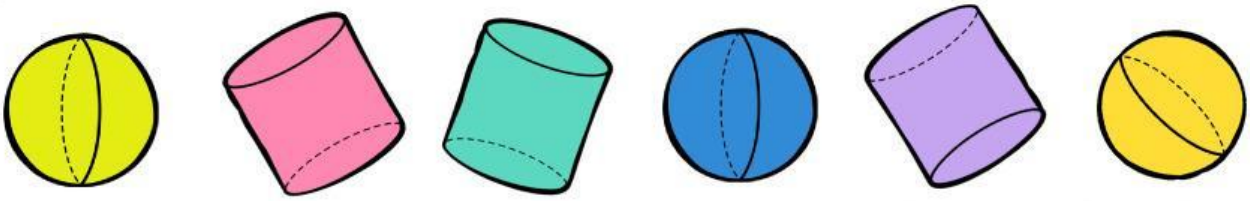

LIVEWORKSHEETS
© Primary Stars Education

3D Shapes

1 Identify the hidden shape.

a

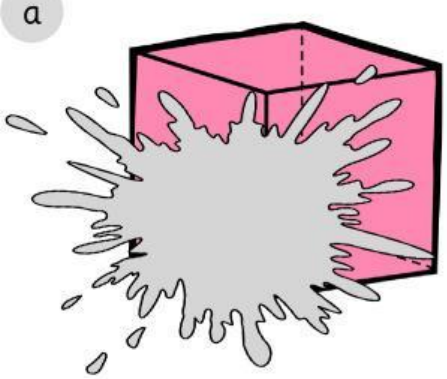

What shape is this?
Tick (✓) the correct shape.

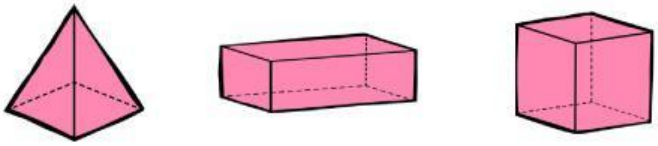

b

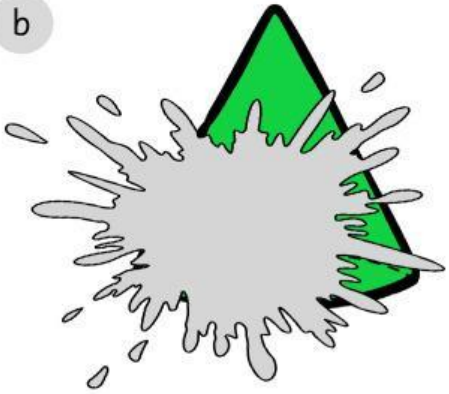

What shape is this?
Tick (✓) the correct shape.

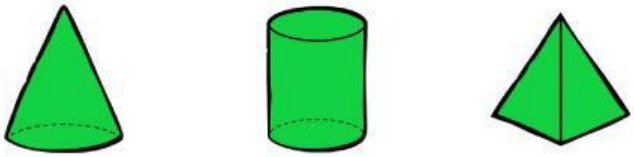

c

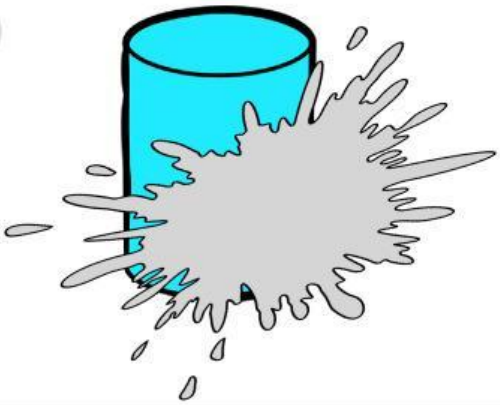

What shape is this?
Tick (✓) the correct shape.

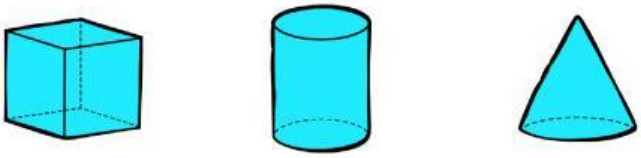

d

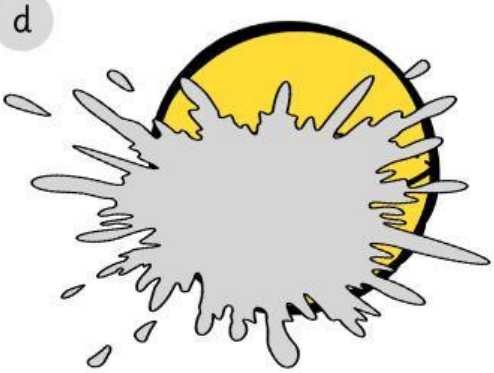

What shape is this?
Tick (✓) the correct shape.

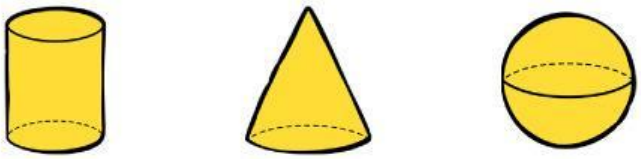

LIVEWORKSHEETS
© Primary Stars Education

3D Shapes

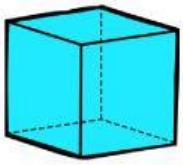

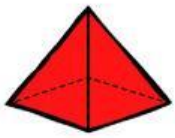

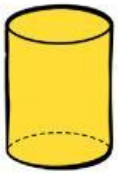

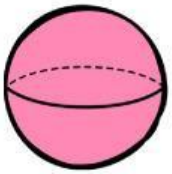

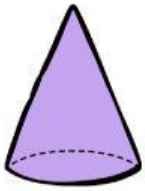

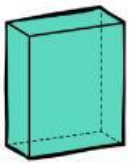

1 Match the shape to its name.

cuboid

cone

cube

cylinder

sphere

pyramid

2 a Circle the cones. Tick (✓) the pyramids.

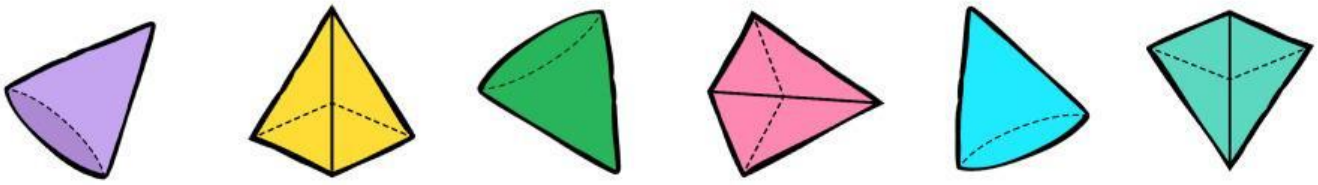

b Circle the cuboids. Tick (✓) the cubes.

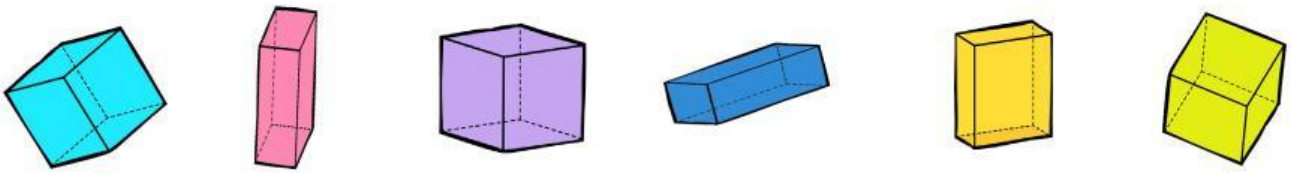

LIVEWORKSHEETS
© Primary Stars Education

3D Shapes

1 Identify the hidden shape and explain how you know.

a

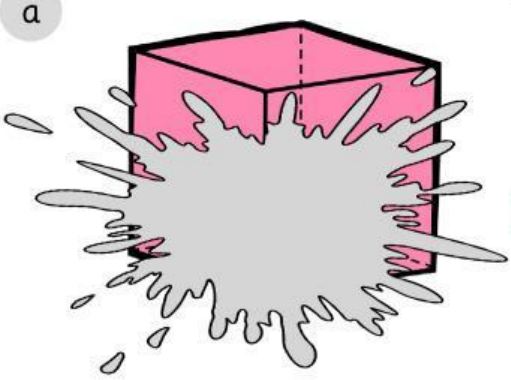

Tick (✓) the correct shape and explain how you know.

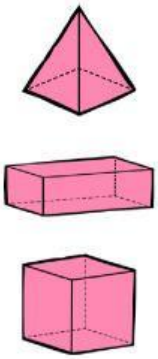

b

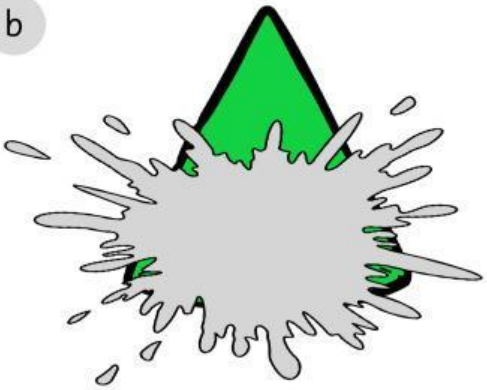

Tick (✓) the correct shape and explain how you know.

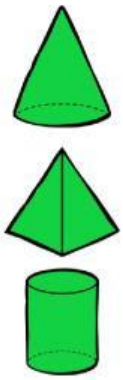

c

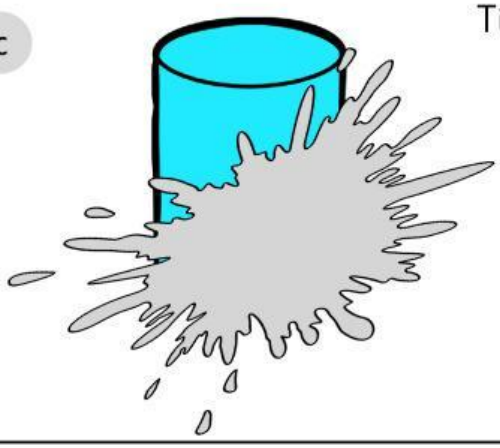

Tick (✓) the correct shape and explain how you know.

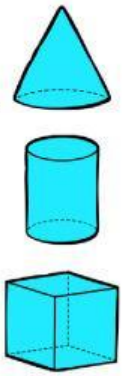

d

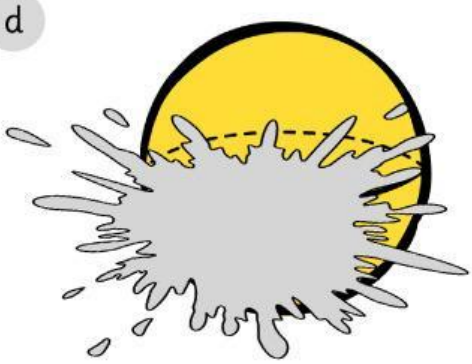

Tick (✓) the correct shape and explain how you know.

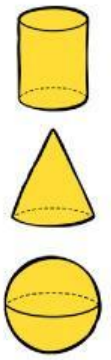

LIVEWORKSHEETS
© Primary Stars Education

3D Shapes

1 Name the 3D shape.

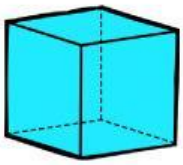

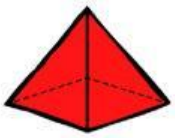

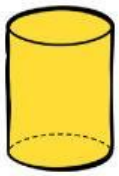

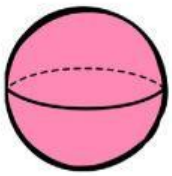

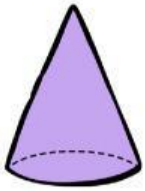

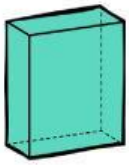

2 Colour the cuboids blue, cubes green, pyramids red and cones yellow.

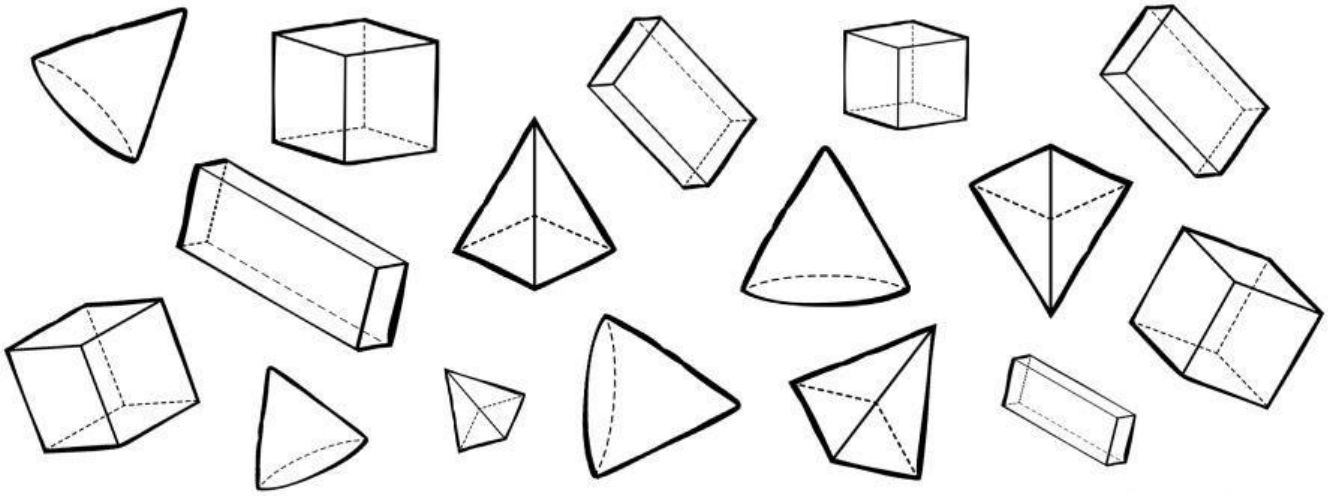

LIVEWORKSHEETS
© Primary Stars Education

3D Shapes

1 Identify the hidden shape and explain how you know.

a

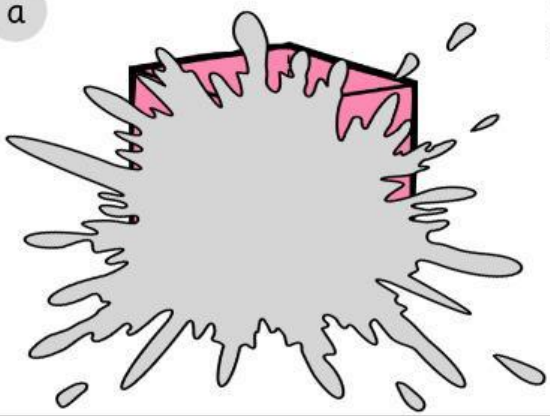

What shape could it be?
Explain how you know.

_____

_____

_____

b

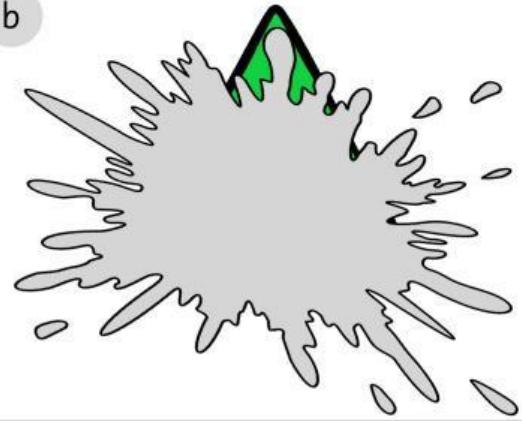

What shape could it be?
Explain how you know.

_____

_____

_____

c

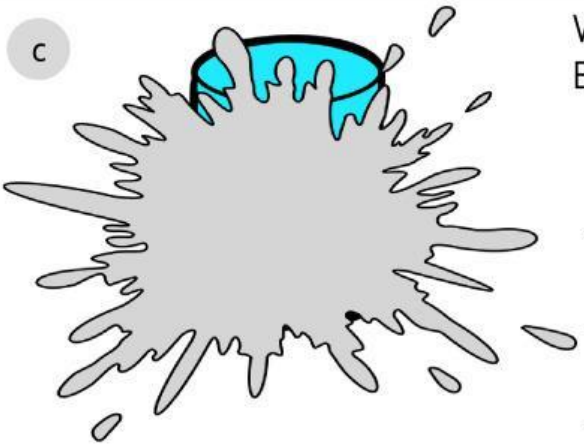

What shape could it be?
Explain how you know.

_____

_____

_____

d

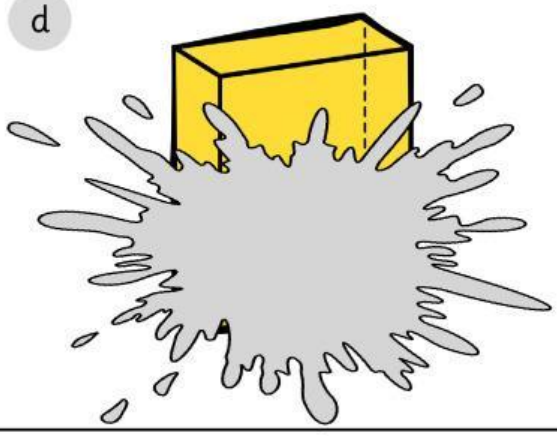

What shape could it be?
Explain how you know.

_____

_____

_____

LIVEWORKSHEETS
© Primary Stars Education

Answers

To avoid wasting paper & ink,
please do not print this page.

LIVEWORKSHEETS
© Primary Stars Education

3D Shapes

1 Match the shape to its name.

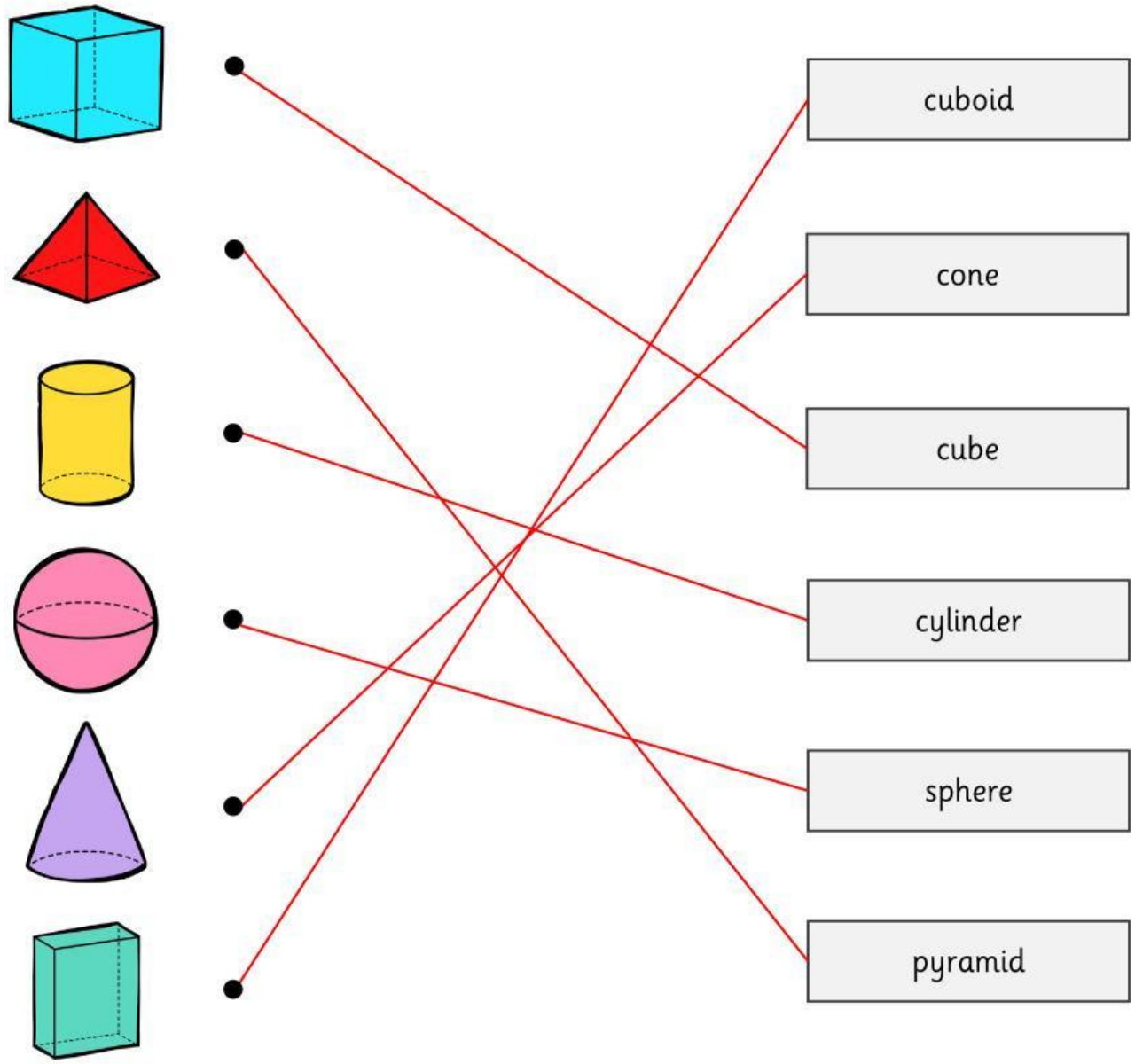

2 a Circle the cuboids. Tick (✓) the cones.

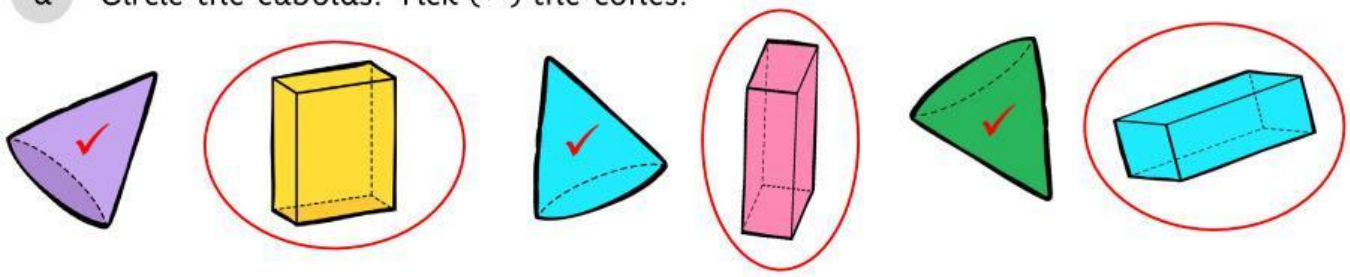

b Circle the spheres. Tick (✓) the cylinders.

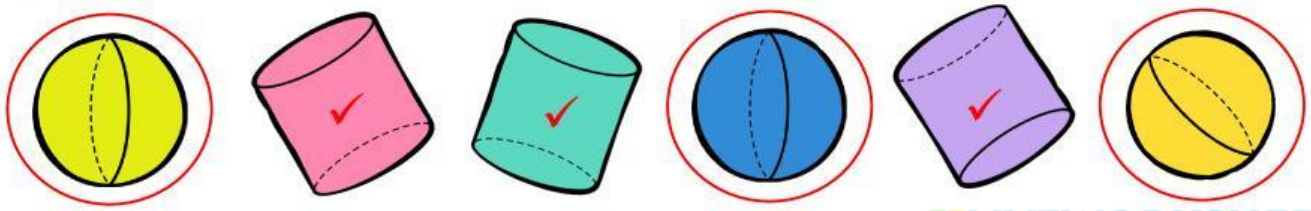

LIVEWORKSHEETS
© Primary Stars Education

3D Shapes

1 Identify the hidden shape.

a

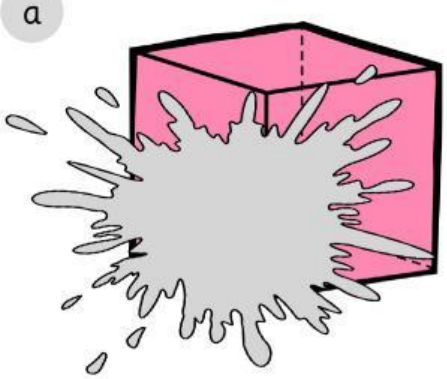

What shape is this?
Tick (✓) the correct shape.

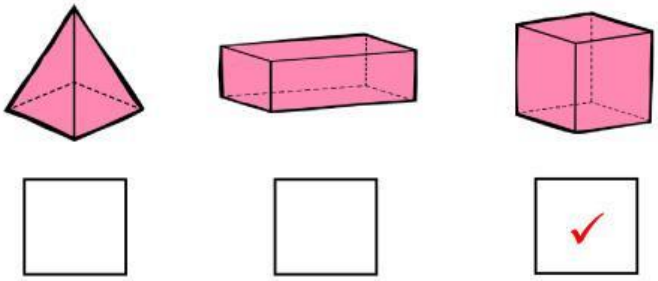

b

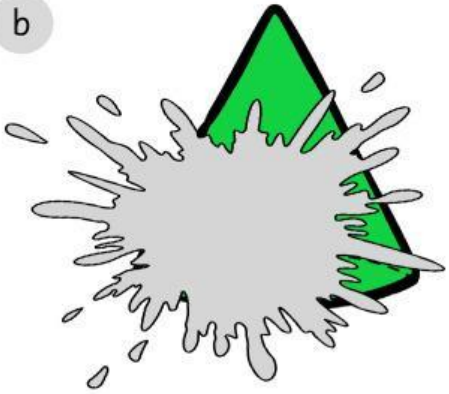

What shape is this?
Tick (✓) the correct shape.

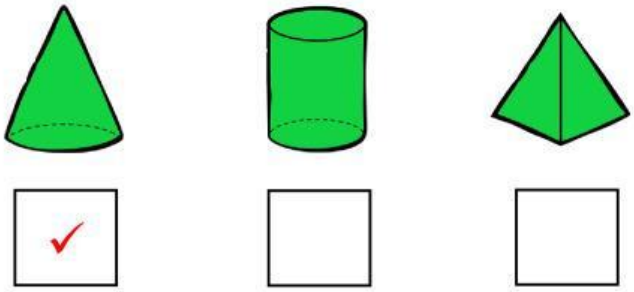

c

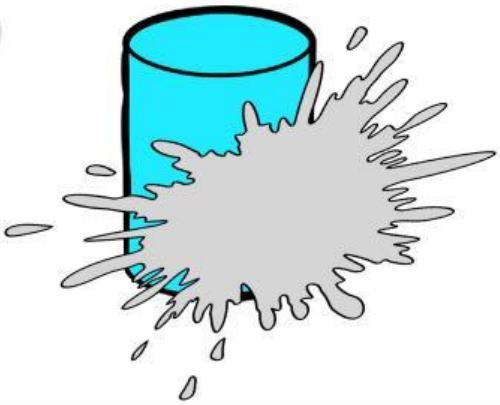

What shape is this?
Tick (✓) the correct shape.

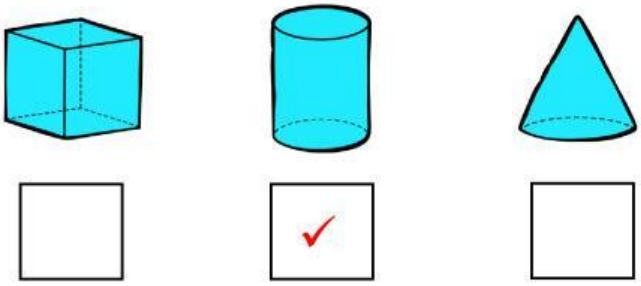

d

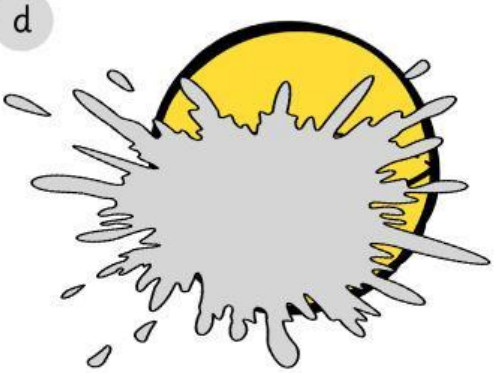

What shape is this?
Tick (✓) the correct shape.

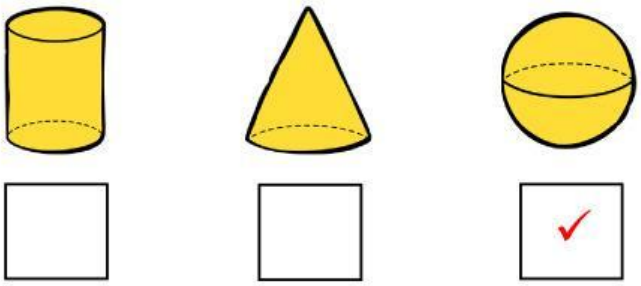

LIVEWORKSHEETS
© Primary Stars Education

3D Shapes

1 Match the shape to its name.

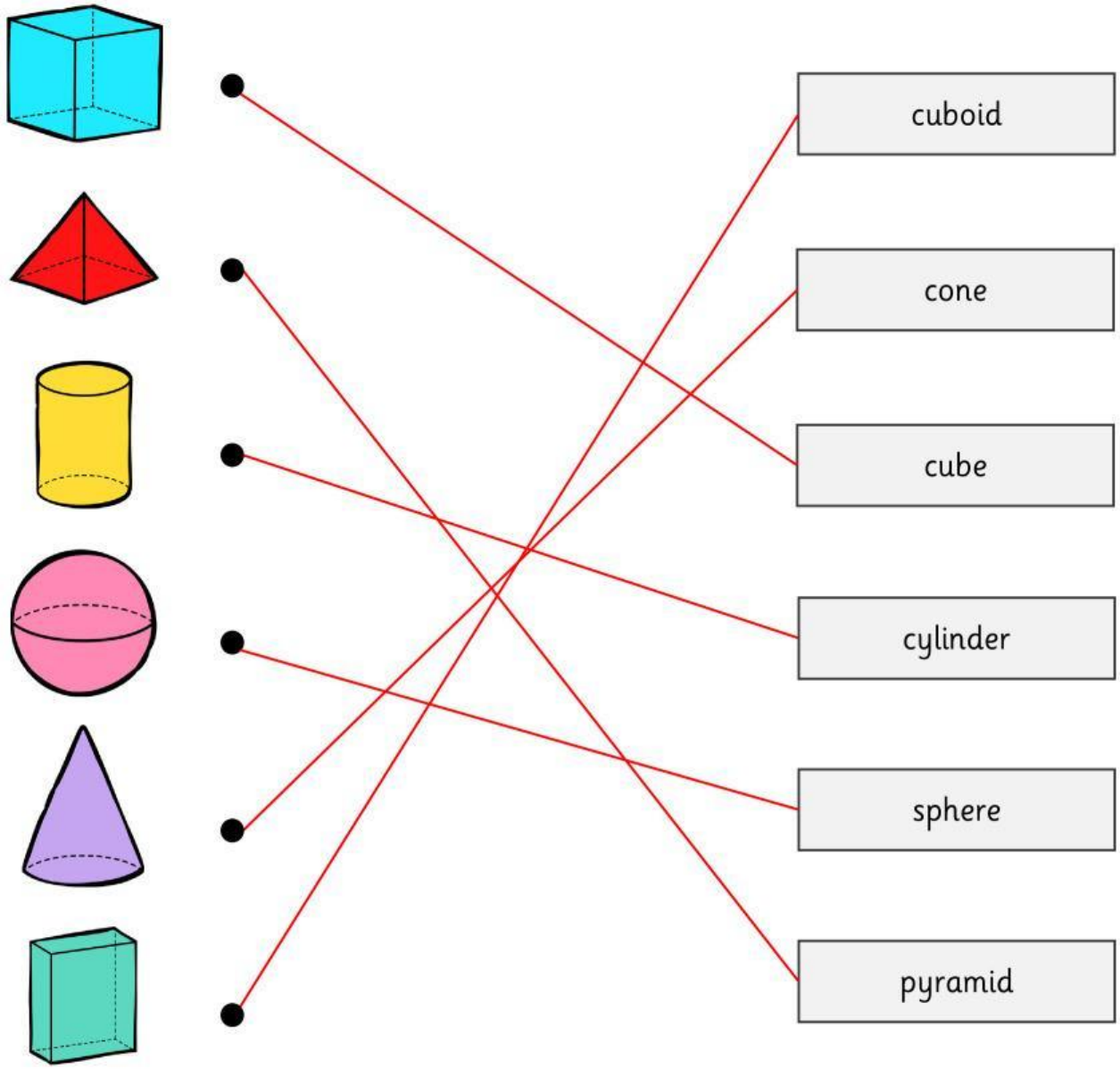

2 a Circle the cones. Tick (✓) the pyramids.

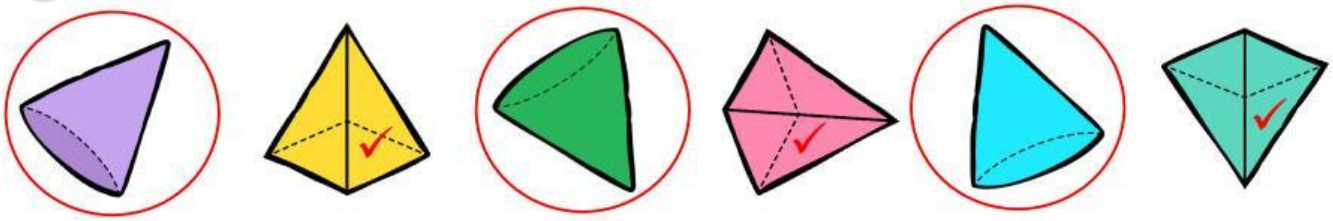

b Circle the cuboids. Tick (✓) the cubes.

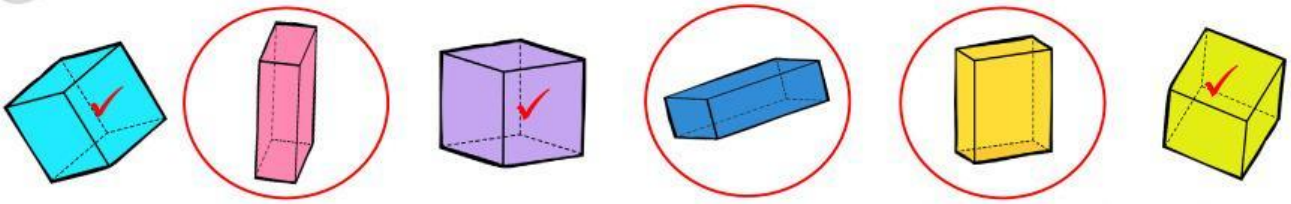

LIVEWORKSHEETS
© Primary Stars Education

3D Shapes

1 Identify the hidden shape and explain how you know.

a

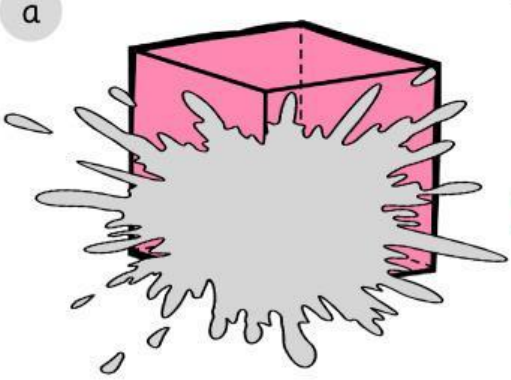

Tick (✓) the correct shape and explain how you know.

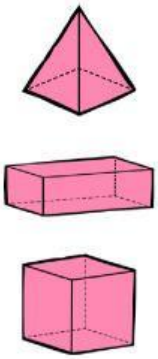

☐

☐

☑

Each face is a square and sides are the same length.

b

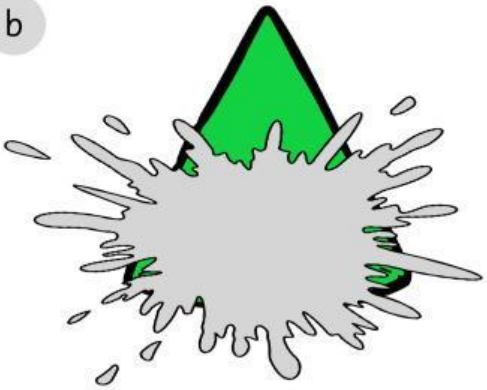

Tick (✓) the correct shape and explain how you know.

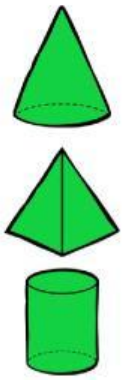

☑

☐

☐

It has a point and a curved face.

c

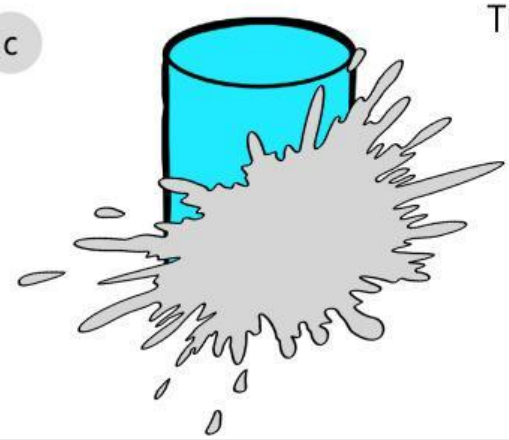

Tick (✓) the correct shape and explain how you know.

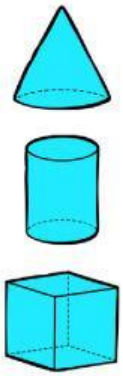

☐

☑

☐

It has straight lines and a curved face.

d

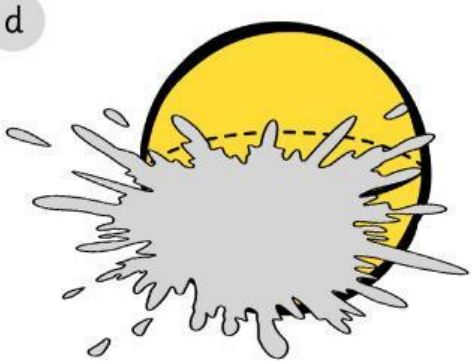

Tick (✓) the correct shape and explain how you know.

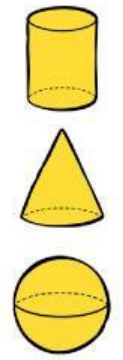

☐

☐

☑

It has no straight lines and only has one curved face.

LIVEWORKSHEETS
© Primary Stars Education

3D Shapes

1 Name the 3D shape.

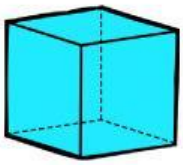

cube

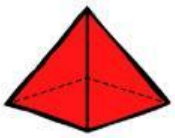

pyramid

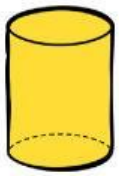

cylinder

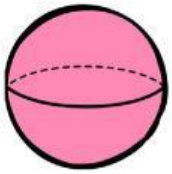

sphere

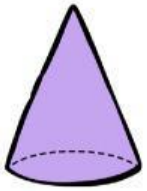

cone

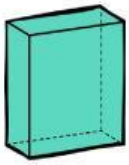

cuboid

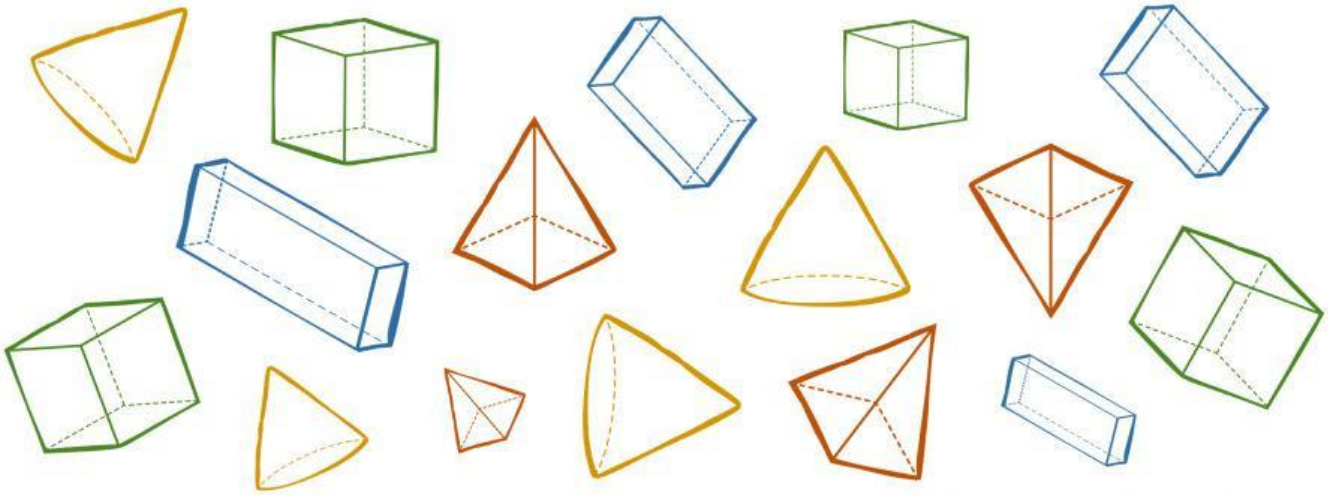

2 Colour the cuboids blue, cubes green, pyramids red and cones yellow.

LIVEWORKSHEETS
© Primary Stars Education

3D Shapes

1 Identify the hidden shape and explain how you know.

a

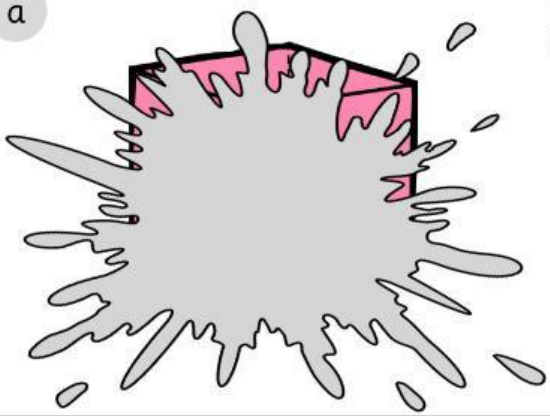

What shape could it be?
Explain how you know.

Cube or cuboid. Two straight sides and faces could either be just square or a combination of squares and rectangles.

b

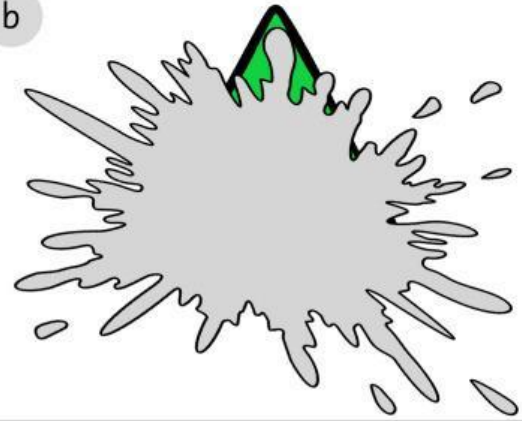

What shape could it be?
Explain how you know.

Cone or pyramid.

There is a point. The surface could either be circle or square.

c

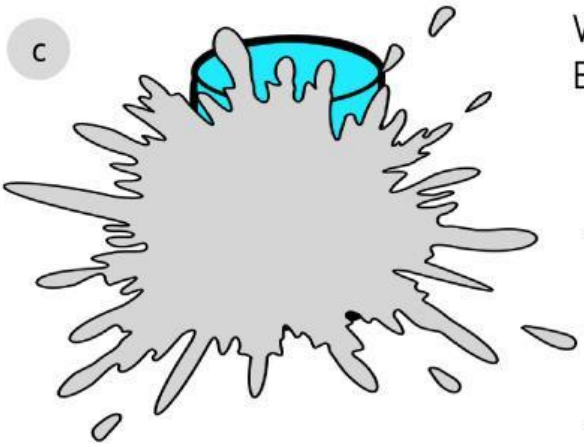

What shape could it be?
Explain how you know.

Cylinder or cone.

There is a curved face. The other side could either have a curved face or go to a point.

d

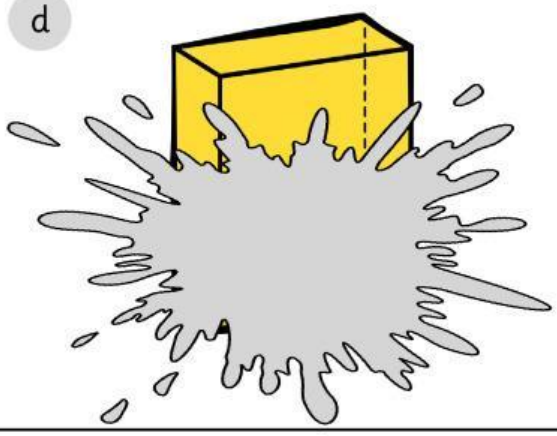

What shape could it be?
Explain how you know.

Cuboid.

Three rectangular faces can be seen.

LIVEWORKSHEETS
© Primary Stars Education