WHICH IS GREATER?

Name: _____

Count the items in each row. Fill in the number. Check the box for the number that is greater.

	How many?	Which is greater?
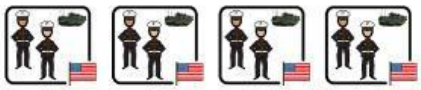	_____	☐
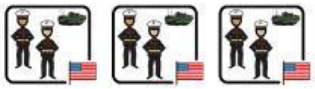	_____	☐
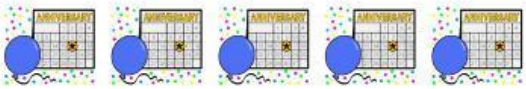	_____	☐
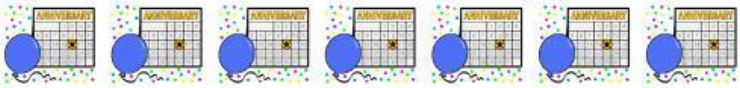	_____	☐
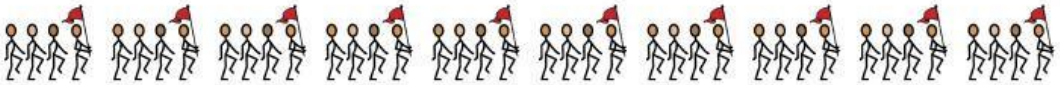	_____	☐
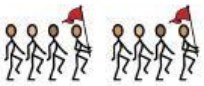	_____	☐
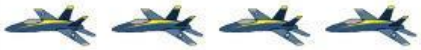	_____	☐
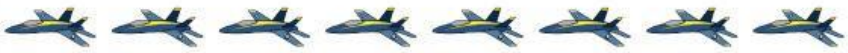	_____	☐

Copyright © 2025-2026 n2y, LLC.
All rights reserved. News2you ®

LIVEWORKSHEETS