unidad educativa kennedy

2025 - 2026

FORMATIVA EN CASA DE MATEMÁTICA

DOCENTES: Lic. Tania Cajamarca - Lic. Paola Calle - Psicol. Ámbar Lascano	**GRADO:** Segundos A - B - C
TRIMESTRE: Primero	**FECHA:** 08 de octubre de 2025.
ESTUDIANTE:	**CALIFICACIÓN:**

1. Encuentre el número escondido en las siguientes operaciones:

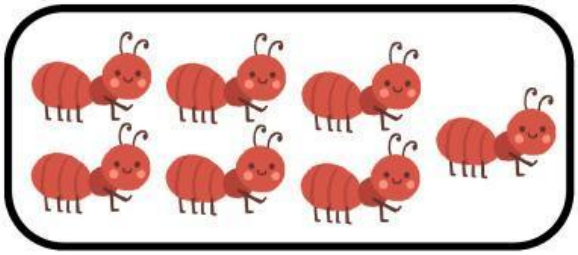

7 - ◯ = 4

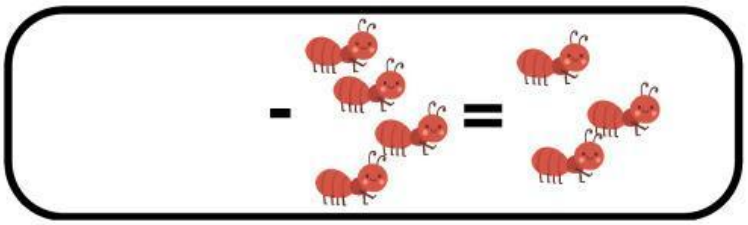

◯ - 4 = 3

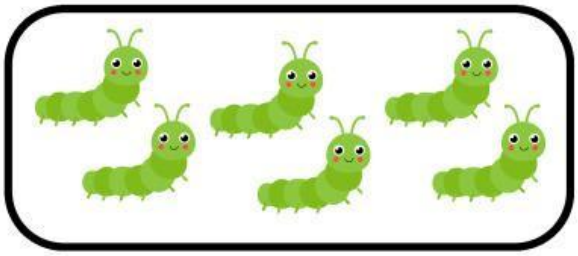

6 - ◯ = 2

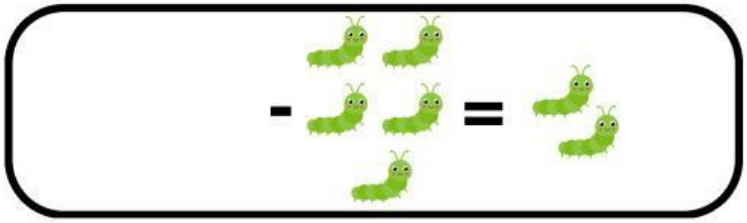

◯ - 5 = 2

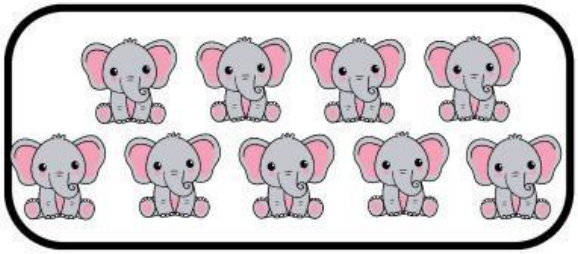

9 - ◯ = 6

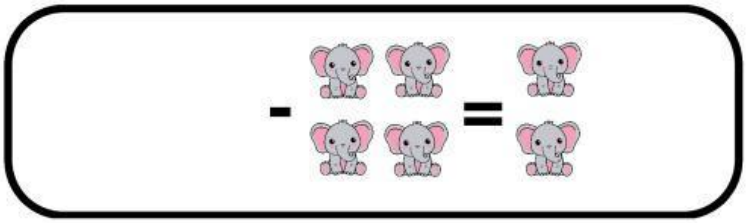

◯ - 4 = 2

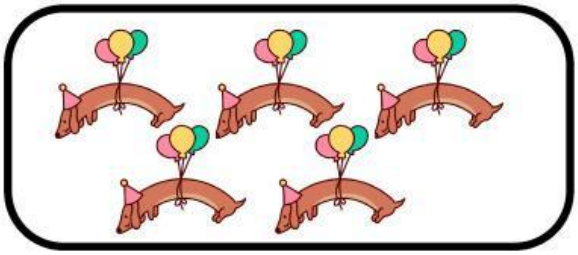

5 - ◯ = 2

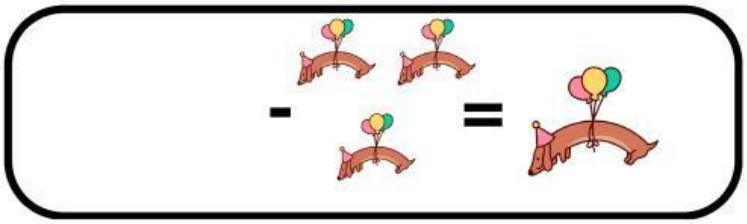

◯ - 3 = 1

AUTOEVALUACIÓN ¿Cómo lo hice?	Excelente	Aceptable	Debo mejorar

LIVEWORKSHEETS