Unit 9: Transports

1. How many 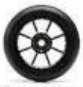 does each transport have?
Listen and choose a correct answer.

	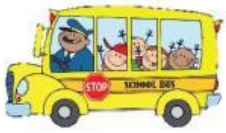	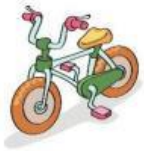
	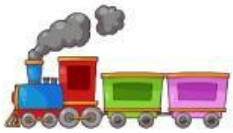	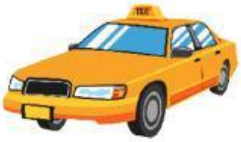
	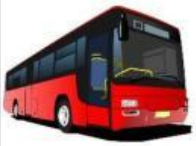	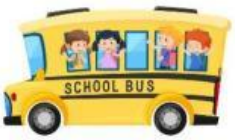
	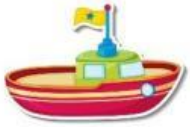	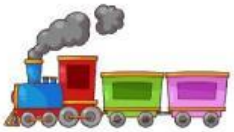
	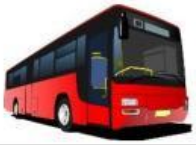	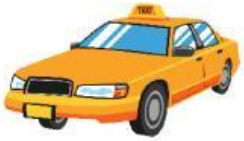
	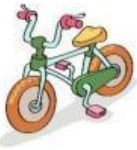	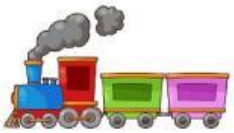
	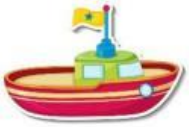	

LIVEWORKSHEETS

2. Match and say.

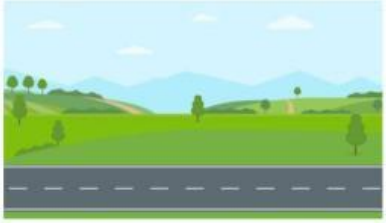	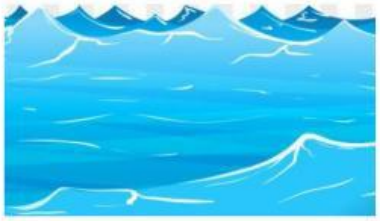	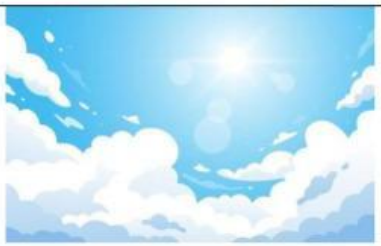

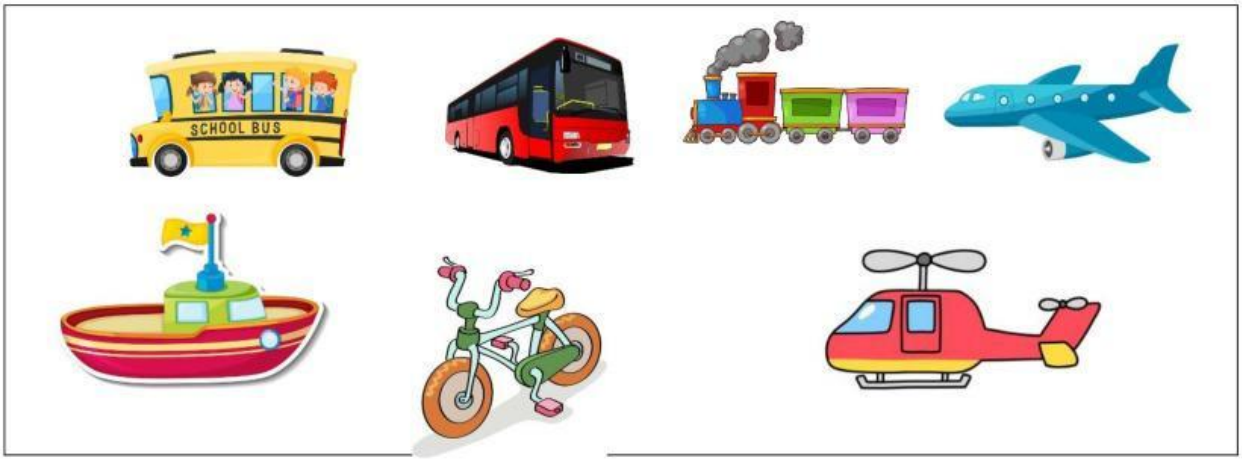

LIVEWORKSHEETS