Name: _____ Class: _____

Count and Match

Circle the correct number of images

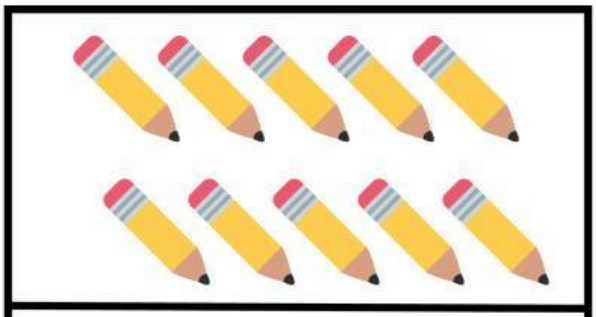

4 7 10

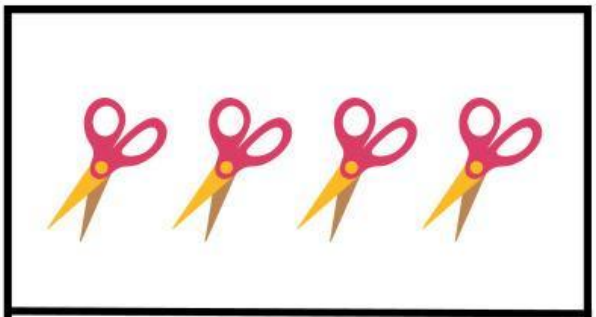

4 6 8

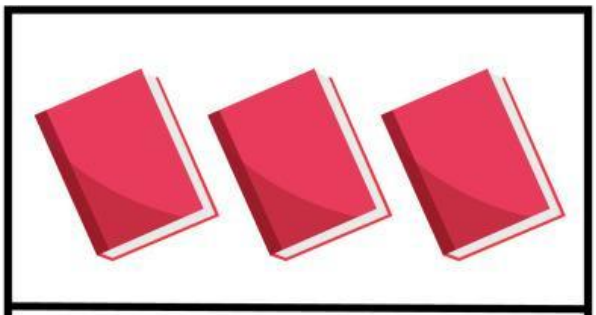

5 3 9

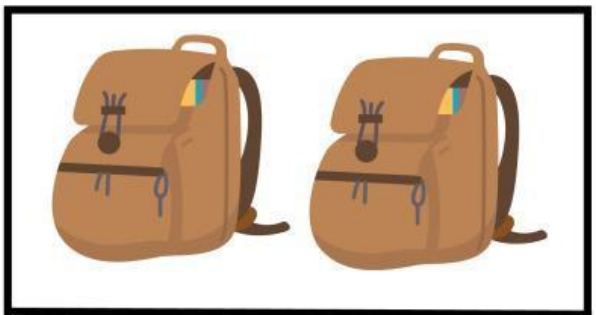

0 1 2

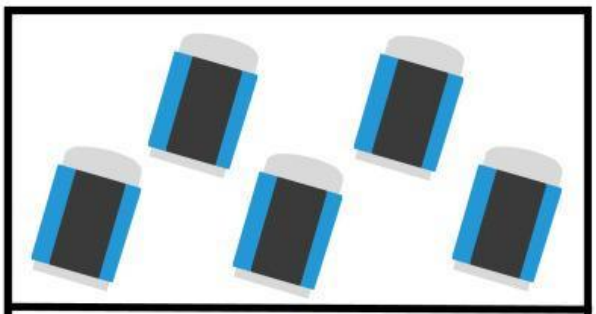

2 9 5

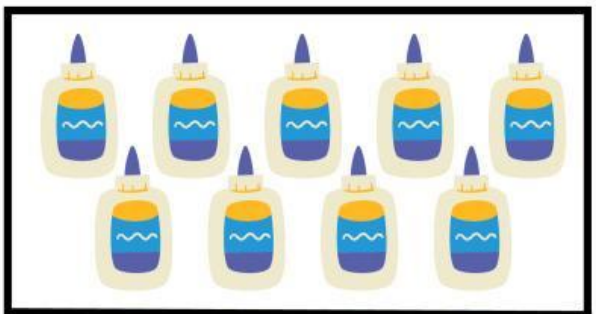

9 5 8

LIVEWORKSHEETS