

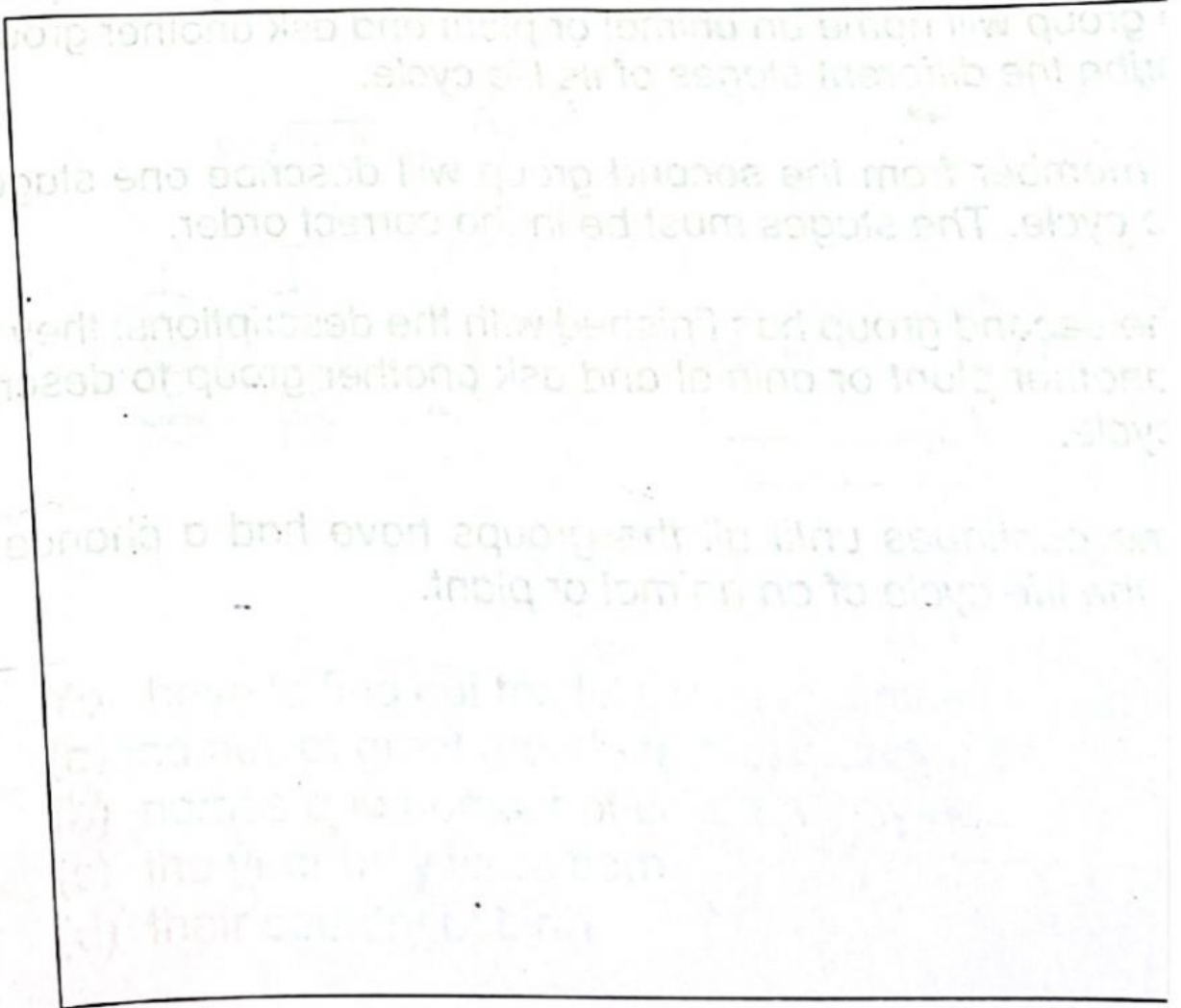
4. Observe the growth of the onion daily.
(a) Write down the number of days for its first flower to appear

_____ days

- (b) Write down the number of days for its first new bulb to appear

_____ days


5. Draw a simple diagram to show the life cycle of an onion.



6. Name three other plants which grow from the same seed as the onion.


ss skills: *Observing, communicating*

at the onion given to you, and the diagram below showing the
-section of an onion.



ly the bud, leaves, stem and roots of the onion in the
ove.

of the onion does it grow from?



in a jar of water as shown in