HOW MANY?

Name:

Date:

Count and circle the correct number of items on each set.

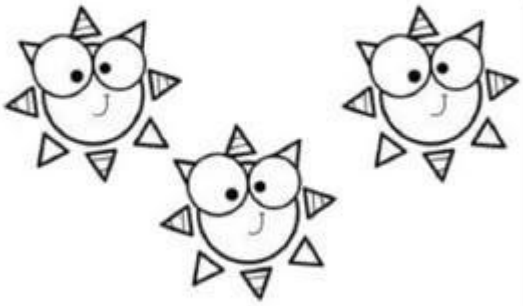

2	5	3

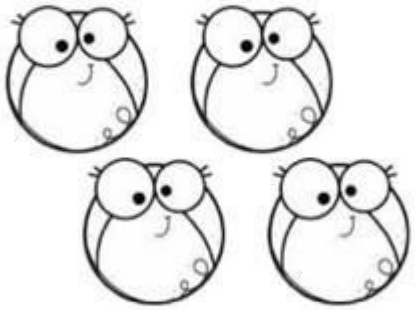

1	4	6

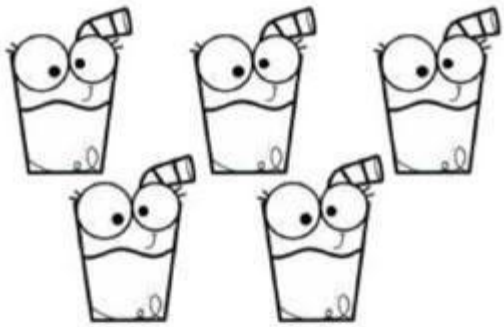

5	6	3

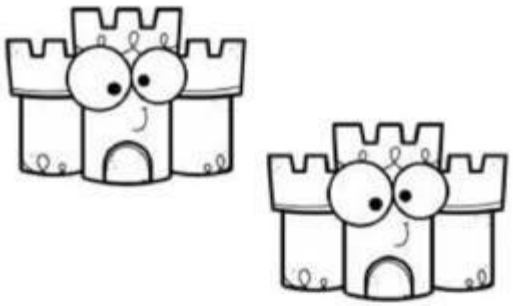

2	5	1

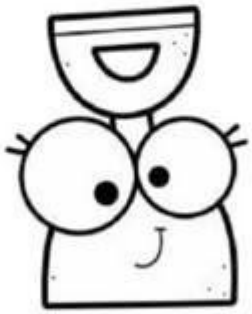

1	6	2

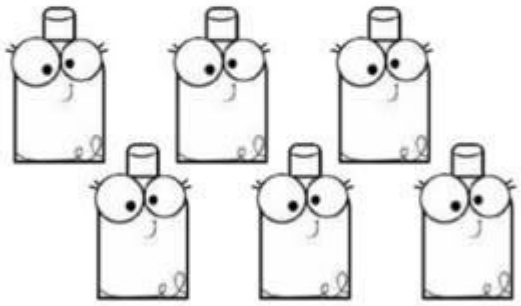

4	6	8

© homeschoolpreschool.net

LIVEWORKSHEETS