Nama : Kelas :

Ayo Berhitung!

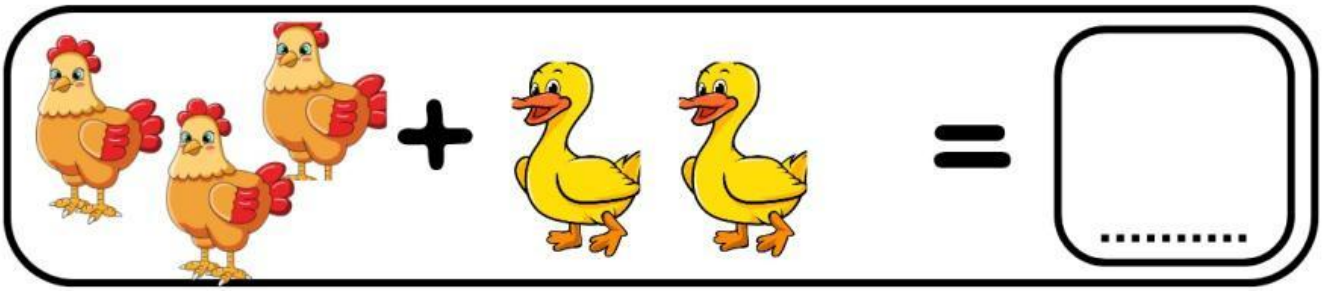

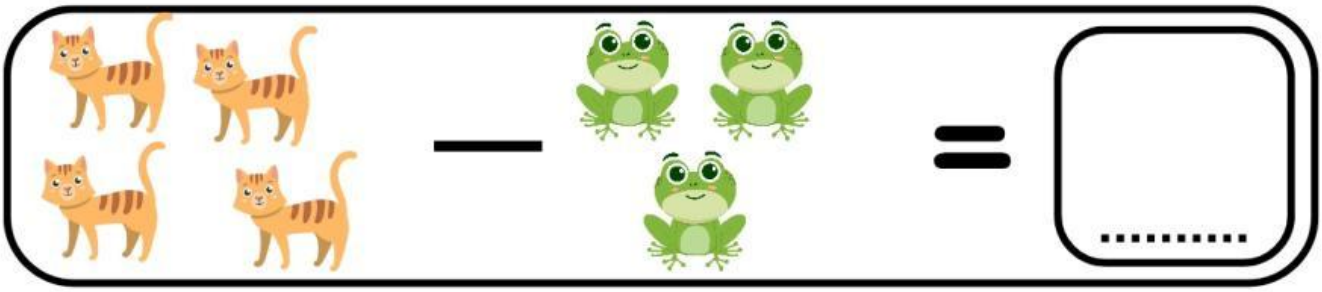

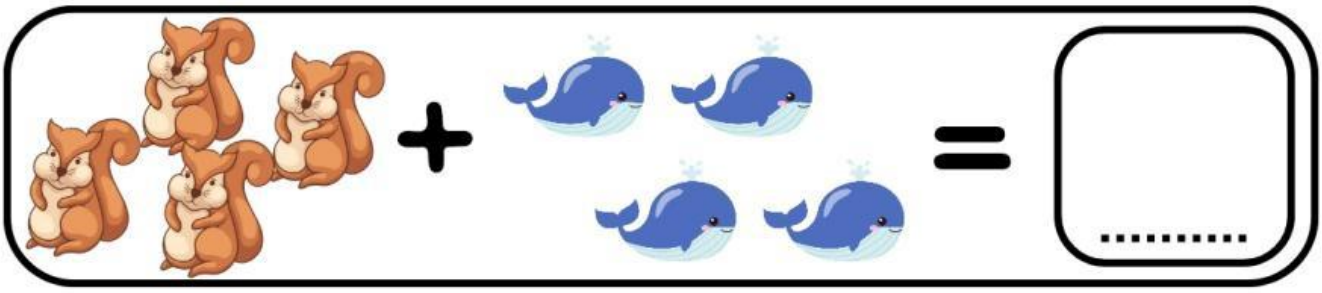

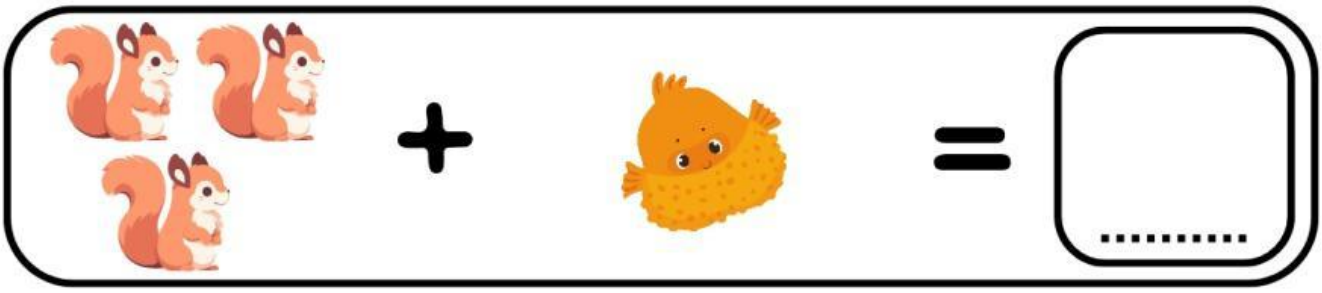

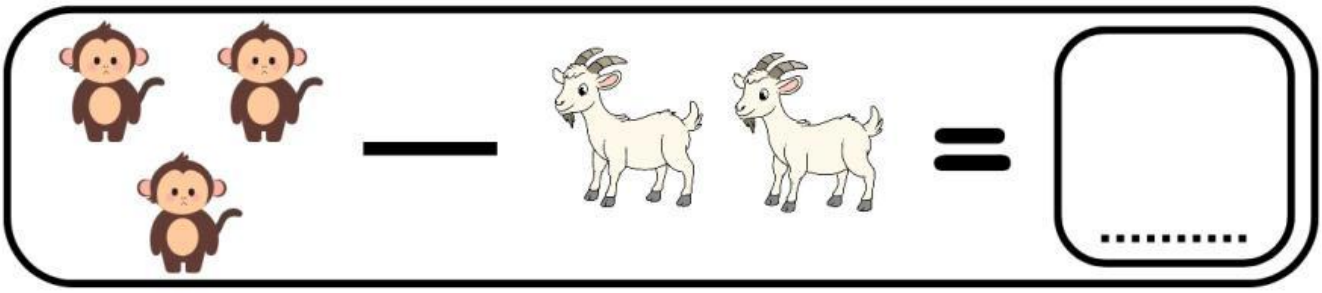

Hitunglah jumlah hewan di bawah ini dan tuliskan hasilnya pada kotak yang tersedia.

LIVEWORKSHEETS