Mathematics

Counting Nickels

When we count nickels we count them in 5's. e.g. 5, 10, 15, 20, 25, 30, 35, 40, 45, 50 etc

Count the nickels and write the amount.

1. 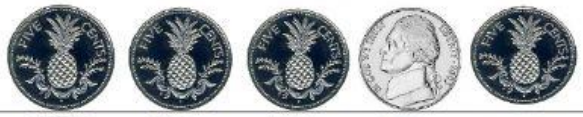	¢
2. 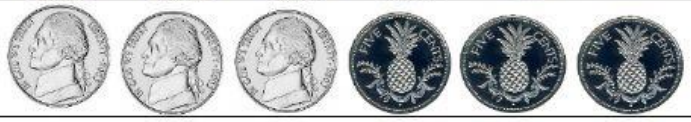	¢
3. 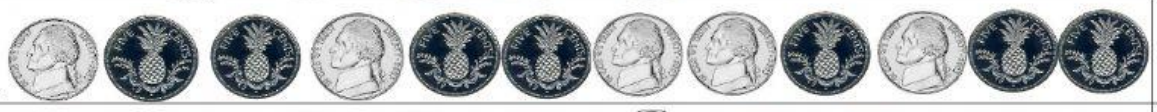	¢
4. 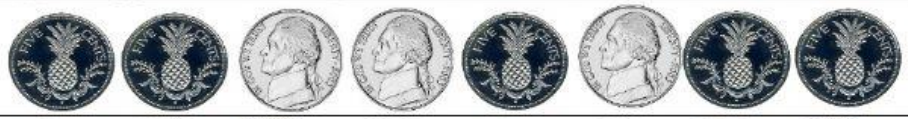	¢
5. 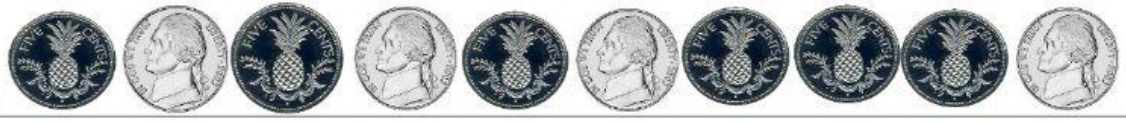	¢

LIVEWORKSHEETS