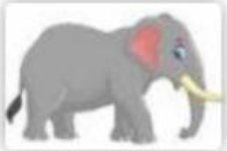

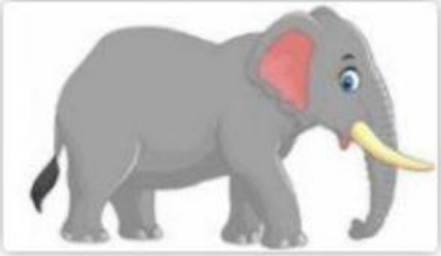

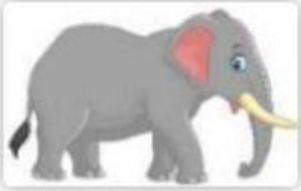

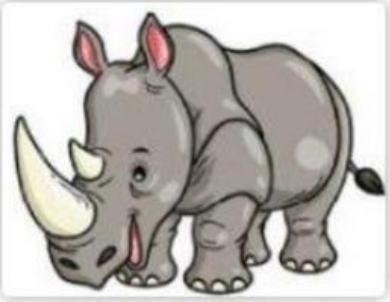

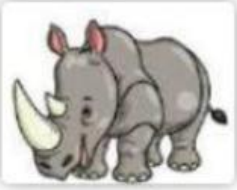

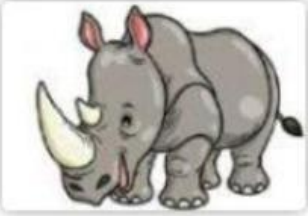

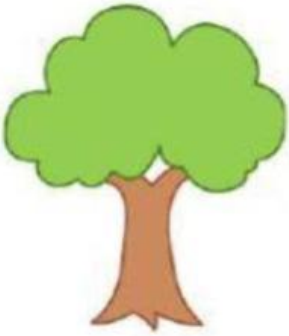

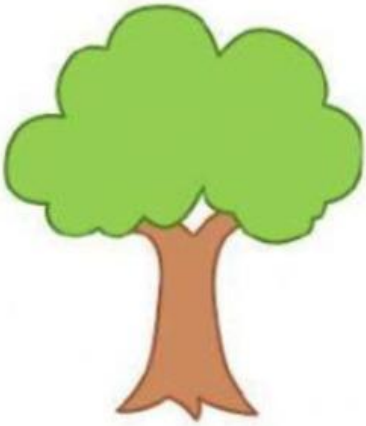

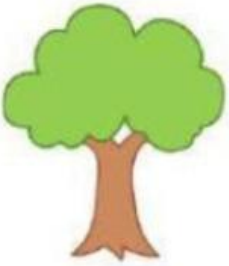

big, bigger, biggest

LIVEWORKSHEETS

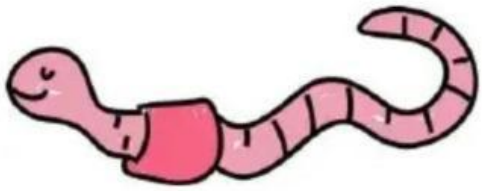

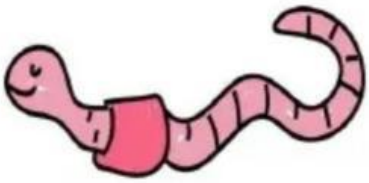

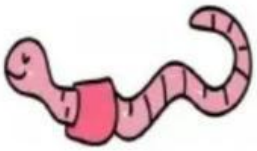

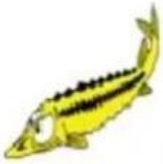

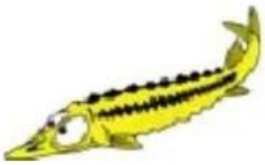

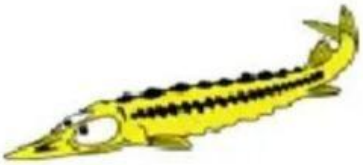

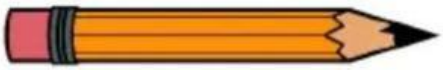

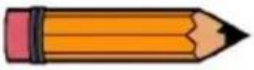

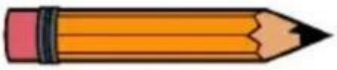

Long, longer, longest

LIVEWORKSHEETS

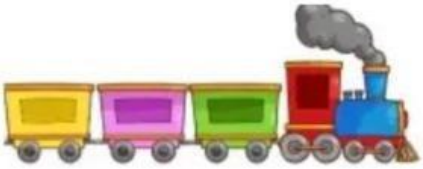

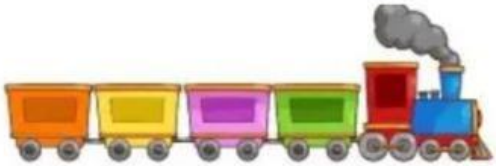

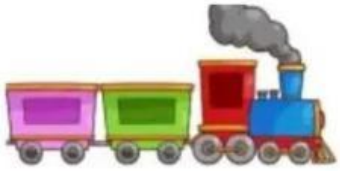

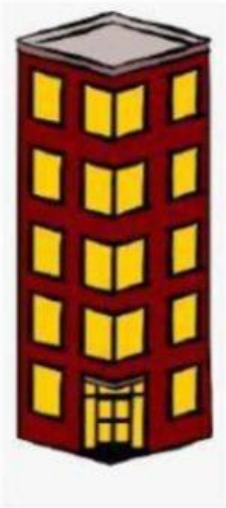

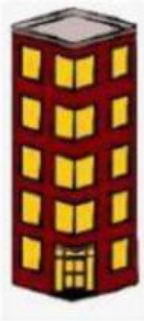

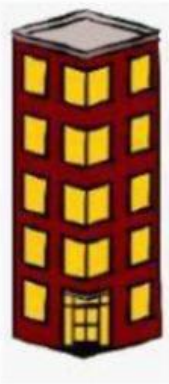

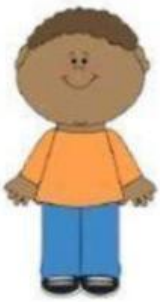

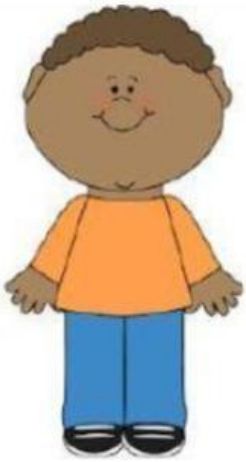

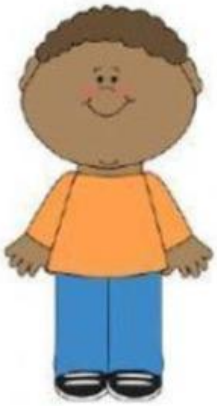

Short, shorter, shortest

LIVEWORKSHEETS

1.

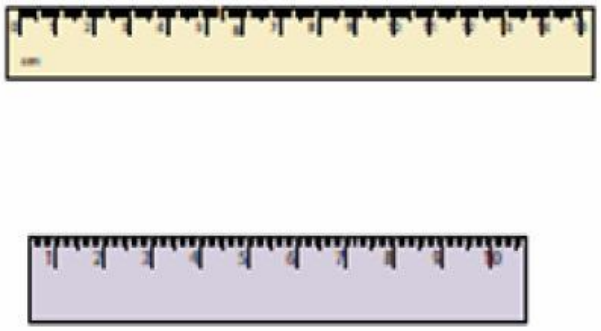

which is longer?

2.

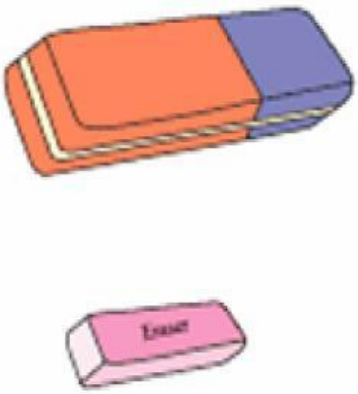

which is shorter?

3.

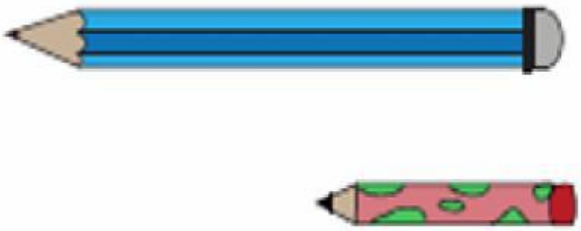

which is shorter?

4.

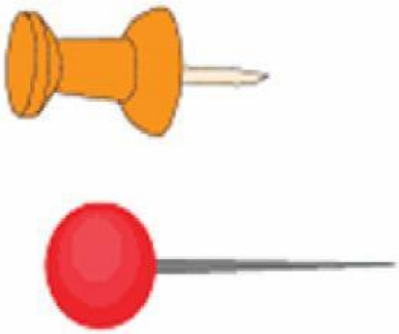

which is longer?

5.

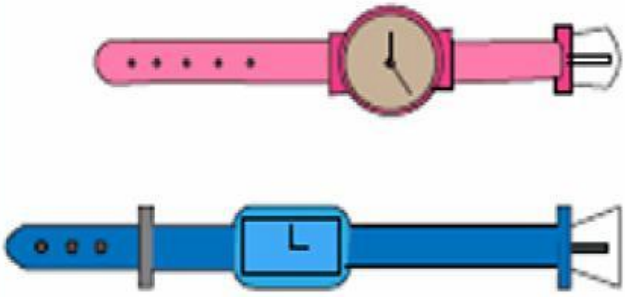

which is longer?

6.

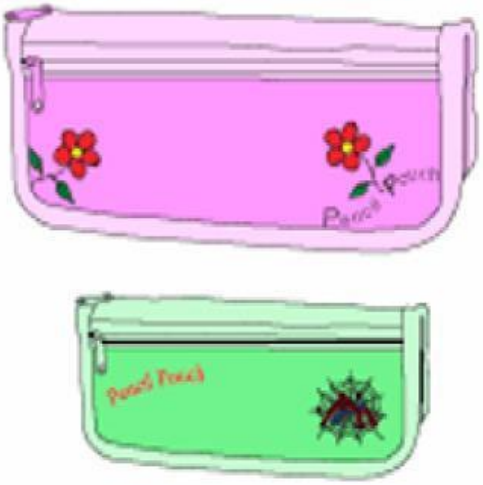

which is shorter?

LIVEWORKSHEETS

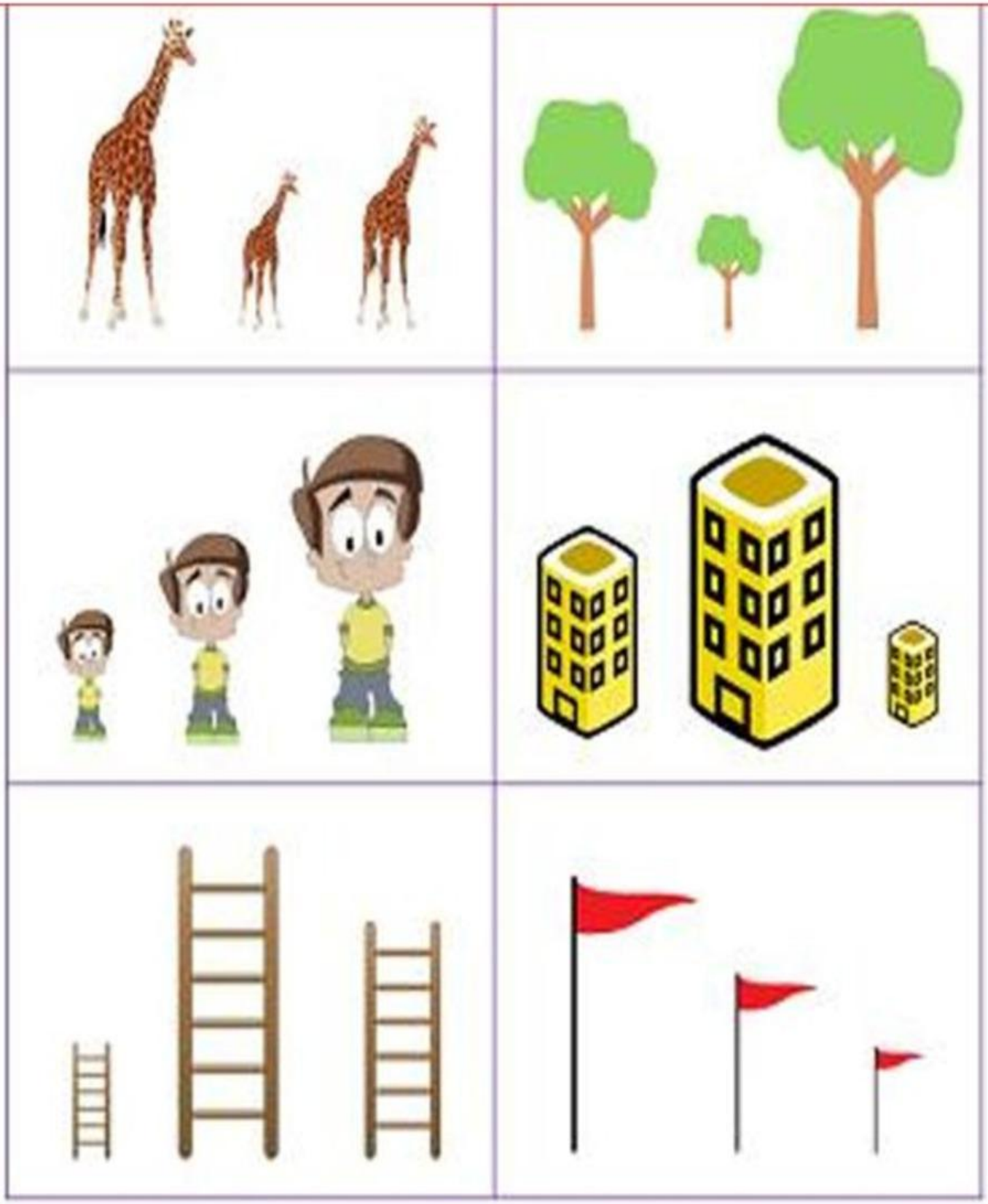

Circle ◯ the tallest in each group.

LIVEWORKSHEETS

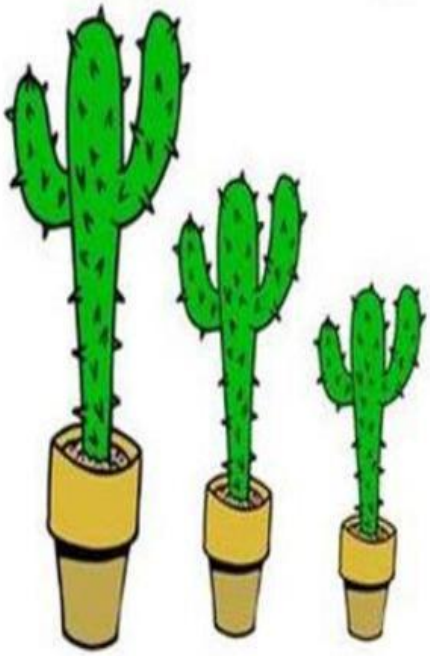

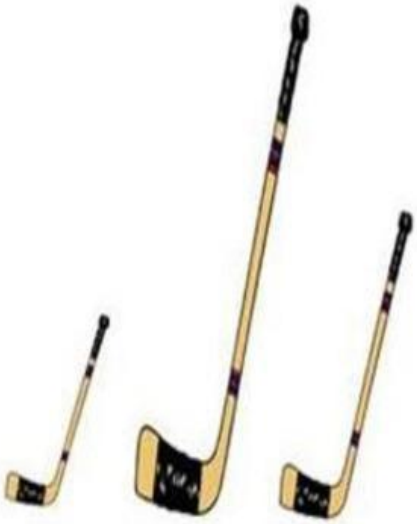

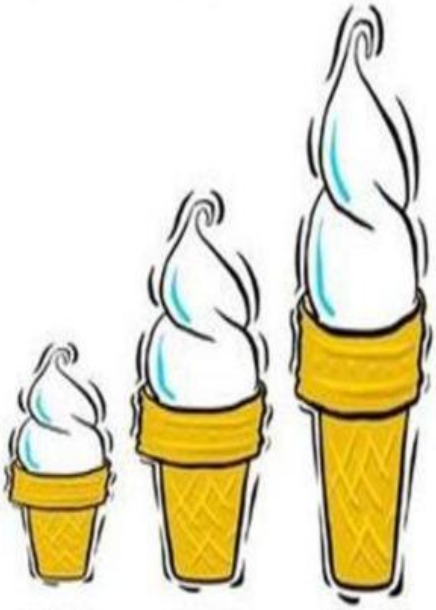

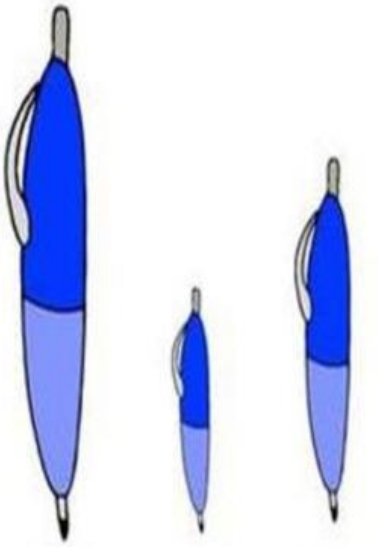

Look at the sets of pictures below. Mark with (/) the picture that shows the biggest in each set.

LIVEWORKSHEETS