Il perimetro

- Misura i lati dei seguenti poligoni con il righello e calcola il perimetro di ognuno di loro.

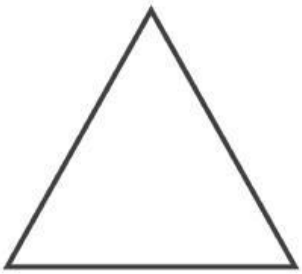

P = ...

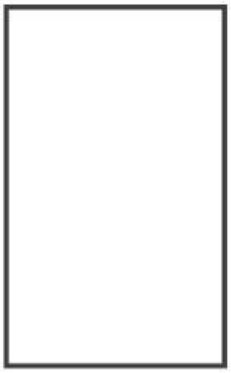

P = ...

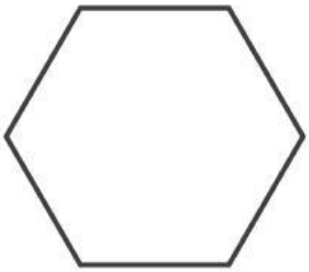

P = ...

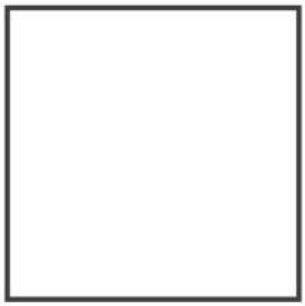

P = ...

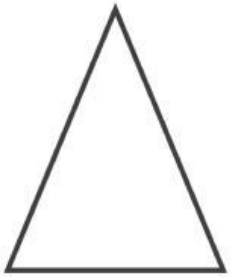

P = ...

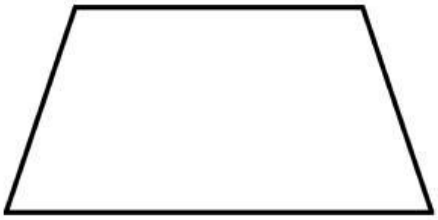

P = ...

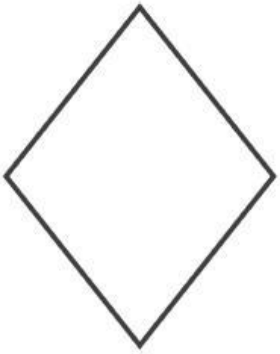

P = ...

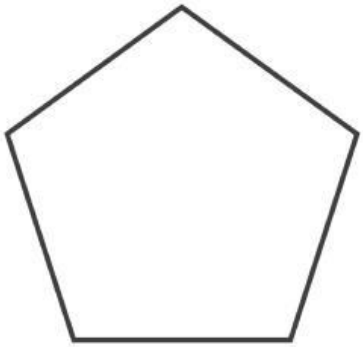

P = ...

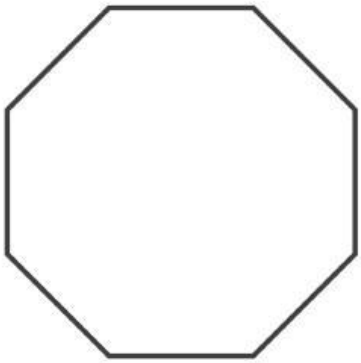

P = ...

©Pianetabambini.it

LIVEWORKSHEETS