Fracciones

Une con flechas siguiendo el ejemplo

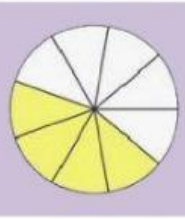

$\frac{3}{5}$

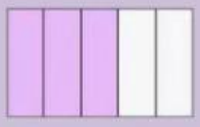

$\frac{4}{12}$

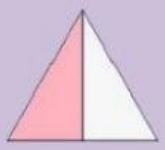

$\frac{2}{3}$

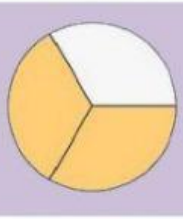

$\frac{4}{9}$

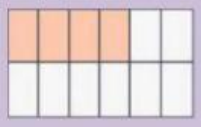

$\frac{1}{2}$

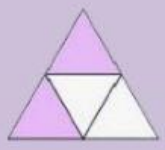

$\frac{2}{4}$

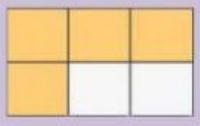

$\frac{4}{6}$

LIVEWORKSHEETS