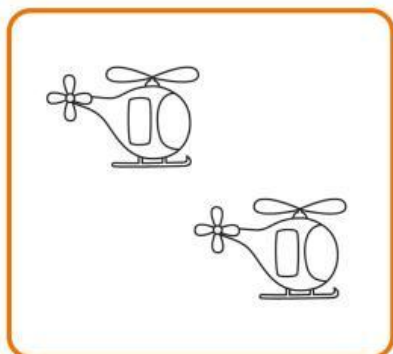
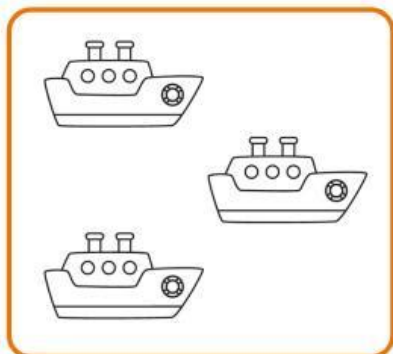


CONTA E COLLEGA


■ CONTA GLI ELEMENTI DI OGNI RIQUADRO E COLLEGALI CON UNA LINEA AL NUMERO CORRISPONDENTE.




3



4



1



2